VICTORIAN CURRICULUM AND ASSESSMENT AUTHORITY

Victorian Certificate of Education
2013

SUPERVISOR TO ATTACH PROCESSING LABEL HERE

STUDENT NUMBER

										Letter
Figures										
Words										

VCE VET EQUINE INDUSTRY

Written examination

Wednesday 13 November 2013

Reading time: 3.00 pm to 3.15 pm (15 minutes)
Writing time: 3.15 pm to 4.45 pm (1 hour 30 minutes)

QUESTION AND ANSWER BOOK

Structure of book

Section	*Number of questions*	*Number of questions to be answered*	*Number of marks*
A	20	20	20
B	18	18	80
			Total 100

- Students are permitted to bring into the examination room: pens, pencils, highlighters, erasers, sharpeners and rulers.
- Students are NOT permitted to bring into the examination room: blank sheets of paper and/or white out liquid/tape.
- No calculator is allowed in this examination.

Materials supplied
- Question and answer book of 13 pages.
- Answer sheet for multiple-choice questions.

Instructions
- Write your **student number** in the space provided above on this page.
- Check that your **name** and **student number** as printed on your answer sheet for multiple-choice questions are correct, **and** sign your name in the space provided to verify this.
- All written responses must be in English.

At the end of the examination
- Place the answer sheet for multiple-choice questions inside the front cover of this book.

Students are NOT permitted to bring mobile phones and/or any other unauthorised electronic devices into the examination room.

© VICTORIAN CURRICULUM AND ASSESSMENT AUTHORITY 2013
www.theallpapers.com

SECTION A – Multiple-choice questions

Instructions for Section A

Answer **all** questions in pencil on the answer sheet provided for multiple-choice questions.
Choose the response that is **correct** or that **best answers** the question.
A correct answer scores 1, an incorrect answer scores 0.
Marks will **not** be deducted for incorrect answers.
No marks will be given if more than one answer is completed for any question.

Question 1

Who should be the only person to administer a chemical restraint?

A. the owner of the horse
B. a stable foreman
C. a trainer
D. a vet

Question 2

Plant X can cause a horse to move sluggishly with a stiff action of the hindlimbs. It can also cause staggers. Further deterioration can lead to shallow breathing.

What is plant X?

A. St John's wort
B. marshmallow
C. hemlock
D. ryegrass

Question 3

To maintain its body weight, what is the percentage of dry matter that a mature horse should eat while being spelled?

A. 0–1%
B. 1.5–2.5%
C. 3–4%
D. 4.5–5.5%

Question 4

The 'golden period' in the wound-healing process refers to a time frame during which a horse's wound, such as a laceration, is most likely to be successfully managed by suturing.

The golden period refers to the period within

A. one hour after the injury.
B. six hours after the injury.
C. 12 hours after the injury.
D. 24 hours after the injury.

www.theallpapers.com

Question 5

Synovial fluid is associated with the

A. skeletal system.

B. digestive system.

C. circulatory system.

D. endocrine system.

Question 6

Which of the following are examples of acquired markings?

A. flesh marks, ticking or flecking

B. prophet's thumb, ermine spot, bald face

C. white hairs or bald patches from injuries, scars

D. wall eye, showing the white of the eye, partly coloured hoof

Question 7

A horse's hydration level refers to

A. how much the horse sweats.

B. how much water the horse consumes.

C. the level of fluids in the bloodstream and tissues.

D. the level of electrolytes in the bloodstream and tissues.

Question 8

Your horse has colic and is very uncomfortable. A friend gives you prescribed medication that was left over from when their horse had colic.

What should you do?

A. Use the medication, administered according to instructions, and call a vet.

B. Use the medication because it helped your friend's horse, and monitor your horse.

C. Decline the medication as it was prescribed only for your friend's horse, and call a vet.

D. Use the medication, but recalculate the dose based on your horse's weight, and monitor your horse.

Question 9

Which of the following enzymes aid the digestion of protein in a horse?

A. amylase and glucose

B. amylase and lipase

C. sebum and glucose

D. keratin and lipase

Question 10

The term 'oestrus' refers to the time during which a mare

A. is not fertile.

B. is ready to foal.

C. will refuse to mate.

D. is ready to mate and conceive.

www.theallpapers.com

Question 11

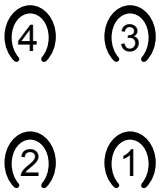

The sequence of footfalls in the diagram above indicates that the gait is a

A. pace.
B. walk.
C. canter.
D. gallop.

Question 12

In a workplace situation, which **two** important articles of personal protective equipment (PPE), in addition to boots, should be worn when loading young horses that are not accustomed to float travel?

A. a helmet and gloves
B. gloves and overalls
C. overalls and a helmet
D. a chest protector and gloves

Question 13

A topical treatment is one that is

A. applied only by a vet.
B. added to the horse's feed.
C. added to the horse's water.
D. applied to the skin or to the surface of a wound.

Question 14

In colder weather, paddocked horses benefit from a diet that is high in

A. fibre.
B. fats and oils.
C. electrolytes.
D. minerals and vitamins.

Question 15

Which one of the following is **not** a bone in a horse?

A. ilium
B. lamina
C. sesamoid
D. metatarsal

www.theallpapers.com

Question 16

The difference between a blemish and an unsoundness is that

A. a blemish is hereditary.

B. an unsoundness is hereditary.

C. a blemish affects performance.

D. an unsoundness affects performance.

Question 17

A horse's metabolism refers to

A. how much nutrition a horse needs to stay healthy.

B. the time it takes a horse to consume its feed ration.

C. the speed at which the digestive process occurs.

D. the speed at which a horse's body uses energy for bodily functions.

Question 18

A horse cools down by using evaporation techniques.

In doing so, the blood vessels close to the skin would

A. dilate.

B. collapse.

C. constrict.

D. not change.

Question 19

'a concentrated form of energy'

'increases the energy density of the diet so a smaller quantity of food is required'

Which one of the following nutrients is best described by the characteristics above?

A. fat

B. fibre

C. starch

D. protein

Question 20

The gait fault in which the hind foot strikes the opposite front leg or hoof is called

A. forging.

B. scalping.

C. crossfiring.

D. over-reaching.

END OF SECTION A

TURN OVER

www.theallpapers.com

SECTION B

Instructions for Section B

Answer **all** questions in the spaces provided.

Question 1 (4 marks)

List **four** visible signs, excluding bleeding or lacerations, that would lead you to suspect that a horse was unwell or injured.

Question 2 (4 marks)

What are **four** good hygiene practices that need to be carried out in the environment of a stable?

Question 3 (2 marks)

Why are the components of a feed ration measured by weight rather than volume?

Question 4 (2 marks)

Name the muscular sheet that aids in the respiration process and which body cavity it assists.

www.theallpapers.com

Question 5 (1 mark)
Which aspect of conformation generally relates to the length of a horse's stride?

Question 6 (2 marks)
State **two** significant concerns relating to a puncture wound to the sole of a hoof.

Question 7 (5 marks)
Briefly explain **five** factors to consider when designing an individual feeding regime for a horse.

www.theallpapers.com

Question 8 (6 marks)

List and briefly explain the dietary factors that need to be taken into account when developing a ration for a broodmare at the following times.

- prior to being served

- during gestation

- during lactation

Question 9

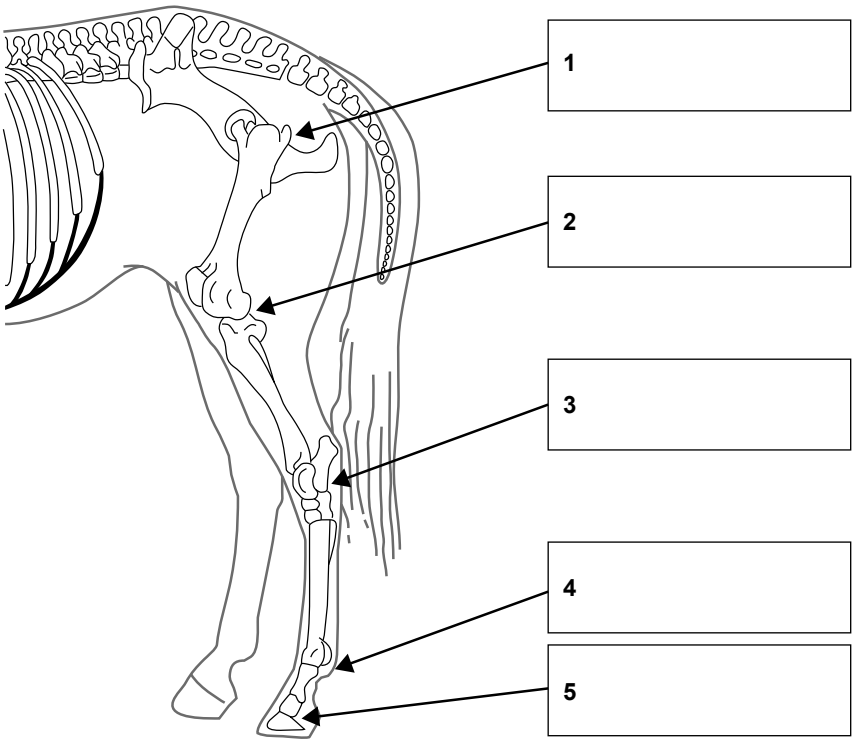

(5 marks)

The diagram below shows the hindquarter anatomy of a horse.

In the response boxes, state the name of each joint that is indicated by an arrow.

(Name the **joint**, not any individual bones.)

www.theallpapers.com

Question 10 (3 marks)

The forelegs of a horse are subjected to more concussion and trauma than the hind legs.

a. State the percentage range of weight that the forelegs bear. 1 mark

b. Identify a conformation fault of the knee and state how this could negatively impact on the horse's joint. 2 marks

Question 11 (4 marks)

In your position as a stablehand, you have just walked a horse in from the paddock and suspect that it may be lame in the off fore. You ask someone to trot the horse up for you.

a. Describe the movement of the horse if lameness is present. 1 mark

b. You determine that the horse is lame in the left fore.

Prior to reporting this to your employer, state another assessment that you may carry out. 1 mark

c. After completing your examination, you report to your employer that the signs indicate a hoof abscess.

Discuss appropriate first-aid treatment for a hoof abscess. 2 marks

www.theallpapers.com

Question 12 (6 marks)

a. What are the major signs of a horse in shock? 2 marks

b. In an emergency situation involving a horse in shock, what are **four** initial first-aid procedures that should be carried out before the vet arrives? 4 marks

Question 13 (4 marks)

There are many different types of processed feeds available.

Select any **two** feed types by ticking (✓) the appropriate boxes from the list below and provide **two** benefits of each.

- ☐ pelleted
- ☐ extruded
- ☐ crushed
- ☐ micronised

www.theallpapers.com

Question 14 (9 marks)

Three structures of the digestive tract of a horse are listed in the table below.

Complete the table by

- briefly stating two functions of each structure
- indicating which digestive process (mechanical, chemical or microbial) occurs in each structure.

Structure of digestive tract	Function	Process
mouth	• •	
stomach	• •	
caecum	• •	

Question 15 (4 marks)

The normal way of going at the walk is with footfalls in two straight lines as a result of good leg conformation.

a.

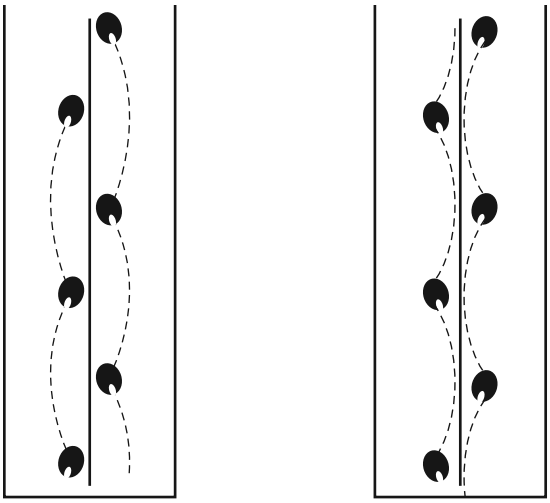

Label the two gait faults shown below with their correct names. 2 marks

Russell Meerdink Company, Ltd

_____ _____

b. State why gait faults are undesirable and how they can affect the horse. 2 marks

_____

_____

_____

www.theallpapers.com

Question 16 (10 marks)

a. What is a zoonotic disease? 1 mark

b. Give **one** example of a zoonotic disease that can affect horses and list **three** major signs of that disease. 4 marks

c. State **three** management procedures that you would carry out with a diagnosed horse to minimise the spread of disease on your property. 3 marks

d. List **two** quarantine measures that you would carry out to minimise the spread of disease from your property to other properties. 2 marks

www.theallpapers.com

Question 17 (3 marks)

List **three** physical characteristics of the Arabian breed of horse.

Question 18 (6 marks)

At times it is necessary to restrain and immobilise a horse. Three restraint methods are listed in the table below.

Complete the table by stating an Occupational Health and Safety (OH&S) hazard and a risk for each method.

Restraint method	Hazard	Risk
halter and lead rope		
twitch		
crush		

END OF QUESTION AND ANSWER BOOK

www.theallpapers.com