UNIVERSITY OF CAMBRIDGE INTERNATIONAL EXAMINATIONS
General Certificate of Education Ordinary Level

CHEMISTRY **5070/12**

Paper 1 Multiple Choice **October/November 2012**

1 hour

Additional Materials: Multiple Choice Answer Sheet
Soft clean eraser
Soft pencil (type B or HB recommended)

* 6 2 9 1 6 7 9 5 8 4 *

READ THESE INSTRUCTIONS FIRST

Write in soft pencil.
Do not use staples, paper clips, highlighters, glue or correction fluid.
Write your name, Centre number and candidate number on the Answer Sheet in the spaces provided unless this has been done for you.

There are **forty** questions on this paper. Answer **all** questions. For each question there are four possible answers **A**, **B**, **C** and **D**.
Choose the **one** you consider correct and record your choice in **soft pencil** on the separate Answer Sheet.

Read the instructions on the Answer Sheet very carefully.

Each correct answer will score one mark. A mark will not be deducted for a wrong answer.
Any rough working should be done in this booklet.
A copy of the Periodic Table is printed on page 16.

This document consists of **13** printed pages and **3** blank pages.

© UCLES 2012

www.theallpapers.com

1 Which is a property of hydrogen gas?

A It burns in air.

B It has an unpleasant smell.

C It relights a glowing splint.

D It turns moist litmus paper red.

2

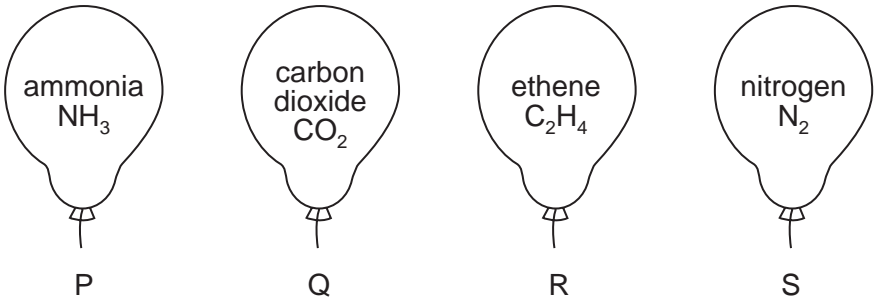

Four identical balloons are filled with different gases all at the same temperature and pressure.

The gases gradually diffuse out of the balloons.

Which pair of balloons will deflate at the same rate?

A P and Q **B** Q and R **C** R and S **D** S and P

www.theallpapers.com

3 Hydrogen chloride is very soluble in water, whereas chlorine is only slightly soluble in water.

Both gases can be dried using concentrated sulfuric acid.

Which diagram represents the correct method of obtaining pure dry chlorine from damp chlorine containing a small amount of hydrogen chloride?

A

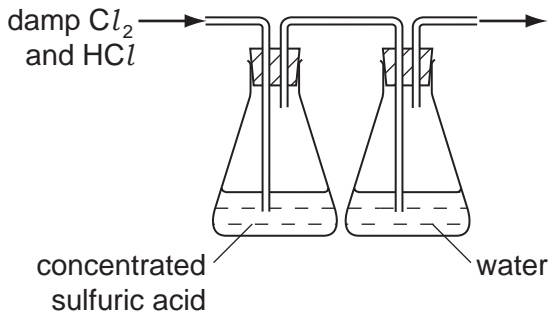

B

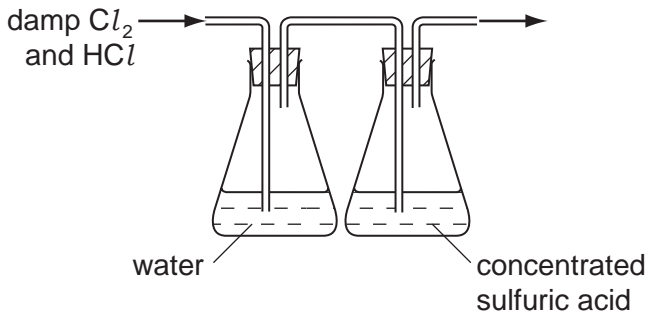

C

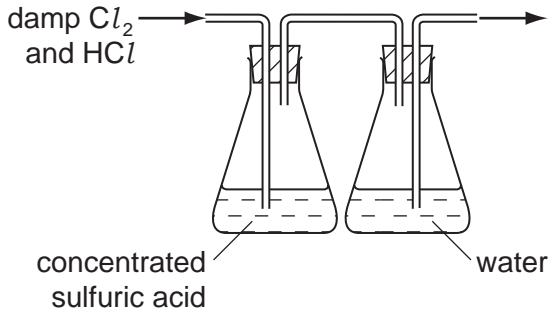

D

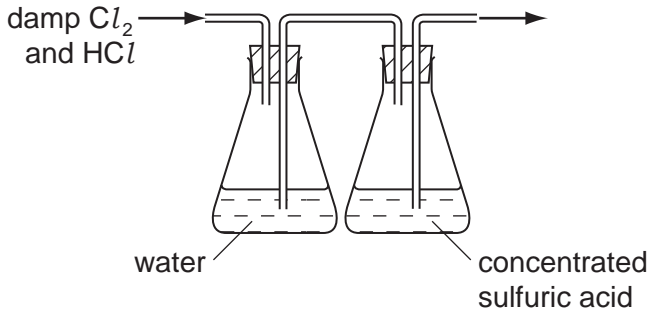

4 Two particles have the compositions shown.

	electrons	neutrons	protons
X	4	6	5
Y	6	4	5

Which statement about X and Y is correct?

A They are both positively charged.

B They are particles of the same element.

C They have the same mass number.

D They have the same number of nucleons.

www.theallpapers.com

5 Which of the following is **not** a mixture?

A ethanol

B petrol

C steel

D tap water

6 When concentrated aqueous sodium chloride is electrolysed using carbon electrodes, which row correctly states the products at the electrodes and the solution remaining?

	cathode (–)	anode (+)	solution remaining
A	chlorine	hydrogen	hydrochloric acid
B	hydrogen	chlorine	sodium hydroxide
C	hydrogen	oxygen	sodium chloride
D	sodium	chlorine	water

7 Carbon and silicon are both in Group IV of the Periodic Table, but at room temperature CO_2 is a gas whereas SiO_2 is a solid.

Which statement explains this?

A Covalent bonding is weaker in CO_2.

B Covalent bonds in CO_2 are double bonds and in SiO_2 the covalent bonds are single bonds.

C CO_2 is a covalent compound and SiO_2 is ionic.

D CO_2 is a simple covalent molecule and SiO_2 is a macromolecule.

8 An ionic compound has the formula X_3Y_2.

To which groups of the Periodic Table do X and Y belong?

	group for X	group for Y
A	II	III
B	III	II
C	II	V
D	V	II

9 When two solutions are mixed, a precipitate of a magnesium compound is formed.

Which salt would be formed from solution as a precipitate?

A $MgCO_3$ **B** $MgCl_2$ **C** $Mg(NO_3)_2$ **D** $MgSO_4$

www.theallpapers.com

10 Which substance has metallic bonding?

	conducts electricity		state of substance formed on reaction with oxygen
	when solid	when liquid	
A	✓	✓	solid
B	✓	✓	gas
C	✗	✓	no reaction
D	✗	✗	solid

11 In separate experiments sulfur dioxide, a reducing agent, was passed through acidified solutions of potassium dichromate(VI) and potassium manganate(VII).

Which pair describes the colour changes observed in the experiments?

	colour change of potassium dichromate(VI)	colour change of potassium manganate(VII)
A	orange to green	pink to colourless
B	colourless to green	green to pink
C	colourless to orange	pink to green
D	orange to green	colourless to pink

12

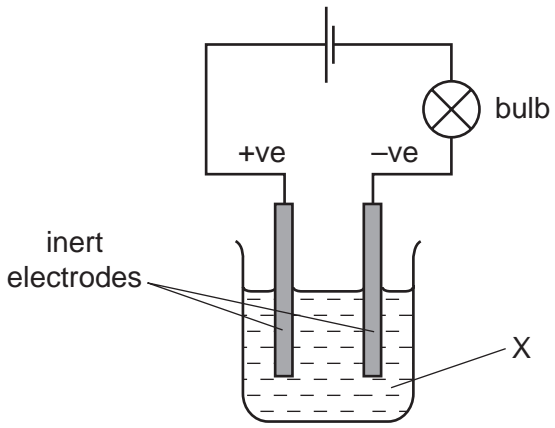

In the experiment shown in the diagram, the bulb lights and two colourless gases are formed, one at each electrode.

What is X?

A concentrated aqueous sodium chloride

B dilute sulfuric acid

C methanol

D molten sodium chloride

www.theallpapers.com

13 0.5 mol / dm^3 hydrochloric acid is added gradually to a flask containing 20 cm^3 of 2 mol / dm^3 sodium hydroxide solution.

What is the total volume, in cm^3, of the mixture in the flask when the solution is just neutral?

A 30 **B** 40 **C** 60 **D** 100

14 Two of the reactions used in the manufacture of nitric acid, HNO_3, are shown.

$$2NO + O_2 \rightarrow 2NO_2$$

$$4NO_2 + 2H_2O + O_2 \rightarrow 4HNO_3$$

What is the maximum number of moles of nitric acid which could be formed from one mole of nitrogen monoxide, NO?

A 0.5 **B** 1.0 **C** 2.0 **D** 4.0

15 Sulfur trioxide is produced by the following reaction.

$$2SO_2(g) + O_2(g) \rightleftharpoons 2SO_3(g) \qquad \Delta H = -195\,kJ$$

Which change in conditions would produce a greater yield of SO_3 at equilibrium?

A adding a catalyst

B increasing the pressure

C increasing the temperature

D removing some SO_2 and O_2

16 Solution **X** has a pH value of 12. It is added to aqueous ammonium chloride and the mixture is warmed.

Which information is correct?

	solution **X** is	when the mixture is warmed
A	acidic	ammonia gas is given off
B	acidic	no gas is given off
C	alkaline	ammonia gas is given off
D	alkaline	no gas is given off

17 Which compound contains only eight covalent bonds?

A

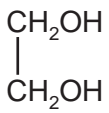

B

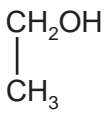

C

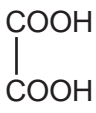

D

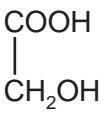

www.theallpapers.com

18 Why does an increase in pressure increase the rate of reaction between the gases nitrogen and hydrogen in the manufacture of ammonia?

A The activation energy is lowered.

B The molecules collide more frequently.

C The molecules have more energy.

D The reaction is more exothermic.

19

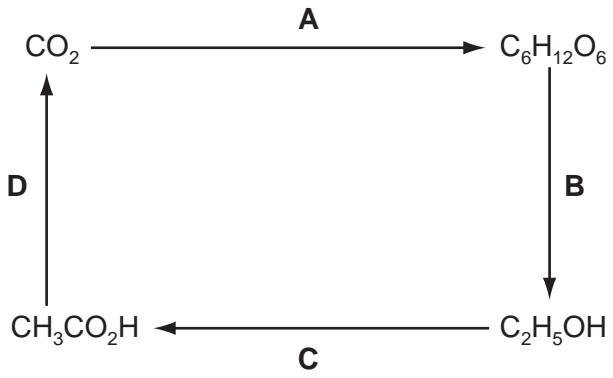

The diagram shows the steps by which carbon dioxide can be converted into organic products and finally returned to the atmosphere.

Which step is an example of combustion?

20

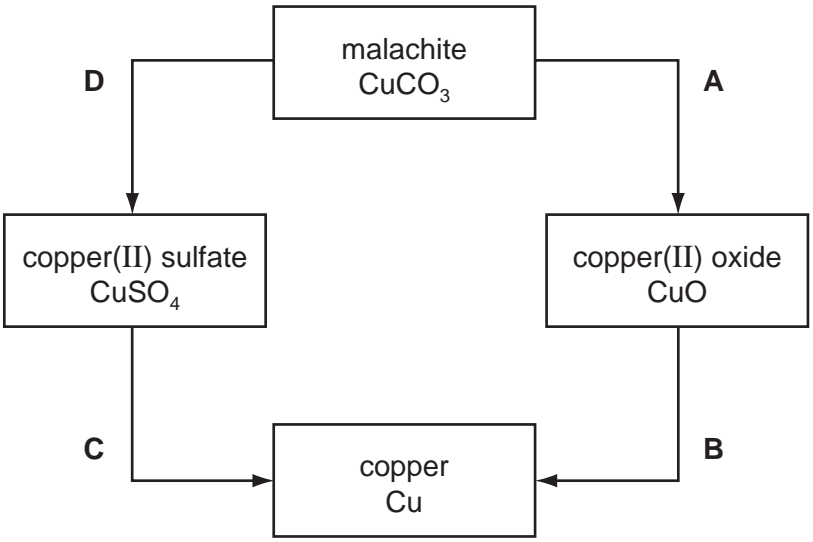

The diagram shows some reactions of copper compounds.

Which change is made by adding an acid?

www.theallpapers.com

21 What is the effect of a catalyst on the activation energy and on the enthalpy change, ΔH, of a reaction?

	activation energy	ΔH
A	decreases	decreases
B	decreases	unchanged
C	increases	decreases
D	increases	unchanged

22 Which substance in the table could be an amphoteric oxide?

	reaction with dilute hydrochloric acid	reaction with water	reaction with sodium hydroxide
A	dissolves	insoluble	dissolves
B	dissolves	insoluble	insoluble
C	insoluble	dissolves	insoluble
D	insoluble	insoluble	dissolves

23 Which element in the table is an alkali metal?

	melting point °C	density g/cm^3
A	–39	13.60
B	–7	3.10
C	98	0.97
D	1083	8.92

24 Which compound is present in sand in the largest proportion?

A Al_2O_3 **B** $CaSO_4$ **C** $NaCl$ **D** SiO_2

25 Atoms of elements X and Y have the electron configurations 2,5 and 2,8,5 respectively.

Which deduction about these elements can be made from this information?

A The atoms are isomers.

B The atoms are isotopes.

C The elements are in the same group of the Periodic Table.

D The elements are in the same period of the Periodic Table.

www.theallpapers.com

26 What is the function of silica, SiO_2, in the equation shown below?

$$CaO + SiO_2 \rightarrow CaSiO_3$$

A a basic oxide

B a reducing agent

C an acidic oxide

D an oxidising agent

27 Which gas **can** be removed from the exhaust gases of a petrol-powered car by its catalytic converter?

A carbon monoxide

B carbon dioxide

C nitrogen

D steam

28 Metal **M** will displace copper from aqueous copper(II) sulfate solution, but will not displace iron from aqueous iron(II) sulfate solution. **M** is extracted from its oxide by heating the oxide with carbon.

What is the order of reactivity of these four metals?

	least reactive →			most reactive
A	sodium	metal **M**	iron	copper
B	sodium	iron	metal **M**	copper
C	copper	iron	metal **M**	sodium
D	copper	metal **M**	iron	sodium

29 Which substance in the table is the element iodine?

	state at room temperature	electrical conductivity when molten
A	liquid	good
B	liquid	none
C	solid	good
D	solid	none

www.theallpapers.com

30 Iron pipes corrode rapidly when exposed to sea water.

Which metal, when attached to the iron, would **not** offer protection against corrosion?

A aluminium

B copper

C magnesium

D zinc

31 Which method is used in industry to extract aluminium from bauxite?

A electrolysis

B heating alone

C heating with carbon

D heating with magnesium

32 Which row shows both the correct source and the correct effect of the named pollutant?

	pollutant	source	effect
A	carbon monoxide	incomplete combustion of carbon-containing materials	global warming
B	oxides of nitrogen	decaying vegetable matter	global warming
C	ozone	photochemical reactions	acid rain
D	sulfur dioxide	volcanoes	acid rain

33 A sample of soil has a nitrogenous fertiliser in the form of an ammonium salt added to it. The ammonium salt dissolves in the water in the soil.

When tested a week later, the water in the soil contained 15.3 % of dissolved nitrogen and had a pH of 4.6.

Calcium hydroxide was added to the soil and then the water in the soil was tested the next day, both for nitrogen content and pH.

What would be the most likely result of the final test?

	% of nitrogen	pH
A	11.4	3.8
B	12.7	6.9
C	15.3	4.6
D	19.8	4.2

© UCLES 2012

www.theallpapers.com

34

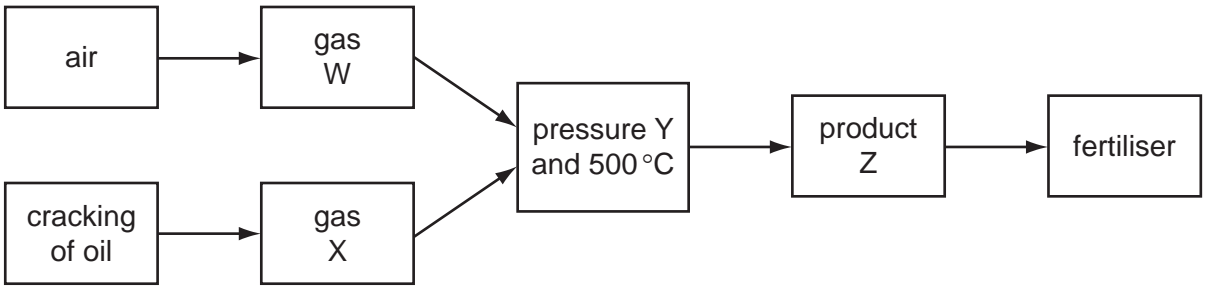

The diagram shows a flow chart for the manufacture of fertiliser.

In the flow chart, what are W, X, Y and Z?

	W	X	Y	Z
A	H_2	N_2	high	NH_3
B	O_2	SO_2	high	SO_3
C	O_2	SO_2	low	SO_3
D	N_2	H_2	high	NH_3

35 A factory manufactures poly(ethene).

Which raw material will the factory need?

A bitumen

B methane

C methanol

D naphtha

36 Starch is a carbohydrate and is broken down to simple sugars by saliva in the mouth.

What is the name for this reaction?

A condensation

B fermentation

C hydrolysis

D polymerisation

37 If 1 mole of each alkane is completely burned in oxygen, which will provide 7 moles of products?

A CH_4 **B** C_2H_6 **C** C_3H_8 **D** C_4H_{10}

www.theallpapers.com

38 An alcohol contains 60 % carbon by mass.

What is its formula?

A CH_3OH **B** C_2H_5OH **C** C_3H_7OH **D** C_4H_9OH

39 The alcohol C_4H_9OH on oxidation with acidified potassium dichromate(VI) will give a carboxylic acid X.

Which acid is X?

A C_4H_9COOH **B** C_3H_7COOH **C** C_2H_5COOH **D** CH_3COOH

40 Which compound has a pH of less than 7?

A

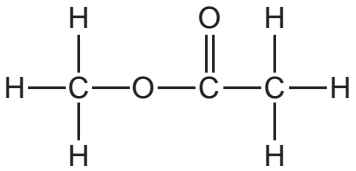

B

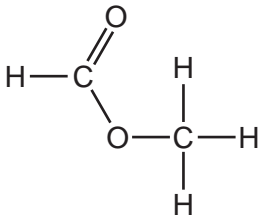

C

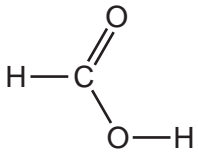

D

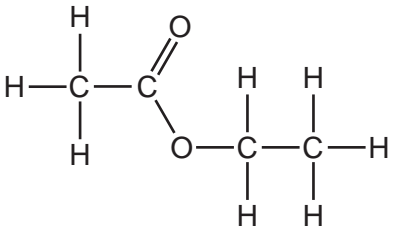

www.theallpapers.com

BLANK PAGE

www.theallpapers.com

BLANK PAGE

www.theallpapers.com

BLANK PAGE

www.theallpapers.com

DATA SHEET
The Periodic Table of the Elements

Group I	Group II											Group III	Group IV	Group V	Group VI	Group VII	Group 0
							1 **H** Hydrogen 1										4 **He** Helium 2
7 **Li** Lithium 3	9 **Be** Beryllium 4											11 **B** Boron 5	12 **C** Carbon 6	14 **N** Nitrogen 7	16 **O** Oxygen 8	19 **F** Fluorine 9	20 **Ne** Neon 10
23 **Na** Sodium 11	24 **Mg** Magnesium 12											27 **Al** Aluminium 13	28 **Si** Silicon 14	31 **P** Phosphorus 15	32 **S** Sulfur 16	35.5 **Cl** Chlorine 17	40 **Ar** Argon 18
39 **K** Potassium 19	40 **Ca** Calcium 20	45 **Sc** Scandium 21	48 **Ti** Titanium 22	51 **V** Vanadium 23	52 **Cr** Chromium 24	55 **Mn** Manganese 25	56 **Fe** Iron 26	59 **Co** Cobalt 27	59 **Ni** Nickel 28	64 **Cu** Copper 29	65 **Zn** Zinc 30	70 **Ga** Gallium 31	73 **Ge** Germanium 32	75 **As** Arsenic 33	79 **Se** Selenium 34	80 **Br** Bromine 35	84 **Kr** Krypton 36
85 **Rb** Rubidium 37	88 **Sr** Strontium 38	89 **Y** Yttrium 39	91 **Zr** Zirconium 40	93 **Nb** Niobium 41	96 **Mo** Molybdenum 42	**Tc** Technetium 43	101 **Ru** Ruthenium 44	103 **Rh** Rhodium 45	106 **Pd** Palladium 46	108 **Ag** Silver 47	112 **Cd** Cadmium 48	115 **In** Indium 49	119 **Sn** Tin 50	122 **Sb** Antimony 51	128 **Te** Tellurium 52	127 **I** Iodine 53	131 **Xe** Xenon 54
133 **Cs** Caesium 55	137 **Ba** Barium 56	139 **La** Lanthanum 57 *	178 **Hf** Hafnium 72	181 **Ta** Tantalum 73	184 **W** Tungsten 74	186 **Re** Rhenium 75	190 **Os** Osmium 76	192 **Ir** Iridium 77	195 **Pt** Platinum 78	197 **Au** Gold 79	201 **Hg** Mercury 80	204 **Tl** Thallium 81	207 **Pb** Lead 82	209 **Bi** Bismuth 83	**Po** Polonium 84	**At** Astatine 85	**Rn** Radon 86
Fr Francium 87	226 **Ra** Radium 88	227 **Ac** Actinium 89 †															

140 **Ce** Cerium 58	141 **Pr** Praseodymium 59	144 **Nd** Neodymium 60	**Pm** Promethium 61	150 **Sm** Samarium 62	152 **Eu** Europium 63	157 **Gd** Gadolinium 64	159 **Tb** Terbium 65	162 **Dy** Dysprosium 66	165 **Ho** Holmium 67	167 **Er** Erbium 68	169 **Tm** Thulium 69	173 **Yb** Ytterbium 70	175 **Lu** Lutetium 71
232 **Th** Thorium 90	**Pa** Protactinium 91	238 **U** Uranium 92	**Np** Neptunium 93	**Pu** Plutonium 94	**Am** Americium 95	**Cm** Curium 96	**Bk** Berkelium 97	**Cf** Californium 98	**Es** Einsteinium 99	**Fm** Fermium 100	**Md** Mendelevium 101	**No** Nobelium 102	**Lr** Lawrencium 103

*58-71 Lanthanoid series
†90-103 Actinoid series

Key

a	
X	a = relative atomic mass
	X = atomic symbol
b	b = proton (atomic) number

The volume of one mole of any gas is 24 dm^3 at room temperature and pressure (r.t.p.).

Permission to reproduce items where third-party owned material protected by copyright is included has been sought and cleared where possible. Every reasonable effort has been made by the publisher (UCLES) to trace copyright holders, but if any items requiring clearance have unwittingly been included, the publisher will be pleased to make amends at the earliest possible opportunity.

University of Cambridge International Examinations is part of the Cambridge Assessment Group. Cambridge Assessment is the brand name of University of Cambridge Local Examinations Syndicate (UCLES), which is itself a department of the University of Cambridge.

© UCLES 2012

www.theallpapers.com