Centre Number	Candidate Number	Name

CAMBRIDGE INTERNATIONAL EXAMINATIONS
International General Certificate of Secondary Education

COMBINED SCIENCE **0653/01**

Paper 1 Multiple Choice

May/June 2003

45 minutes

Additional Materials: Multiple Choice Answer Sheet
Soft clean eraser
Soft pencil (type B or HB is recommended)

READ THESE INSTRUCTIONS FIRST

Write in soft pencil.
Do not use staples, paper clips, highlighters, glue or correction fluid.
Write your name, Centre number and candidate number on the answer sheet in the spaces provided unless this has been done for you.

There are **forty** questions on this paper. Answer **all** questions. For each question there are four possible answers **A**, **B**, **C**, and **D**.
Choose the **one** you consider correct and record your choice in **soft pencil** on the separate answer sheet.

Read the instructions on the Answer Sheet very carefully.

Each correct answer will score one mark. A mark will not be deducted for a wrong answer.
Any rough working should be done in this booklet.
A copy of the Periodic Table is printed on page 20.

This document consists of **19** printed pages and **1** blank page.

MML 3541 6/02 S41638/4
© CIE 2003

UNIVERSITY of CAMBRIDGE
Local Examinations Syndicate

[Turn over

www.theallpapers.com

1 Which pair of features is found in plant cells but **not** in animal cells?

A	cell membrane	cell sap
B	cell sap	cell wall
C	cell wall	nucleus
D	nucleus	cell membrane

2

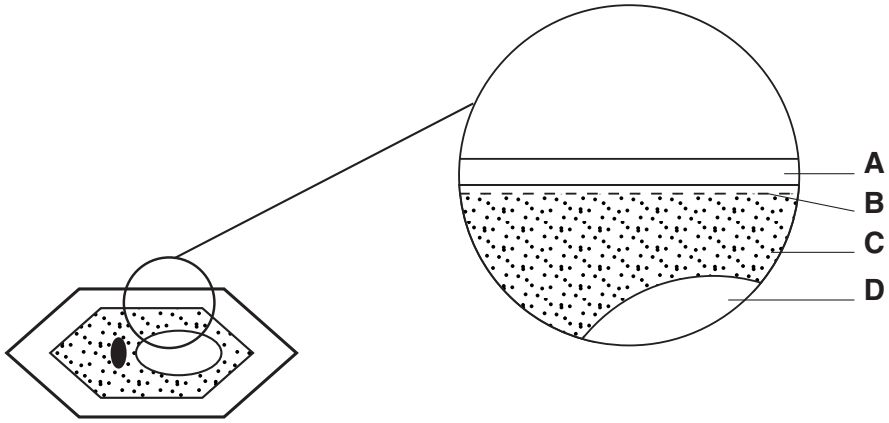

The diagram shows a small part of a plant cell greatly magnified.

Which part controls what enters and leaves the cell?

plant cell

3 When an enzyme molecule has catalysed a chemical reaction in a cell, what happens to it?

A It acts as a catalyst again.

B It is denatured.

C It is digested.

D It is used up by the reaction.

www.theallpapers.com

4 There are four stages in testing a leaf for starch.

1 soften in hot water

2 stain with iodine

3 boil in alcohol

4 boil in water

What is the correct order for these stages?

A	1	2	3	4
B	1	4	3	2
C	3	1	2	4
D	4	3	1	2

5

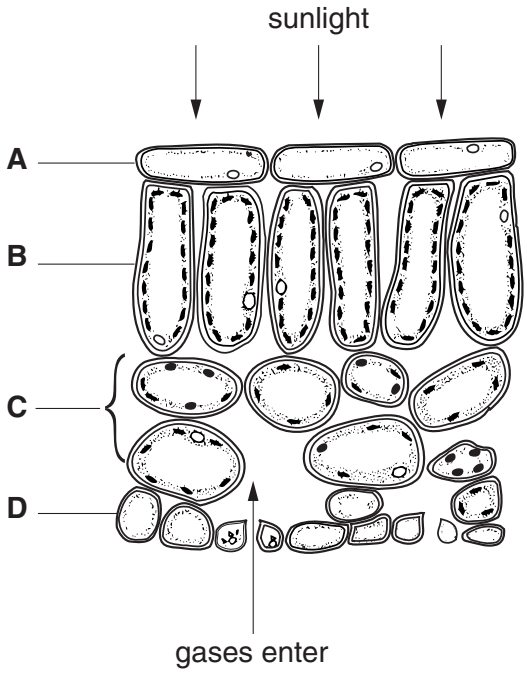

The diagram shows some cells in a leaf of a green plant.

In which layer of cells does most photosynthesis occur?

www.theallpapers.com

6

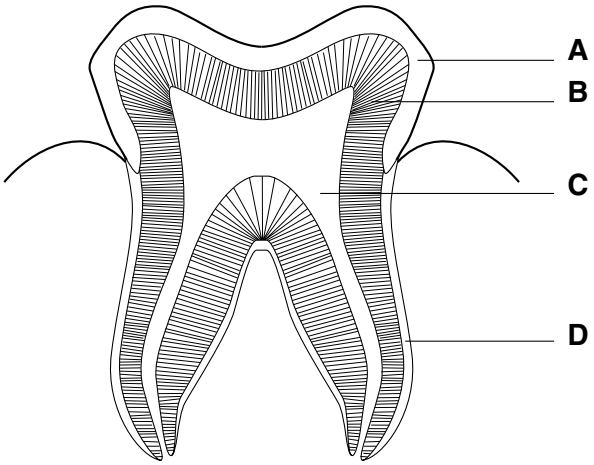

The diagram shows a section through a human tooth.

Which part is made of the hardest material?

7

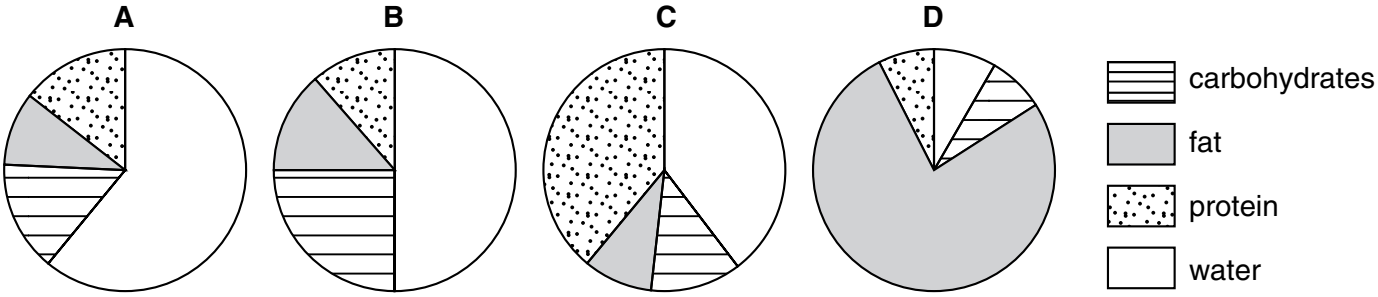

The pie-charts show the compositions of four different foods.

Which food contains the most energy?

www.theallpapers.com

8

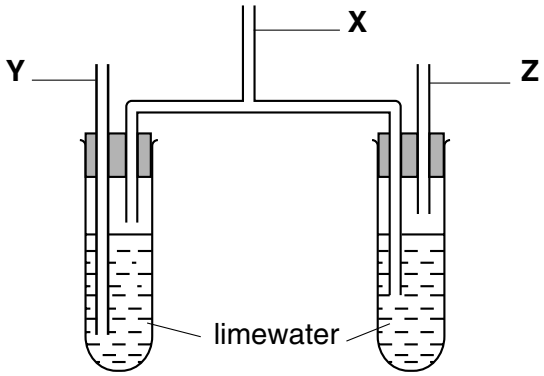

The diagram shows apparatus that can be used to demonstrate that the air breathed out by a person contains more carbon dioxide than the air breathed in.

The person breathes in and out at **X**.

Where does air enter and leave the apparatus?

	air enters at	air leaves at
A	**Y**	**Y**
B	**Y**	**Z**
C	**Z**	**Y**
D	**Z**	**Z**

9 Which cells destroy harmful microorganisms in the blood?

A goblet cells

B platelets

C red blood cells

D white blood cells

www.theallpapers.com

10

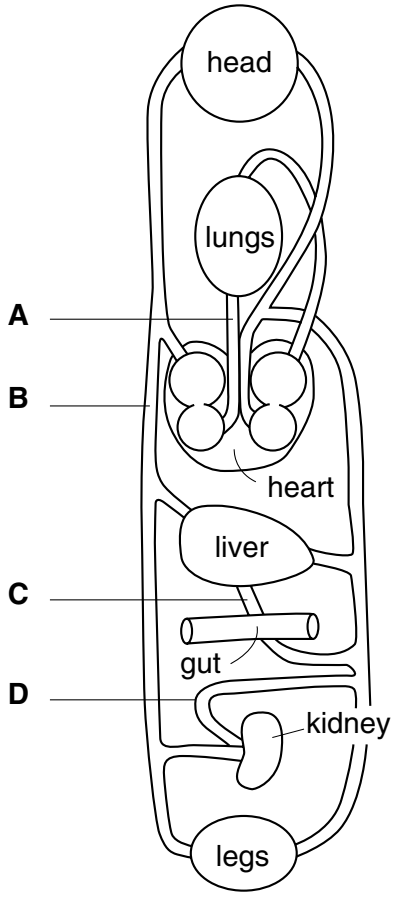

The diagram shows part of the human circulatory system.

Which structure carries oxygenated blood?

www.theallpapers.com

11

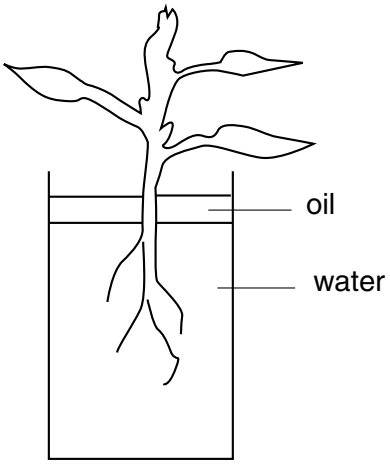

The drawing shows a plant in a container of water. There is a layer of oil on top of the water that stops the water evaporating. The apparatus weighs 300 g.

After two hours it weighs 296 g.

What is the rate of transpiration?

A 150 g water / hour

B 148 g water / hour

C 4 g water / hour

D 2 g water / hour

12 Which organ releases insulin when the blood sugar level is too high?

A kidney

B liver

C pancreas

D stomach

www.theallpapers.com

13

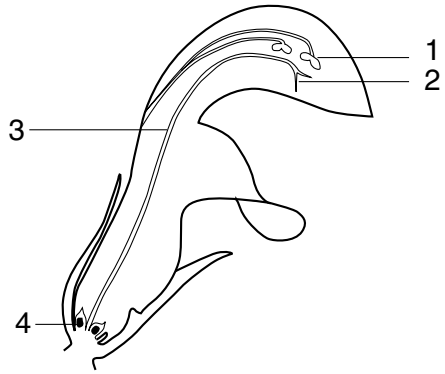

The diagram shows a section through a flower.

Where do the following occur?

	pollination	fertilisation
A	1	2
B	2	4
C	3	1
D	4	3

14 Which process takes place when a sperm joins with an ovum?

A fertilisation

B intercourse

C menstruation

D sterilisation

www.theallpapers.com

15 Which diagrams show the bonding in the molecules of nitrogen and ethene?

	nitrogen	ethene
A	N — N	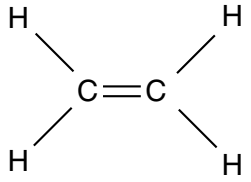
B	N — N	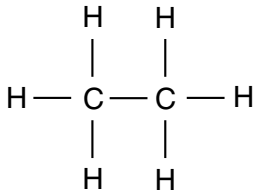
C	N ≡ N	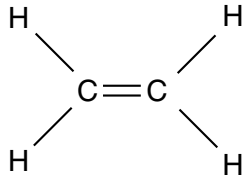
D	N ≡ N	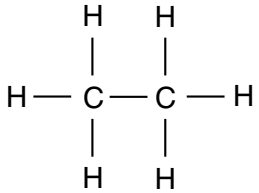

16 The reaction of zinc and sulphur to form zinc sulphide is exothermic.

Which information in the table is correct?

	elements in a mixture of zinc and sulphur	elements in zinc sulphide	energy change during the reaction
A	easy to separate	difficult to separate	heat given out
B	easy to separate	easy to separate	heat taken in
C	difficult to separate	difficult to separate	heat taken in
D	difficult to separate	easy to separate	heat given out

www.theallpapers.com

17 Which substance is an ionic compound?

	melting point	electrical conductivity when melted
A	high	high
B	high	low
C	low	high
D	low	low

18 Bromine is in the same group of the Periodic Table as chlorine.

What are the colour and formula of hydrobromic acid likely to be?

	colour	formula
A	brown	HOBr
B	brown	HBr
C	colourless	HOBr
D	colourless	HBr

19 Which equation shows an **insoluble** base reacting with an acid?

A barium chloride + sulphuric acid $\longrightarrow$ barium sulphate + hydrochloric acid

B magnesium oxide + hydrochloric acid $\longrightarrow$ magnesium chloride + water

C sodium carbonate + hydrochloric acid $\longrightarrow$ sodium chloride + water + carbon dioxide

D zinc + sulphuric acid $\longrightarrow$ zinc sulphate + hydrogen

20 Flame tests are carried out on calcium chloride and copper(II) chloride.

What are the colours of the flames?

	calcium chloride	copper(II) chloride
A	red	blue-green
B	blue-green	lilac
C	lilac	yellow
D	yellow	red

www.theallpapers.com

21 In an experiment, 100 cm^3 of dry air are passed over heated copper turnings until there is no further change in volume (at r.t.p.).

What volume of gas remains?

A 89 cm^3

B 79 cm^3

C 21 cm^3

D 11 cm^3

22

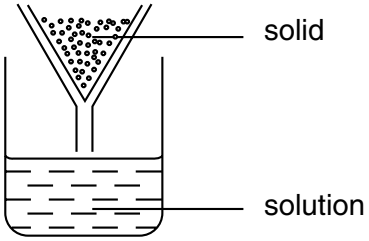

A mixture of copper, magnesium and zinc is added to an excess of dilute sulphuric acid. The resulting mixture is then filtered.

What is the solid left behind?

A copper and magnesium

B copper only

C magnesium and zinc

D zinc only

23 Which statement best describes how and why drinking water is sterilised?

	how	why
A	boiled	bacteria cannot multiply
B	boiled	kills bacteria
C	chlorine added	bacteria cannot multiply
D	chlorine added	kills bacteria

www.theallpapers.com

24 In which experiment does the metal act as a catalyst?

A

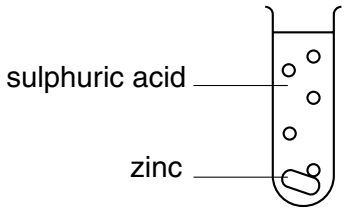

zinc + sulphuric acid ⟶ zinc sulphate + hydrogen

B

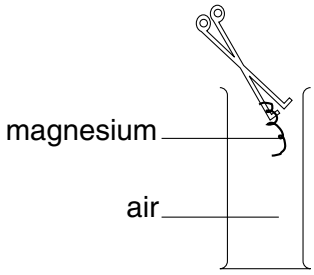

magnesium + oxygen ⟶ magnesium oxide

C

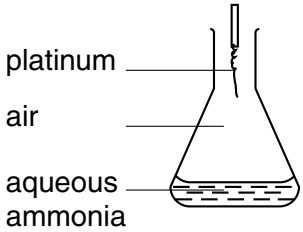

ammonia + oxygen ⟶ nitrogen oxide + water

D

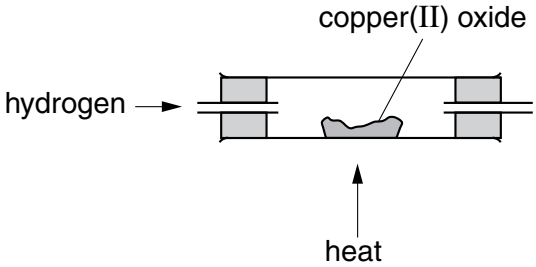

copper(II) oxide + hydrogen ⟶ copper + water

www.theallpapers.com

25

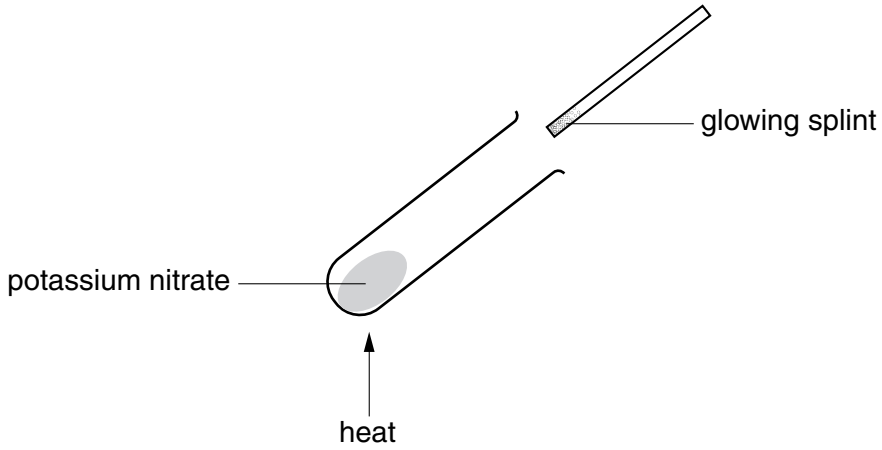

The diagram shows an experiment to investigate the effect of heat on potassium nitrate.

The glowing splint bursts into flame.

What happens to the potassium nitrate when it is heated?

	type of reaction	gas produced
A	combustion	hydrogen
B	combustion	oxygen
C	thermal decomposition	hydrogen
D	thermal decomposition	oxygen

26 The description below of a plastic is incomplete.

To make a plastic, ……1…… of a ……2…… combine to form a long chain ……3……

Which words correctly complete the gaps?

	gap 1	gap 2	gap 3
A	atoms	monomer	polymer
B	atoms	polymer	monomer
C	molecules	monomer	polymer
D	molecules	polymer	monomer

www.theallpapers.com

27 Why is water often used to extinguish fires?

A The boiling point of water is 100 °C.

B Water is a compound containing oxygen and hydrogen.

C Water removes heat from the fire.

D Water reacts with most fuels.

28

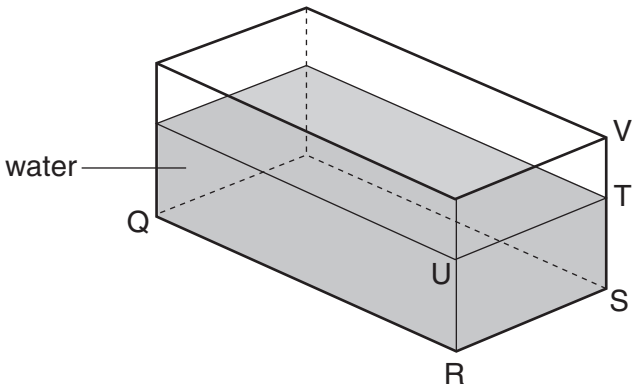

A glass tank contains some water.

The length QR and the width RS of the tank are known.

What other distance needs to be measured in order to be able to calculate the volume of the water?

A ST **B** SV **C** TU **D** TV

29 A tunnel has a length of 50 km. A car takes 20 min to travel between the two ends of the tunnel.

What is the average speed of the car?

A 2.5 km / h

B 16.6 km / h

C 150 km / h

D 1000 km / h

www.theallpapers.com

30

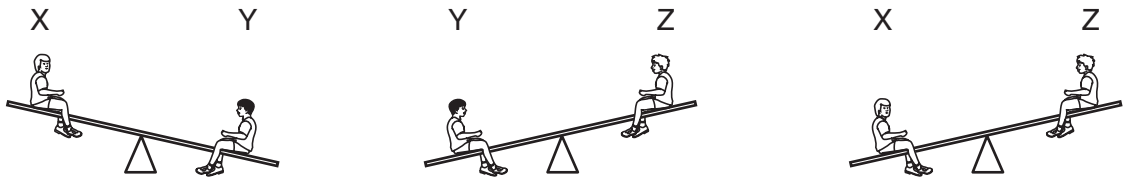

Three children, X, Y and Z, are using a see-saw to compare their weights.

Which line in the table shows the correct order of the children's weights?

	heaviest ⟷		lightest
A	X	Y	Z
B	X	Z	Y
C	Y	X	Z
D	Y	Z	X

31

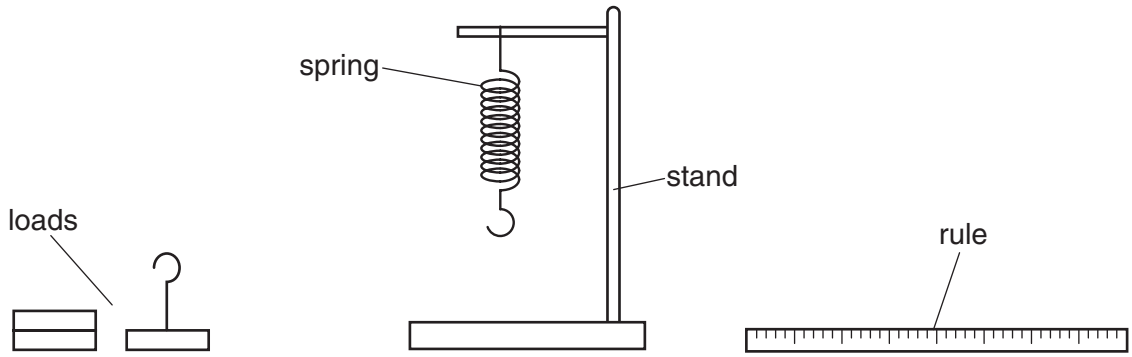

A spring is suspended from a stand. Loads are added and the extensions are measured.

Which graph shows the result of plotting extension against load?

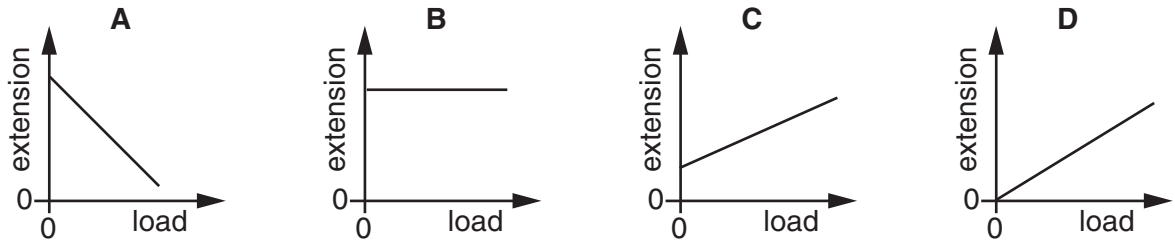

www.theallpapers.com

32 What is the source of the energy converted by a hydro-electric power station?

A hot rocks

B falling water

C oil

D waves

33 When water evaporates, some molecules escape.

Which molecules escape?

A the molecules at the bottom of the liquid with less energy than others

B the molecules at the bottom of the liquid with more energy than others

C the molecules at the surface with less energy than others

D the molecules at the surface with more energy than others

34 A person holds a glass beaker in one hand and fills it quickly with hot water. It takes several seconds before his hand starts to feel the heat.

Why is there this delay?

A Glass is a poor conductor of heat.

B Glass is a good conductor of heat.

C Water is a poor conductor of heat.

D Water is a good conductor of heat.

35 A woman tunes her radio to a station broadcasting on 200 m.

What does the 200 m tell her about the radio wave?

A its amplitude

B its frequency

C its speed

D its wavelength

www.theallpapers.com

36 Which diagram correctly shows rays passing through a camera lens?

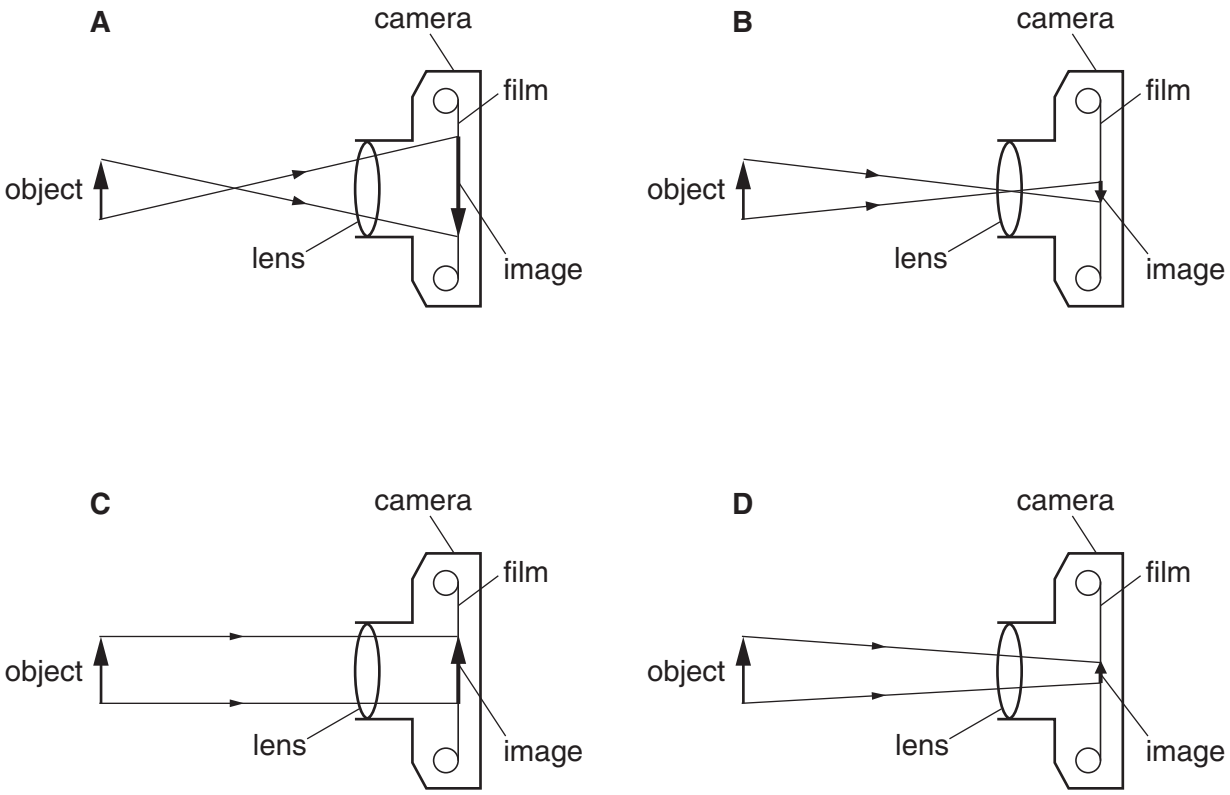

37 When the potential difference (p.d.) across a piece of resistance wire is changed, the current through the wire also changes.

The temperature of the wire is kept the same.

Which graph shows how the p.d. and current are related?

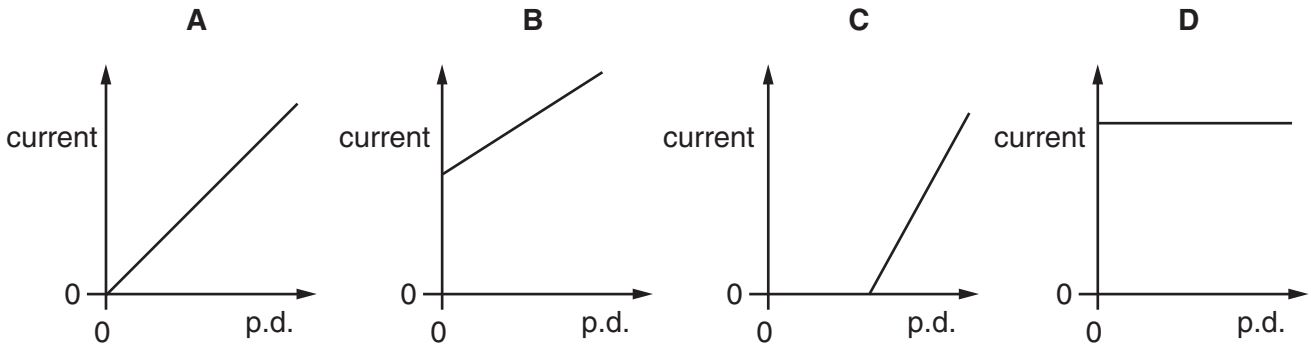

www.theallpapers.com

38

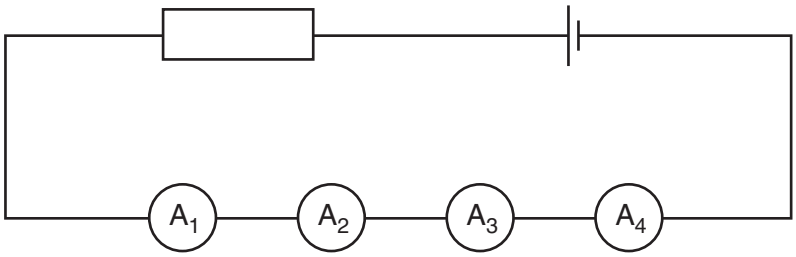

Two faulty ammeters and two perfect ammeters are connected in series in the circuit shown.

The readings on the ammeters are

A_1 2.9 A

A_2 3.1 A

A_3 3.1 A

A_4 3.3 A

Which two ammeters are faulty?

A A_1 and A_2 **B** A_1 and A_4 **C** A_2 and A_3 **D** A_3 and A_4

39

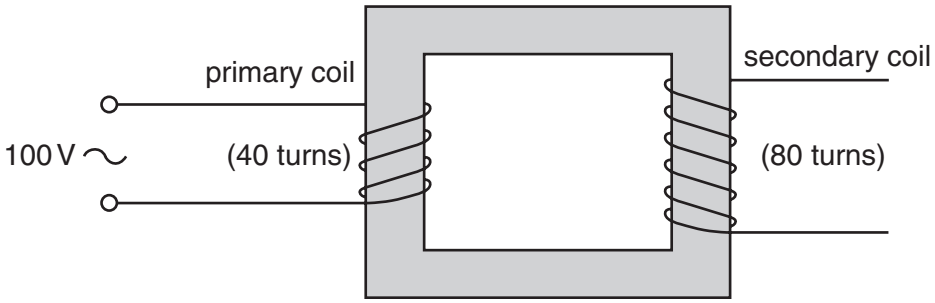

The diagram shows a transformer with an alternating voltage of 100 V applied to the primary coil.

What is the voltage produced across the secondary coil?

A 50 V **B** 100 V **C** 200 V **D** 8000 V

40 Which type of radiation can be stopped by a sheet of paper?

A α-particles

B β-particles

C γ-rays

D X-ray

www.theallpapers.com

BLANK PAGE

www.theallpapers.com

DATA SHEET
The Periodic Table of the Elements

Group I	Group II											Group III	Group IV	Group V	Group VI	Group VII	Group 0
							1 **H** Hydrogen 1										4 **He** Helium 2
7 **Li** Lithium 3	9 **Be** Beryllium 4											11 **B** Boron 5	12 **C** Carbon 6	14 **N** Nitrogen 7	16 **O** Oxygen 8	19 **F** Fluorine 9	20 **Ne** Neon 10
23 **Na** Sodium 11	24 **Mg** Magnesium 12											27 **Al** Aluminium 13	28 **Si** Silicon 14	31 **P** Phosphorus 15	32 **S** Sulphur 16	35.5 **Cl** Chlorine 17	40 **Ar** Argon 18
39 **K** Potassium 19	40 **Ca** Calcium 20	45 **Sc** Scandium 21	48 **Ti** Titanium 22	51 **V** Vanadium 23	52 **Cr** Chromium 24	55 **Mn** Manganese 25	56 **Fe** Iron 26	59 **Co** Cobalt 27	59 **Ni** Nickel 28	64 **Cu** Copper 29	65 **Zn** Zinc 30	70 **Ga** Gallium 31	73 **Ge** Germanium 32	75 **As** Arsenic 33	79 **Se** Selenium 34	80 **Br** Bromine 35	84 **Kr** Krypton 36
85 **Rb** Rubidium 37	88 **Sr** Strontium 38	89 **Y** Yttrium 39	91 **Zr** Zirconium 40	93 **Nb** Niobium 41	96 **Mo** Molybdenum 42	**Tc** Technetium 43	101 **Ru** Ruthenium 44	103 **Rh** Rhodium 45	106 **Pd** Palladium 46	108 **Ag** Silver 47	112 **Cd** Cadmium 48	115 **In** Indium 49	119 **Sn** Tin 50	122 **Sb** Antimony 51	128 **Te** Tellurium 52	127 **I** Iodine 53	131 **Xe** Xenon 54
133 **Cs** Caesium 55	137 **Ba** Barium 56	139 **La** Lanthanum 57 *	178 **Hf** Hafnium 72	181 **Ta** Tantalum 73	184 **W** Tungsten 74	186 **Re** Rhenium 75	190 **Os** Osmium 76	192 **Ir** Iridium 77	195 **Pt** Platinum 78	197 **Au** Gold 79	201 **Hg** Mercury 80	204 **Tl** Thallium 81	207 **Pb** Lead 82	209 **Bi** Bismuth 83	**Po** Polonium 84	**At** Astatine 85	**Rn** Radon 86
Fr Francium 87	226 **Ra** Radium 88	227 **Ac** Actinium 89 †															

140 **Ce** Cerium 58	141 **Pr** Praseodymium 59	144 **Nd** Neodymium 60	**Pm** Promethium 61	150 **Sm** Samarium 62	152 **Eu** Europium 63	157 **Gd** Gadolinium 64	159 **Tb** Terbium 65	162 **Dy** Dysprosium 66	165 **Ho** Holmium 67	167 **Er** Erbium 68	169 **Tm** Thulium 69	173 **Yb** Ytterbium 70	175 **Lu** Lutetium 71
232 **Th** Thorium 90	**Pa** Protactinium 91	238 **U** Uranium 92	**Np** Neptunium 93	**Pu** Plutonium 94	**Am** Americium 95	**Cm** Curium 96	**Bk** Berkelium 97	**Cf** Californium 98	**Es** Einsteinium 99	**Fm** Fermium 100	**Md** Mendelevium 101	**No** Nobelium 102	**Lr** Lawrencium 103

*58-71 Lanthanoid series
†90-103 Actinoid series

Key

a	a = relative atomic mass
X	**X** = atomic symbol
b	b = proton (atomic) number

The volume of one mole of any gas is 24 dm^3 at room temperature and pressure (r.t.p.).

www.theallpapers.com