UNIVERSITY OF CAMBRIDGE INTERNATIONAL EXAMINATIONS
International General Certificate of Secondary Education

PHYSICAL SCIENCE **0652/01**

Paper 1 Multiple Choice

October/November 2004

45 minutes

Additional Materials: Multiple Choice Answer Sheet
Soft clean eraser
Soft pencil (type B or HB is recommended)

READ THESE INSTRUCTIONS FIRST

Write in soft pencil.
Do not use staples, paper clips, highlighters, glue or correction fluid.
Write your name, Centre number and candidate number on the answer sheet in the spaces provided unless this has been done for you.

There are **forty** questions on this paper. Answer **all** questions. For each question there are four possible answers **A**, **B**, **C**, and **D**.
Choose the **one** you consider correct and record your choice in **soft pencil** on the separate answer sheet.

Read the instructions on the answer sheet very carefully.

Each correct answer will score one mark. A mark will not be deducted for a wrong answer.
Any rough working should be done in this booklet.
A copy of the Periodic Table is printed on page 16.

This document consists of **16** printed pages.

IB04 11_0652_01/2RP
© UCLES 2004

UNIVERSITY of CAMBRIDGE
International Examinations

www.theallpapers.com

1 Which change of state is brought about by heating?

A solid → liquid

B gas → solid

C gas → liquid

D liquid → solid

2

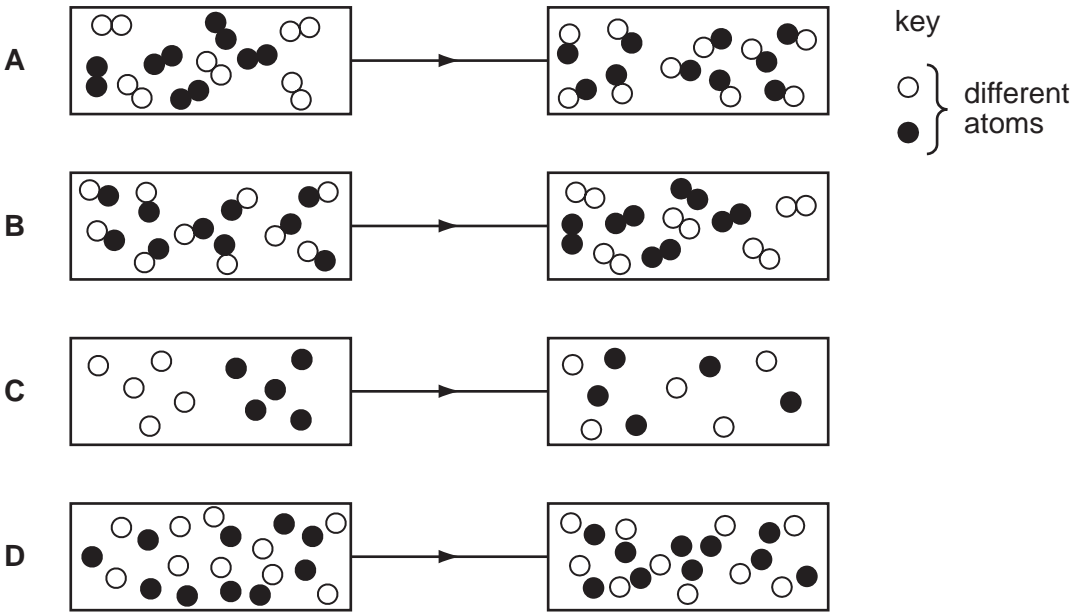

Which diagram shows the process of diffusion?

3 Fractional distillation can be used to separate the components in crude oil because the components have different

A boiling points.

B densities.

C melting points.

D volumes.

www.theallpapers.com

4 Propanone, a liquid covalent compound, is soluble in water.

Sodium chloride, a solid ionic compound, is also soluble in water.

Do these compounds conduct electricity when liquid and when in solution?

	propanone		sodium chloride	
	liquid	in solution	liquid	in solution
A	✓	✗	✗	✓
B	✗	✓	✗	✓
C	✗	✓	✓	✓
D	✗	✗	✓	✓

5

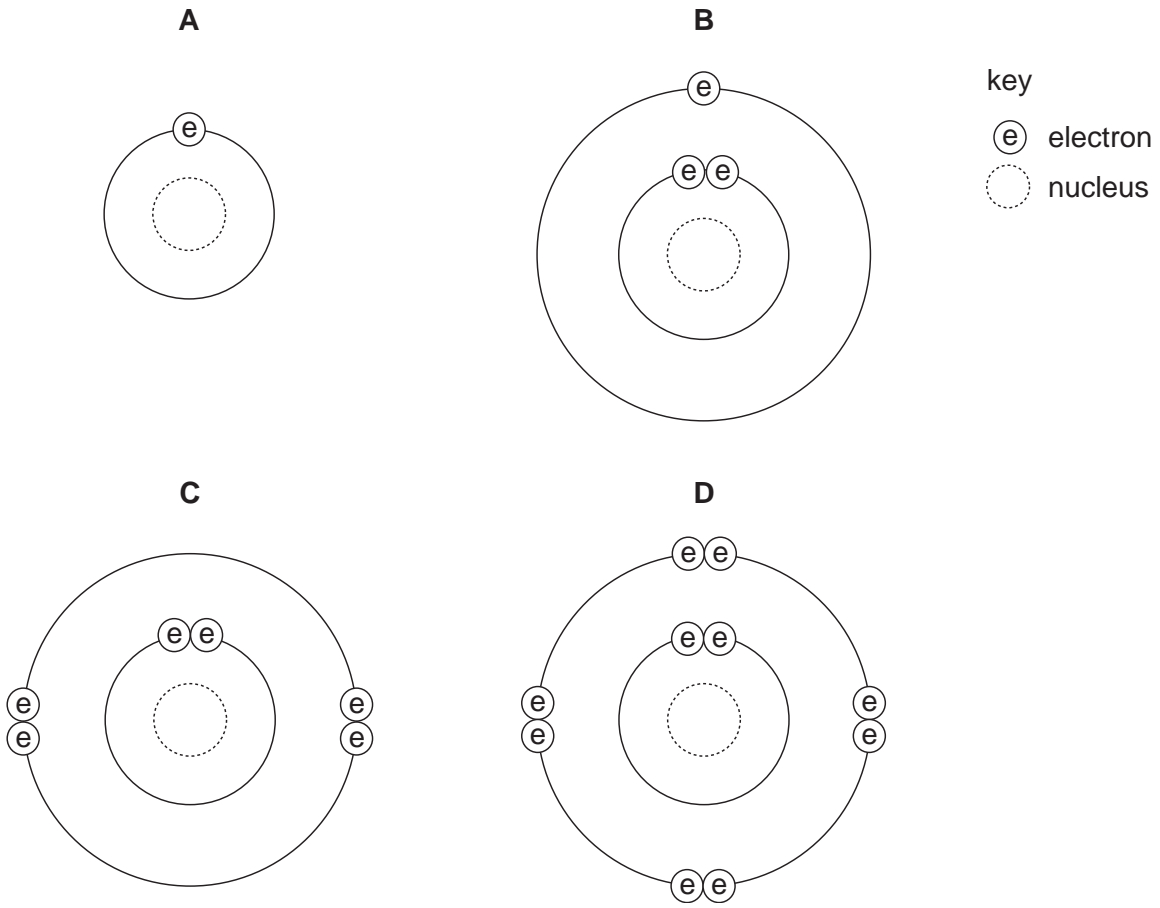

Which diagram shows the electronic structure of a noble gas?

www.theallpapers.com

6 What are the charges on the calcium ion and the chloride ion in calcium chloride?

	calcium ion	chloride ion
A	+1	–1
B	+1	–2
C	+2	–1
D	–2	+1

7 The table shows the electronic structures of four atoms.

Which atom would form an ion with a negative charge?

	electronic structure
A	2, 8, 1
B	2, 8, 2
C	2, 8, 7
D	2, 8, 8

8 Which compound contains three different non-metallic elements?

A C_2H_5Cl **B** $LiBH_4$ **C** SeO_2 **D** Si_2H_6

9 When drops of water are added to a sample of an anhydrous salt, a reaction occurs.

How can the reaction be reversed?

A cool the salt

B crystallise the salt

C filter the salt

D heat the salt

© UCLES 2004

www.theallpapers.com

10

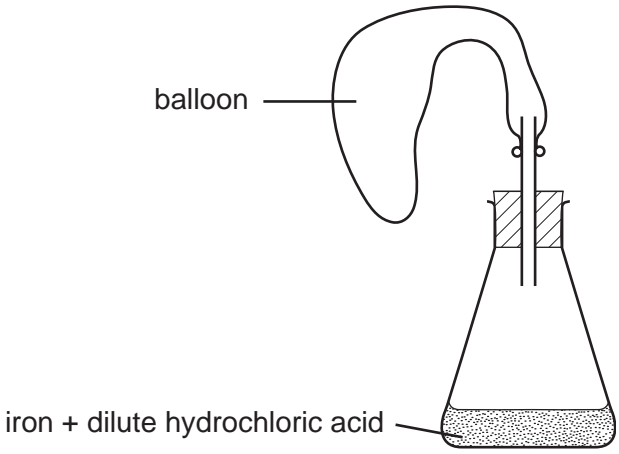

The diagram shows apparatus being used to fill a balloon with hydrogen.

Which form of iron makes the balloon fill most quickly?

A a lump

B pieces of wire

C a powder

D thin sheets

11

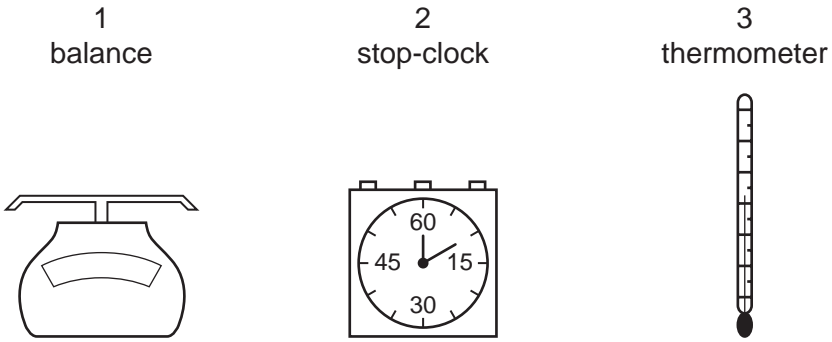

The diagrams show some pieces of laboratory equipment.

Which of these pieces of equipment are needed to find out whether dissolving salt in water is an endothermic process?

A 1 only **B** 1 and 2 only **C** 1 and 3 only **D** 3 only

www.theallpapers.com

12

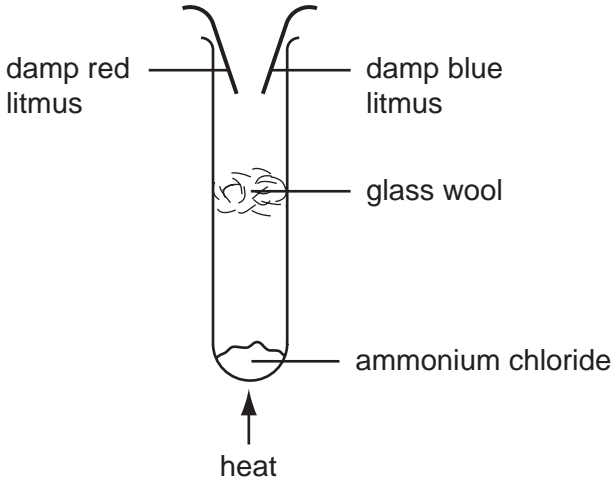

Ammonium chloride is heated as shown and two gases, **X** and **Y**, are formed.

Gas **X** turns the red litmus paper blue and then gas **Y** turns the blue litmus paper red.

What does this experiment show about gas **X**?

	X is	
A	ammonia	acidic
B	ammonia	basic
C	hydrogen chloride	acidic
D	hydrogen chloride	basic

13 Samples of sodium oxide and sulphur dioxide are dissolved in water.

What could be the pH values of the solutions formed?

	sodium oxide	sulphur dioxide
A	5	5
B	5	10
C	10	5
D	10	10

© UCLES 2004

www.theallpapers.com

14

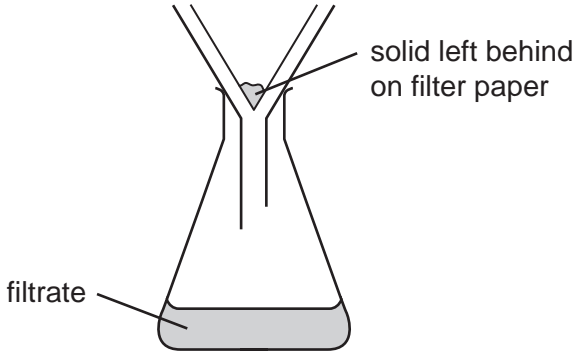

An excess of powder **Y** is added to hot, dilute sulphuric acid.

The excess of **Y** is then removed by filtering as shown.

The solid left behind on the filter paper and the filtrate are coloured.

What could **Y** be?

A copper

B copper(II) oxide

C zinc

D zinc oxide

15 Limestone is used as the raw material in a lime kiln. The equation for the reaction occurring in the lime kiln is shown.

$$CaCO_3 \rightarrow CaO + CO_2$$

Which type of reaction is this?

A decomposition

B neutralisation

C oxidation

D reduction

16 Two cooking pans, X and Y, are the same size and shape. X is made of aluminium and Y is made of iron.

Which pan, X or Y, is the heavier and which is more likely to rust?

	is heavier	more likely to rust
A	X	X
B	X	Y
C	Y	X
D	Y	Y

www.theallpapers.com

17

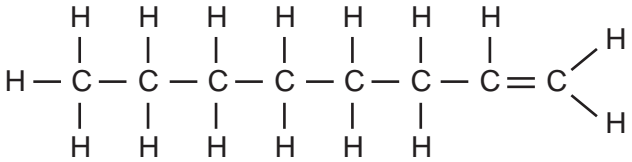

The structure of an organic compound is shown.

To which homologous series does this compound belong?

A acids

B alcohols

C alkanes

D alkenes

18

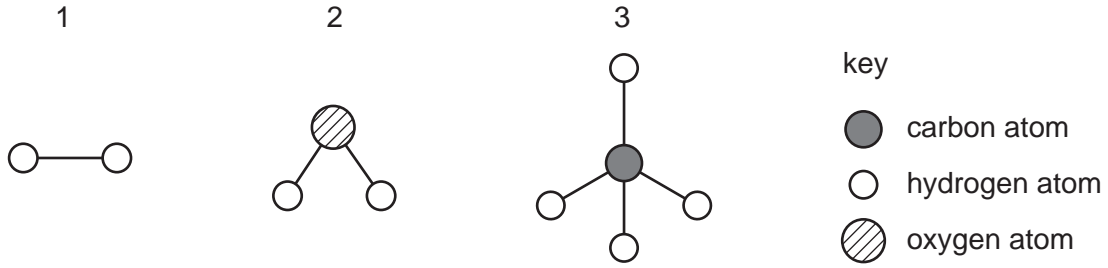

The diagrams show models of three molecules.

Which of these molecules is formed by the incomplete combustion of ethane?

	1	2	3
A	✓	✓	✓
B	✓	✗	✗
C	✗	✓	✗
D	✗	✗	✓

19 Which of acetylene, butane and charcoal are classified as hydrocarbon fuels?

	yes	no
A	acetylene, butane	charcoal
B	acetylene	butane, charcoal
C	butane, charcoal	acetylene
D	charcoal	acetylene, butane

www.theallpapers.com

20

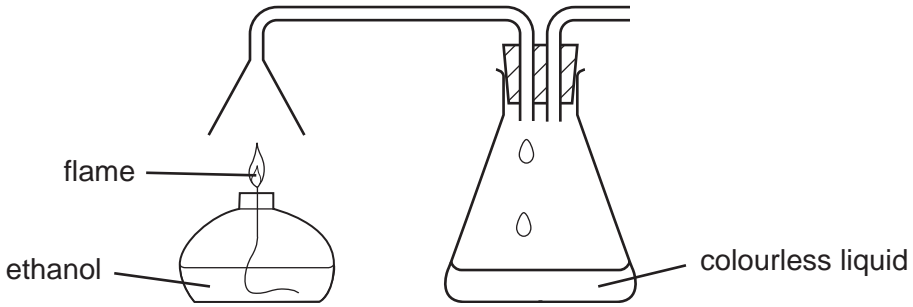

The combustion of ethanol can be investigated by using a simple burner.

What is the colourless liquid collected in the flask?

A ethanoic acid

B ethanol

C ethene

D water

21

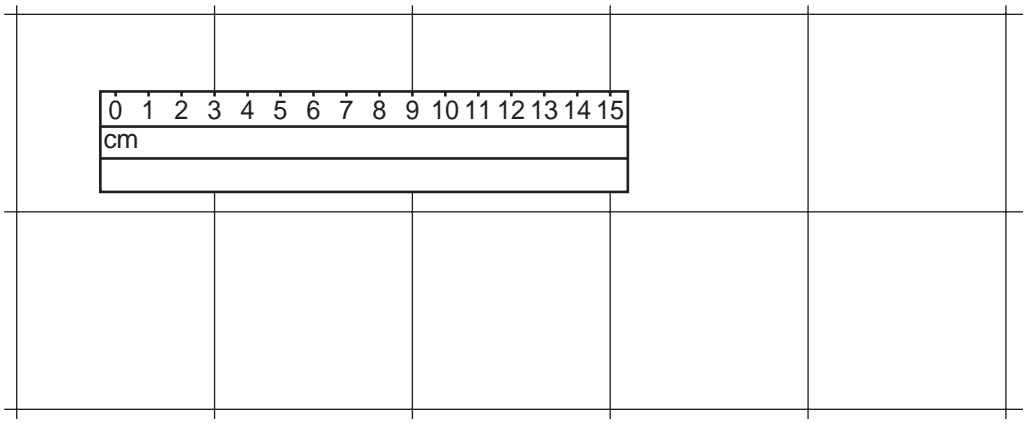

A floor is covered with square tiles. The diagram shows a ruler on the tiles.

How long is one tile?

A 3 cm **B** 6 cm **C** 9 cm **D** 12 cm

www.theallpapers.com

22

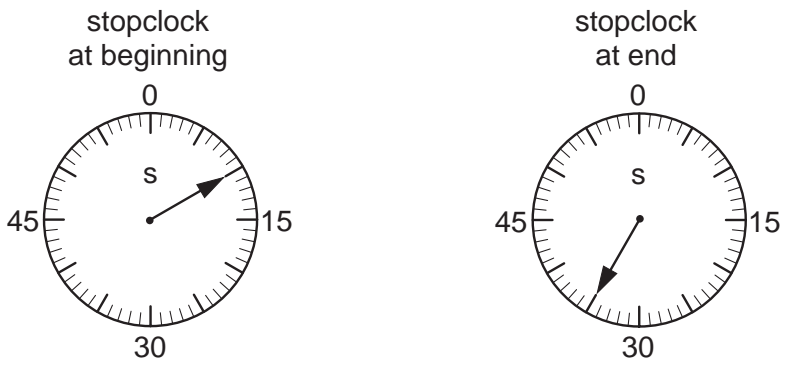

The diagrams show the times on a stopclock at the beginning and at the end of an experiment.

How long did the experiment take?

A 10 s **B** 25 s **C** 35 s **D** 45 s

23

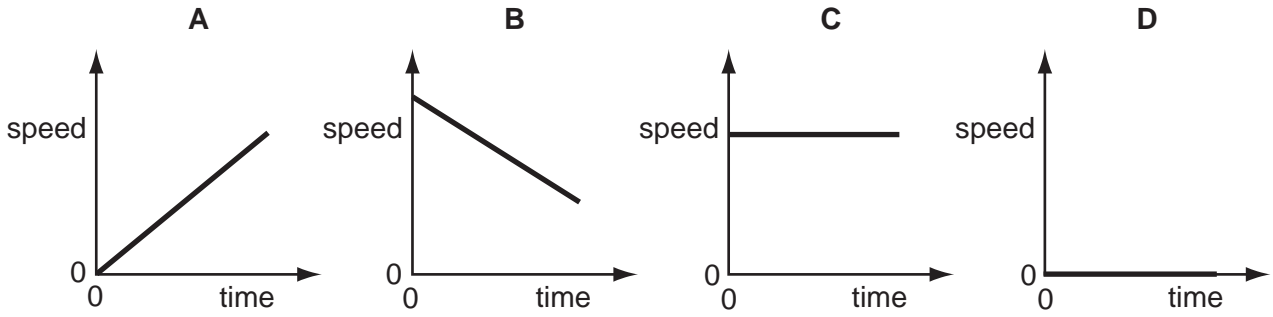

Which speed / time graph applies to an object at rest?

24

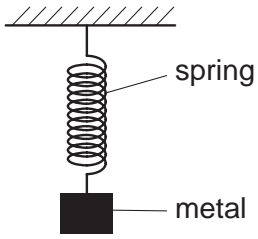

A spring is stretched by hanging a piece of metal from it.

What is the name given to the force that stretches the spring?

A friction

B mass

C power

D weight

www.theallpapers.com

25

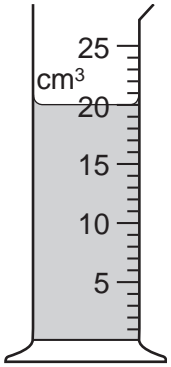

The diagram shows some liquid in a measuring cylinder. The mass of the liquid is 16 g.

What is the density of the liquid?

A 320 g / cm^3 **B** 36 g / cm^3 **C** 1.25 g / cm^3 **D** 0.8 g / cm^3

26

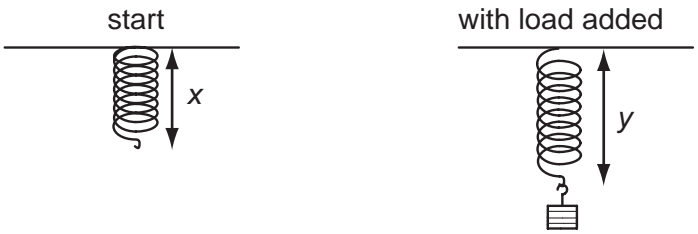

A student carries out an experiment to plot an extension / load graph for a spring. The diagrams show the apparatus at the start of the experiment and with a load added.

What is the extension caused by the load?

A x **B** y **C** $y + x$ **D** $y - x$

27

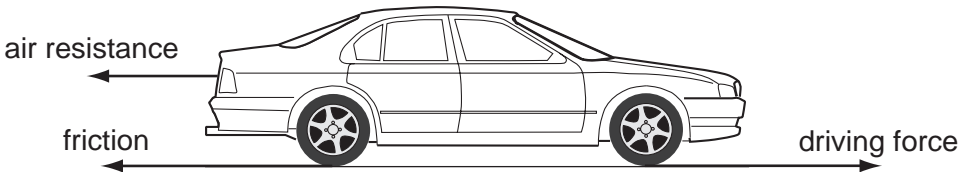

Three horizontal forces act on a car that is moving along a straight, level road.

Which combination of forces would result in the car moving at constant speed?

	air resistance	friction	driving force
A	200 N	1000 N	800 N
B	800 N	1000 N	200 N
C	800 N	200 N	1000 N
D	1000 N	200 N	800 N

www.theallpapers.com

28 A child pushes a toy car along a level floor and then lets it go.

As the car slows down, what is the main energy change?

A from chemical to heat

B from chemical to kinetic

C from kinetic to gravitational (potential)

D from kinetic to heat

29 A beaker of water is heated at its base.

Why does the water at the base rise?

A It contracts and becomes less dense.

B It contracts and becomes more dense.

C It expands and becomes less dense.

D It expands and becomes more dense.

30

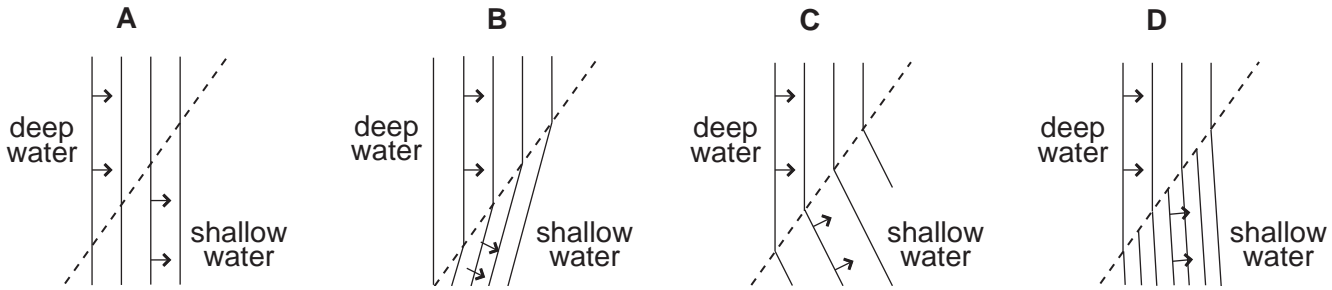

Waves move from deep water to shallow water where they are slower.

Which diagram shows what happens to the waves?

31 Which type of radiation lies between visible light and microwaves in the electromagnetic spectrum?

A infra-red

B radio waves

C ultra-violet

D X-rays

www.theallpapers.com

32

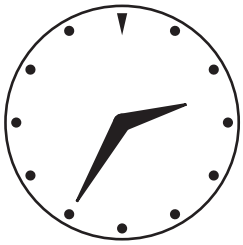

The diagram shows the image of a clockface in a plane mirror.

Which of these times is shown?

A 02.25 **B** 02.35 **C** 09.25 **D** 09.35

33 What is the approximate range of audible frequencies for most humans?

A 10 Hz to 10 000 Hz

B 20 Hz to 20 000 Hz

C 10 kHz to 10 000 kHz

D 20 kHz to 20 000 kHz

34

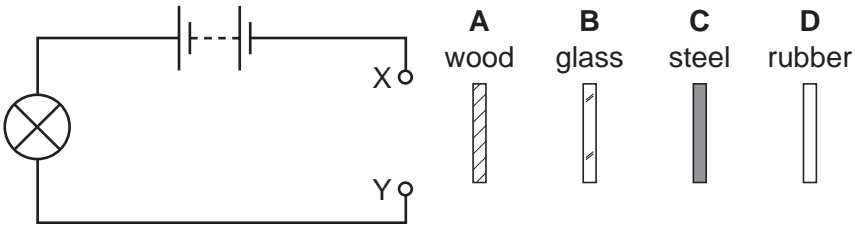

A circuit is set up with a gap between two terminals X and Y. The four strips of material shown in the diagram are connected in turn across the gap.

Which strip completes the circuit so that the lamp lights?

35 A pupil measures the potential difference across a device and the current in it.

Which calculation gives the resistance of the device?

A current + potential difference

B current ÷ potential difference

C potential difference ÷ current

D potential difference x current

www.theallpapers.com

36

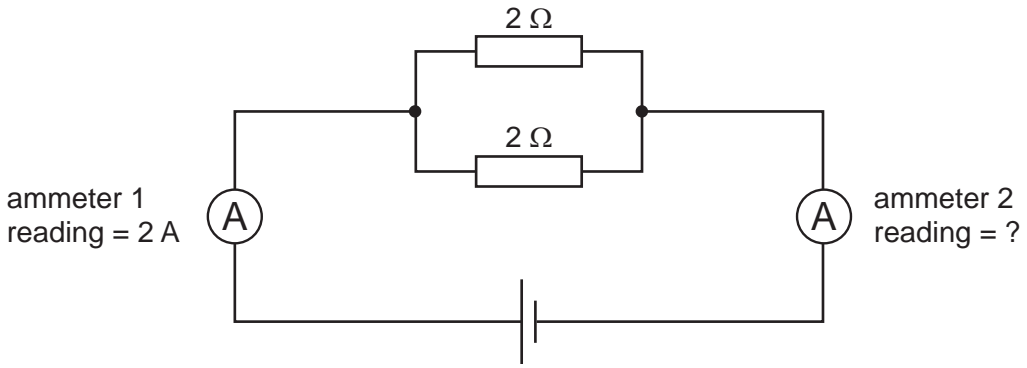

In the circuit shown, the reading on ammeter 1 is 2 A.

What is the reading on ammeter 2?

A 0 A **B** 1 A **C** 2 A **D** 4 A

37

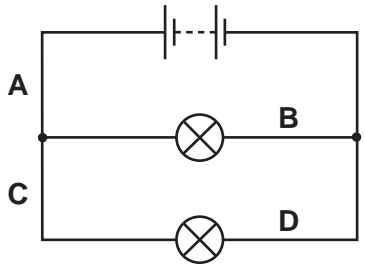

In which position in the circuit shown should a switch be placed so that both lamps can be switched on or off at the same time?

38 Which particles are emitted during thermionic emission?

A electrons

B ions

C neutrons

D protons

www.theallpapers.com

39

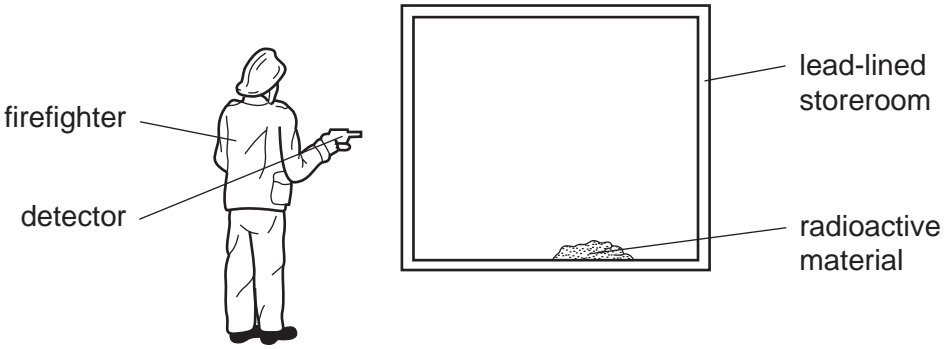

During a fire in a laboratory storeroom, some radioactive material was spilled. A firefighter detected radiation through the lead-lined walls of the storeroom. The radiation was emitted by the radioactive material.

Which type of radiation was being detected?

A alpha-particles

B beta-particles

C gamma-rays

D X-rays

40 How many neutrons are in a nucleus of $^{14}_{6}C$?

A 0 **B** 6 **C** 8 **D** 14

Every reasonable effort has been made to trace all copyright holders. The publishers would be pleased to hear from anyone whose rights we have unwittingly infringed.

www.theallpapers.com

DATA SHEET
The Periodic Table of the Elements

Group I	Group II											Group III	Group IV	Group V	Group VI	Group VII	Group 0
							1 H Hydrogen 1										4 He Helium 2
7 Li Lithium 3	9 Be Beryllium 4											11 B Boron 5	12 C Carbon 6	14 N Nitrogen 7	16 O Oxygen 8	19 F Fluorine 9	20 Ne Neon 10
23 Na Sodium 11	24 Mg Magnesium 12											27 Al Aluminium 13	28 Si Silicon 14	31 P Phosphorus 15	32 S Sulphur 16	35.5 Cl Chlorine 17	40 Ar Argon 18
39 K Potassium 19	40 Ca Calcium 20	45 Sc Scandium 21	48 Ti Titanium 22	51 V Vanadium 23	52 Cr Chromium 24	55 Mn Manganese 25	56 Fe Iron 26	59 Co Cobalt 27	59 Ni Nickel 28	64 Cu Copper 29	65 Zn Zinc 30	70 Ga Gallium 31	73 Ge Germanium 32	75 As Arsenic 33	79 Se Selenium 34	80 Br Bromine 35	84 Kr Krypton 36
85 Rb Rubidium 37	88 Sr Strontium 38	89 Y Yttrium 39	91 Zr Zirconium 40	93 Nb Niobium 41	96 Mo Molybdenum 42	Tc Technetium 43	101 Ru Ruthenium 44	103 Rh Rhodium 45	106 Pd Palladium 46	108 Ag Silver 47	112 Cd Cadmium 48	115 In Indium 49	119 Sn Tin 50	122 Sb Antimony 51	128 Te Tellurium 52	127 I Iodine 53	131 Xe Xenon 54
133 Cs Caesium 55	137 Ba Barium 56	139 La Lanthanum 57 *	178 Hf Hafnium 72	181 Ta Tantalum 73	184 W Tungsten 74	186 Re Rhenium 75	190 Os Osmium 76	192 Ir Iridium 77	195 Pt Platinum 78	197 Au Gold 79	201 Hg Mercury 80	204 Tl Thallium 81	207 Pb Lead 82	209 Bi Bismuth 83	Po Polonium 84	At Astatine 85	Rn Radon 86
Fr Francium 87	226 Ra Radium 88	227 Ac Actinium 89															

140 Ce Cerium 58	141 Pr Praseodymium 59	144 Nd Neodymium 60	Pm Promethium 61	150 Sm Samarium 62	152 Eu Europium 63	157 Gd Gadolinium 64	159 Tb Terbium 65	162 Dy Dysprosium 66	165 Ho Holmium 67	167 Er Erbium 68	169 Tm Thulium 69	173 Yb Ytterbium 70	175 Lu Lutetium 71
232 Th Thorium 90	Pa Protactinium 91	238 U Uranium 92	Np Neptunium 93	Pu Plutonium 94	Am Americium 95	Cm Curium 96	Bk Berkelium 97	Cf Californium 98	Es Einsteinium 99	Fm Fermium 100	Md Mendelevium 101	No Nobelium 102	Lr Lawrencium 103

*58-71 Lanthanoid series
90-103 Actinoid series

Key

a X b	a = relative atomic mass X = atomic symbol b = proton (atomic) number

The volume of one mole of any gas is 24 dm^3 at room temperature and pressure (r.t.p.).

University of Cambridge International Examinations is part of the University of Cambridge Local Examinations Syndicate (UCLES), which is itself a department of the University of Cambridge.

© UCLES 2004

www.theallpapers.com