UNIVERSITY OF CAMBRIDGE INTERNATIONAL EXAMINATIONS
International General Certificate of Secondary Education

CANDIDATE NAME	

CENTRE NUMBER						CANDIDATE NUMBER				

0748000447

ADDITIONAL MATHEMATICS **0606/13**

Paper 1 **October/November 2013**

2 hours

Candidates answer on the Question Paper.

Additional Materials: Electronic calculator

READ THESE INSTRUCTIONS FIRST

Write your Centre number, candidate number and name on all the work you hand in.
Write in dark blue or black pen.
You may use a pencil for any diagrams or graphs.
Do not use staples, paper clips, highlighters, glue or correction fluid.
DO **NOT** WRITE IN ANY BARCODES.

Answer **all** the questions.
Give non-exact numerical answers correct to 3 significant figures, or 1 decimal place in the case of angles in degrees, unless a different level of accuracy is specified in the question.
The use of an electronic calculator is expected, where appropriate.
You are reminded of the need for clear presentation in your answers.

At the end of the examination, fasten all your work securely together.
The number of marks is given in brackets [ ] at the end of each question or part question.
The total number of marks for this paper is 80.

This document consists of **16** printed pages.

DC (NH/CGW) 67137/4
© UCLES 2013

UNIVERSITY of CAMBRIDGE International Examinations

www.theallpapers.com

Mathematical Formulae

1. ALGEBRA

Quadratic Equation

For the equation $ax^2 + bx + c = 0$,

$$x = \frac{-b \pm \sqrt{b^2 - 4ac}}{2a}.$$

Binomial Theorem

$$(a + b)^n = a^n + \binom{n}{1}a^{n-1}b + \binom{n}{2}a^{n-2}b^2 + \ldots + \binom{n}{r}a^{n-r}b^r + \ldots + b^n,$$

where n is a positive integer and $\binom{n}{r} = \frac{n!}{(n-r)!r!}$.

2. TRIGONOMETRY

Identities

$$\sin^2 A + \cos^2 A = 1$$

$$\sec^2 A = 1 + \tan^2 A$$

$$\operatorname{cosec}^2 A = 1 + \cot^2 A$$

Formulae for ΔABC

$$\frac{a}{\sin A} = \frac{b}{\sin B} = \frac{c}{\sin C}$$

$$a^2 = b^2 + c^2 - 2bc \cos A$$

$$\Delta = \frac{1}{2}bc \sin A$$

© UCLES 2013

www.theallpapers.com

For Examiner's Use

1 The coefficient of x^2 in the expansion of $(2 + px)^6$ is 60.

(i) Find the value of the positive constant p. [3]

(ii) Using your value of p, find the coefficient of x^2 in the expansion of $(3 - x)(2 + px)^6$. [3]

www.theallpapers.com

2 Solve $2\lg y - \lg(5y + 60) = 1$. [5]

For Examiner's Use

www.theallpapers.com

3 Show that $\tan^2\theta - \sin^2\theta = \sin^4\theta\sec^2\theta$. [4]

For Examiner's Use

www.theallpapers.com

For Examiner's Use

4 A curve has equation $y = \dfrac{e^{2x}}{(x+3)^2}$.

(i) Show that $\dfrac{dy}{dx} = \dfrac{Ae^{2x}(x+2)}{(x+3)^3}$, where A is a constant to be found. [4]

(ii) Find the exact coordinates of the point on the curve where $\dfrac{dy}{dx} = 0$. [2]

www.theallpapers.com

For Examiner's Use

5 For $x \in \mathbb{R}$, the functions f and g are defined by

$$f(x) = 2x^3,$$

$$g(x) = 4x - 5x^2.$$

(i) Express $f^2\left(\frac{1}{2}\right)$ as a power of 2. [2]

(ii) Find the values of x for which f and g are increasing at the same rate with respect to x. [4]

www.theallpapers.com

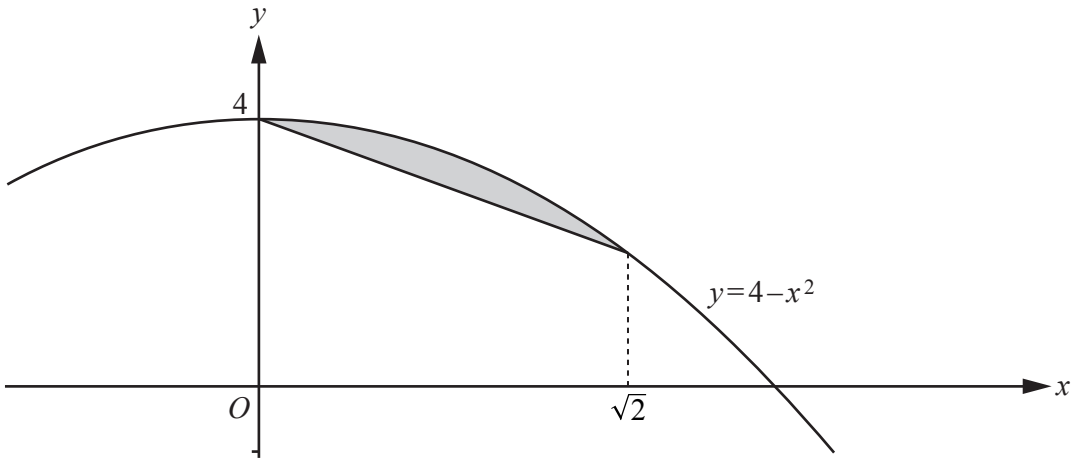

6 Do not use a calculator in this question.

For Examiner's Use

The diagram shows part of the curve $y = 4 - x^2$.

Show that the area of the shaded region can be written in the form $\frac{\sqrt{2}}{p}$, where p is an integer to be found. [6]

www.theallpapers.com

For Examiner's Use

7 It is given that $\mathbf{A} = \begin{pmatrix} 2t & 2 \\ t^2 - t + 1 & t \end{pmatrix}$.

(i) Find the value of t for which det $\mathbf{A} = 1$. [3]

(ii) In the case when $t = 3$, find $\mathbf{A}^{-1}$ and hence solve

$$3x + y = 5,$$
$$7x + 3y = 11.$$

[5]

www.theallpapers.com

For Examiner's Use

8

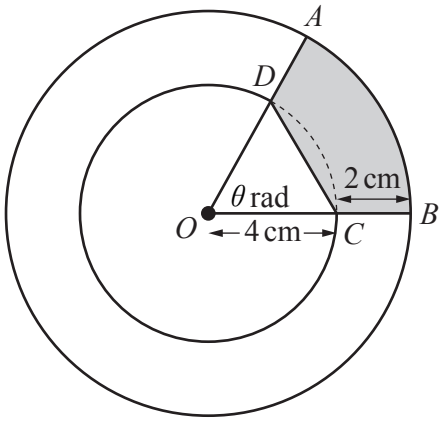

The diagram shows two concentric circles, centre O, radii 4 cm and 6 cm. The points A and B lie on the larger circle and the points C and D lie on the smaller circle such that ODA and OCB are straight lines.

(i) Given that the area of triangle OCD is $7.5\,\text{cm}^2$, show that $\theta = 1.215$ radians, to 3 decimal places. [2]

(ii) Find the perimeter of the shaded region. [4]

www.theallpapers.com

(iii) Find the area of the shaded region. [3]

For Examiner's Use

www.theallpapers.com

9 **(a)** **(i)** Solve $6\sin^2 x = 5 + \cos x$ for $0° < x < 180°$. [4]

For Examiner's Use

(ii) Hence, or otherwise, solve $6\cos^2 y = 5 + \sin y$ for $0° < y < 180°$. [3]

www.theallpapers.com

(b) Solve $4\cot^2 z - 3\cot z = 0$ for $0 < z < \pi$ radians. [4]

For Examiner's Use

www.theallpapers.com

For Examiner's Use

10 The variables s and t are related by the equation $t = ks^n$, where k and n are constants. The table below shows values of variables s and t.

s	2	4	6	8
t	25.00	6.25	2.78	1.56

(i) A straight line graph is to be drawn for this information with $\lg t$ plotted on the vertical axis. State the variable which must be plotted on the horizontal axis. [1]

(ii)

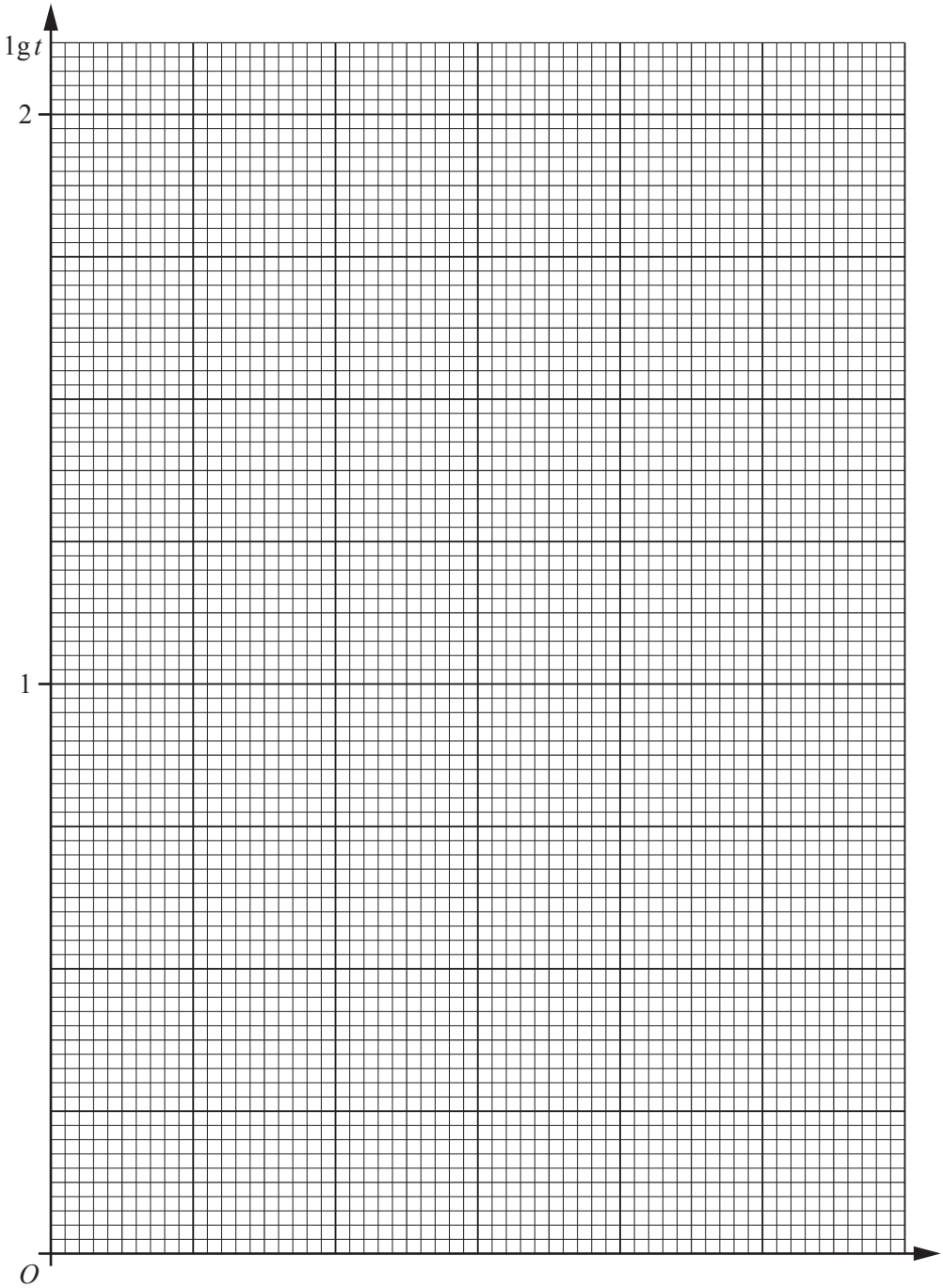

Draw this straight line graph on the grid below. [3]

www.theallpapers.com

(iii) Use your graph to find the value of k and of n. [4]

For Examiner's Use

(iv) Estimate the value of s when $t = 4$. [2]

Question 11 is printed on the next page.

www.theallpapers.com

For Examiner's Use

11 **(i)** Given that $\int_0^k \left(2e^{2x} - \frac{5}{2}e^{-2x}\right) dx = \frac{3}{4}$, where k is a constant, show that

$$4e^{4k} - 12e^{2k} + 5 = 0.$$ [5]

(ii) Using a substitution of $y = e^{2k}$, or otherwise, find the possible values of k. [4]

Permission to reproduce items where third-party owned material protected by copyright is included has been sought and cleared where possible. Every reasonable effort has been made by the publisher (UCLES) to trace copyright holders, but if any items requiring clearance have unwittingly been included, the publisher will be pleased to make amends at the earliest possible opportunity.

University of Cambridge International Examinations is part of the Cambridge Assessment Group. Cambridge Assessment is the brand name of University of Cambridge Local Examinations Syndicate (UCLES), which is itself a department of the University of Cambridge.

© UCLES 2013

www.theallpapers.com