UNIVERSITY OF CAMBRIDGE INTERNATIONAL EXAMINATIONS
International General Certificate of Secondary Education

CANDIDATE NAME	

CENTRE NUMBER						CANDIDATE NUMBER				

1814956085

MATHEMATICS **0581/12**

Paper 1 (Core) **October/November 2013**

1 hour

Candidates answer on the Question Paper.

Additional Materials: Electronic calculator Geometrical instruments
Tracing paper (optional)

READ THESE INSTRUCTIONS FIRST

Write your Centre number, candidate number and name on all the work you hand in.
Write in dark blue or black pen.
You may use a pencil for any diagrams or graphs.
Do not use staples, paper clips, highlighters, glue or correction fluid.
DO **NOT** WRITE IN ANY BARCODES.

Answer **all** questions.
If working is needed for any question it must be shown below that question.
Electronic calculators should be used.
If the degree of accuracy is not specified in the question, and if the answer is not exact, give the answer to three significant figures. Give answers in degrees to one decimal place.
For π, use either your calculator value or 3.142.

At the end of the examination, fasten all your work securely together.
The number of marks is given in brackets [ ] at the end of each question or part question.
The total of the marks for this paper is 56.

This document consists of **11** printed pages and **1** blank page.

© UCLES 2013

www.theallpapers.com

For Examiner's Use

1 Put one pair of brackets into this equation to make it correct.

$$3 + 5 \times 4 - 2 = 13$$

[1]

---

2 $\mathbf{p} = \begin{pmatrix} 3 \\ -2 \end{pmatrix}$ $\mathbf{q} = \begin{pmatrix} -1 \\ 4 \end{pmatrix}$

Work out $\mathbf{p} + \mathbf{q}$.

Answer $\begin{pmatrix} \quad \\ \quad \end{pmatrix}$ [1]

---

3 Zingon make light bulbs.

The probability that a Zingon light bulb is faulty is $\frac{1}{20}$.

Gina tests 240 of these light bulbs.

How many of them would she expect to be faulty?

Answer ..... [1]

---

4 The pictogram shows information about the numbers of different drinks sold in a café in one hour.

Coffee	
Tea	
Hot chocolate	
Juice	

Key: represents 4 cups

(a) In this hour, 14 cups of hot chocolate were sold.
Complete the pictogram using this information. [1]

(b) How many more cups of coffee than cups of tea were sold?

Answer(b) ..... [1]

---

www.theallpapers.com

For Examiner's Use

5 Write the following in order of size, smallest first.

$$19\% \qquad \frac{1}{5} \qquad \sqrt{0.038} \qquad \sin 11.4° \qquad 0.719^5$$

Answer ..... < ..... < ..... < ..... < ..... [2]

---

6 Use a calculator to work out the following.

(a) $3(-4 \times 6^2 - 5)$

Answer(a) ..... [1]

(b) $\sqrt{3} \times \tan 30° + \sqrt{2} \times \sin 45°$

Answer(b) ..... [1]

---

7 Find the circumference of a circle of radius 2.5 cm.

Answer ..... cm [2]

---

8 Bruce plays a game of golf.
His scores for each of the 18 holes are shown below.

2	3	4	5	4	6	2	3	4
4	5	3	4	3	5	4	4	4

The information is to be shown in a pie chart.

Calculate the sector angle for the score of 4.

Answer ..... [2]

---

www.theallpapers.com

For Examiner's Use

9

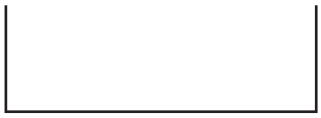

(a) Add **one** line to the diagram so that it has two lines of symmetry.

[1]

(b)

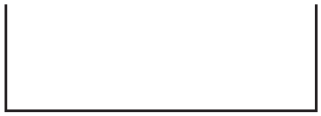

Add **two** lines to the diagram so that it has rotational symmetry of order 2.

[1]

10

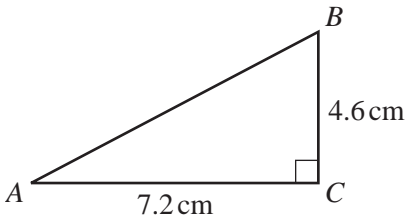

NOT TO SCALE

Calculate *AB*.

Answer ..... cm [2]

---

www.theallpapers.com

For Examiner's Use

11 The table shows how the dollar to euro conversion rate changed during one day.

Time	1000	1100	1200	1300	1400	1500	1600
$1	€1.3311	€1.3362	€1.3207	€1.3199	€1.3200	€1.3352	€1.3401

Khalil changed $500 into euros (€).

How many more euros did Khalil receive if he changed his money at the highest rate compared to the lowest rate?

Answer €..... [3]

---

12 Pam wins the student of the year award in New Zealand.
She sends three photographs of the award ceremony by post to her relatives.

- one of size 13 cm by 23 cm to her uncle in Australia
- one of size 15 cm by 23 cm to her sister in China
- one of size 23 cm by 35 cm to her mother in the UK

Maximum lengths	Australia	Rest of the world
13 cm by 23.5 cm	$1.90	$2.50
15.5 cm by 23.5 cm	$2.40	$2.90
23 cm by 32.5 cm	$2.80	$3.40
26 cm by 38.5 cm	$3.60	$5.20

The cost of postage is shown in the table above.
Use this information to calculate the total cost.

Answer $ ..... [3]

---

www.theallpapers.com

For Examiner's Use

13 **(a)** Complete the following statement.

The two common factors of 15 and 20 are 1 and ..... . [1]

(b) Write down the next square number that is greater than 169.

Answer(b) ..... [1]

(c) Write down a prime number between 90 and 100.

Answer(c) ..... [1]

---

14 The straight line, L, has the equation $y = 5 - 2x$.

Write down

(a) the co-ordinates of the point where the line crosses the y-axis,

Answer(a) (..... , ...) [1]

(b) the gradient of the line,

Answer(b) ..... [1]

(c) the equation of a line parallel to L.
Give your answer in the form $y = mx + c$.

Answer(c) $y =$ ..... [1]

---

www.theallpapers.com

For Examiner's Use

15 $c = 10d + 3$

(a) Find the value of c when $d = 2.3$.

Answer(a) $c =$ ..... [1]

(b) Make d the subject of the formula.

Answer(b) $d =$ ..... [2]

16

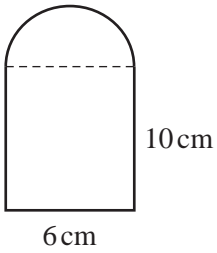

NOT TO SCALE

This shape is made from a rectangle and a semicircle.
The rectangle measures 10 cm by 6 cm.

Work out the area of the shape.

Answer ..... cm^2 [3]

---

www.theallpapers.com

For Examiner's Use

17 Solve the simultaneous equations.

$$2x + 5y = 26$$
$$4x + 3y = 24$$

Answer $x =$ .....

$y =$ ..... [3]

---

18 Simplify the following.

(a) $x^5 \times x^2$

Answer(a) ..... [1]

(b) $20y^4 \div 4y^{-2}$

Answer(b) ..... [2]

© UCLES 2013

www.theallpapers.com

For Examiner's Use

19 Mario says that 5 gallons = 22.5 litres.

(a)

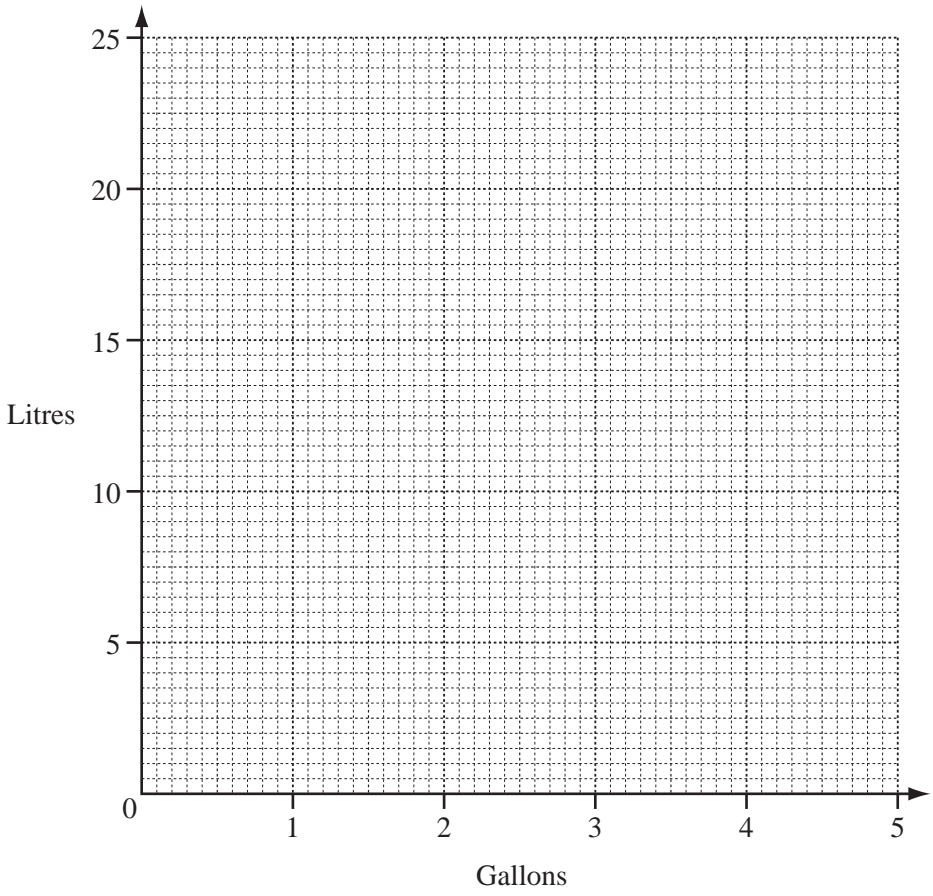

On the grid, draw a straight line to show the conversion rate that Mario uses.

[2]

(b) Use your graph to find

(i) the number of litres equivalent to 4 gallons,

Answer(b)(i) ..... litres [1]

(ii) the number of gallons equivalent to 15 litres.

Answer(b)(ii) ..... gallons [1]

www.theallpapers.com

20

For Examiner's Use

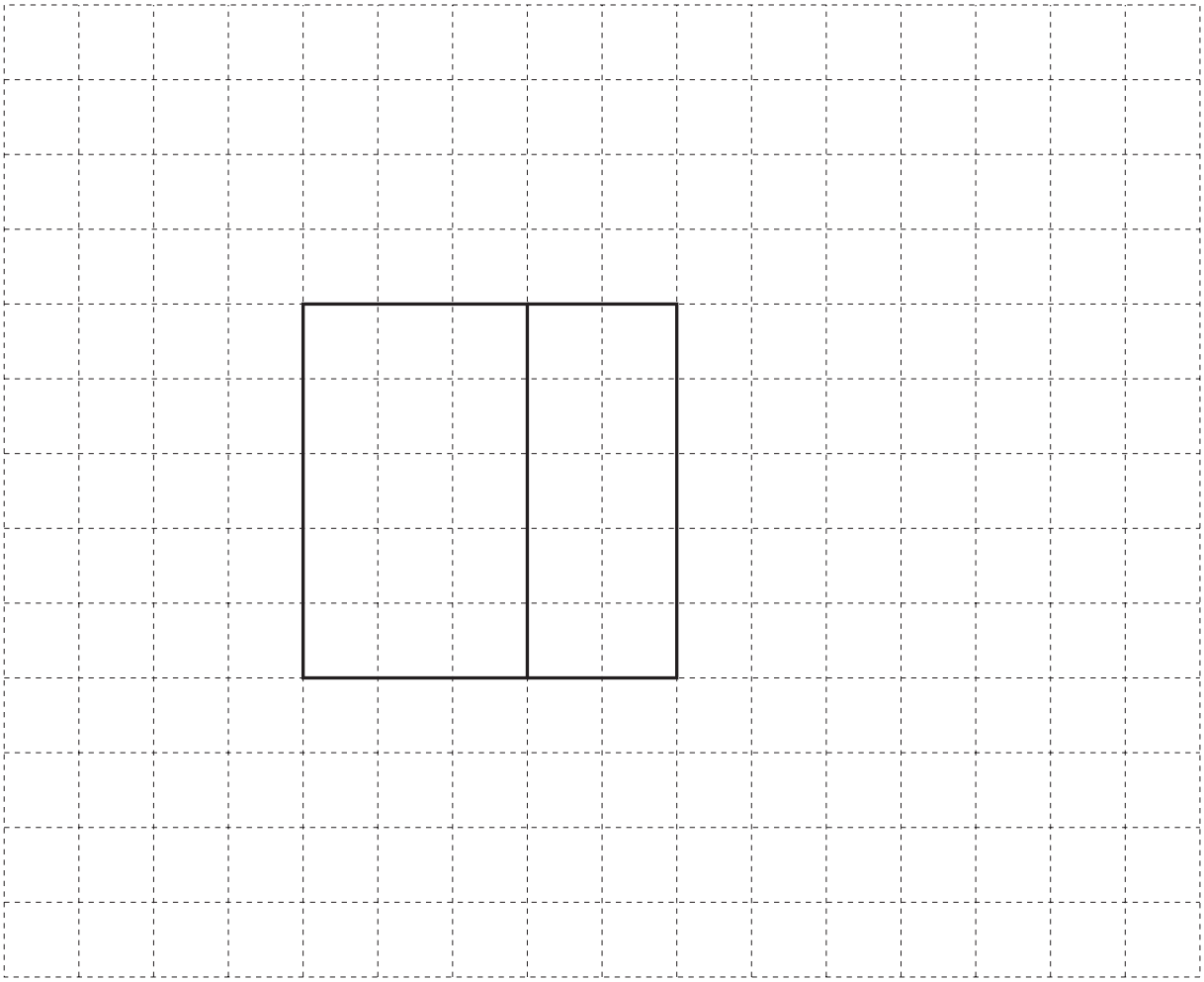

The diagram shows part of the net of a cuboid.
It is drawn full size.

(a) Complete the net of the cuboid. [2]

(b) Work out the volume of the cuboid.
Write down the units of your answer.

Answer(b) .... [3]

www.theallpapers.com

For Examiner's Use

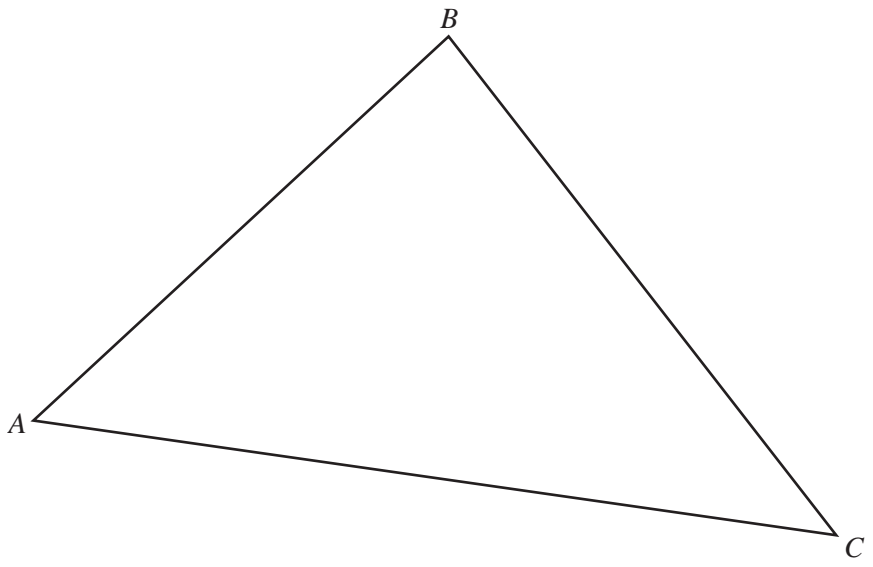

21 Use a straight edge and compasses only for the constructions in parts (a) and (b). Leave in all your construction arcs.

(a) Construct the bisector of angle *ABC*. [2]

(b) Construct the perpendicular bisector of *AB*. [2]

(c) Shade the region inside triangle *ABC* containing points that are

- less than 7 cm from *C*

and

- closer to *A* than to *B*. [2]

www.theallpapers.com

BLANK PAGE

Permission to reproduce items where third-party owned material protected by copyright is included has been sought and cleared where possible. Every reasonable effort has been made by the publisher (UCLES) to trace copyright holders, but if any items requiring clearance have unwittingly been included the publisher will be pleased to make amends at the earliest possible opportunity.

University of Cambridge International Examinations is part of the Cambridge Assessment Group. Cambridge Assessment is the brand name of University of Cambridge Local Examinations Syndicate (UCLES), which is itself a department of the University of Cambridge.

© UCLES 2013

www.theallpapers.com