CAMBRIDGE INTERNATIONAL EXAMINATIONS
International General Certificate of Secondary Education

CHEMISTRY **0620/01**

Paper 1 Multiple Choice

October/November 2003

45 minutes

Additional Materials: Multiple Choice Answer Sheet
Soft clean eraser
Soft pencil (type B or HB is recommended)

READ THESE INSTRUCTIONS FIRST

Write in soft pencil.
Do not use staples, paper clips, highlighters, glue or correction fluid.
Write your name, Centre number and candidate number on the answer sheet in the spaces provided unless this has been done for you.

There are forty questions on this paper. Answer **all** questions.
For each question there are four possible answers **A**, **B**, **C**, and **D**. Choose the **one** you consider correct and record your choice in **soft pencil** on the separate answer sheet.
Read the instructions on the Answer Sheet very carefully.

Each correct answer will score one mark. A mark will not be deducted for a wrong answer.
Any rough working should be done in this booklet.
A copy of the Periodic Table is printed on page 20.

This document consists of **19** printed pages and **1** blank page.

SPA (NH/PW) S42589/3
© UCLES 2003
UNIVERSITY of CAMBRIDGE
Local Examinations Syndicate
[Turn over
www.theallpapers.com

1

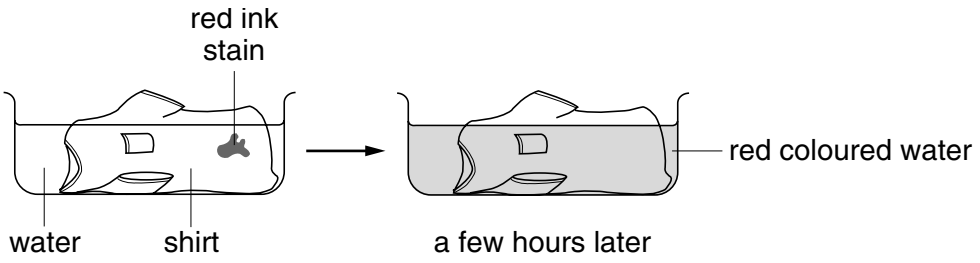

A shirt is stained with red ink from a pen.

The shirt is left to soak in a bowl of water.

Which process causes the red colour to spread?

A diffusion

B evaporation

C melting

D neutralisation

2

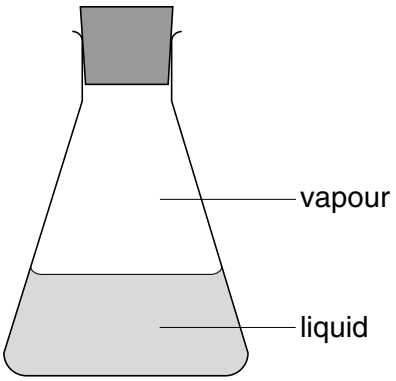

A sealed conical flask contains a liquid and its vapour, as shown.

What happens when a molecule in the vapour enters the liquid?

	the molecule stops moving	the molecule becomes smaller
A	✓	✓
B	✓	✗
C	✗	✓
D	✗	✗

www.theallpapers.com

3 Which mixture can be separated by adding water, stirring and filtering?

A barium chloride and sodium chloride

B calcium carbonate and sodium chloride

C copper and magnesium

D ethane and ethene

4

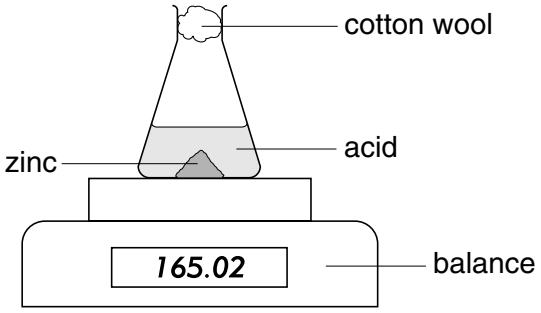

A student investigates the speed of the reaction between a lump of zinc and an acid at room temperature.

Which other item of apparatus does the student need for this experiment?

A Bunsen burner

B measuring cylinder

C stop clock

D thermometer

5 The table shows the electronic structures of four elements.

Which element is a noble gas?

element	number of electrons	
	shell 1	shell 2
A	1	0
B	2	0
C	2	2
D	2	6

www.theallpapers.com

6

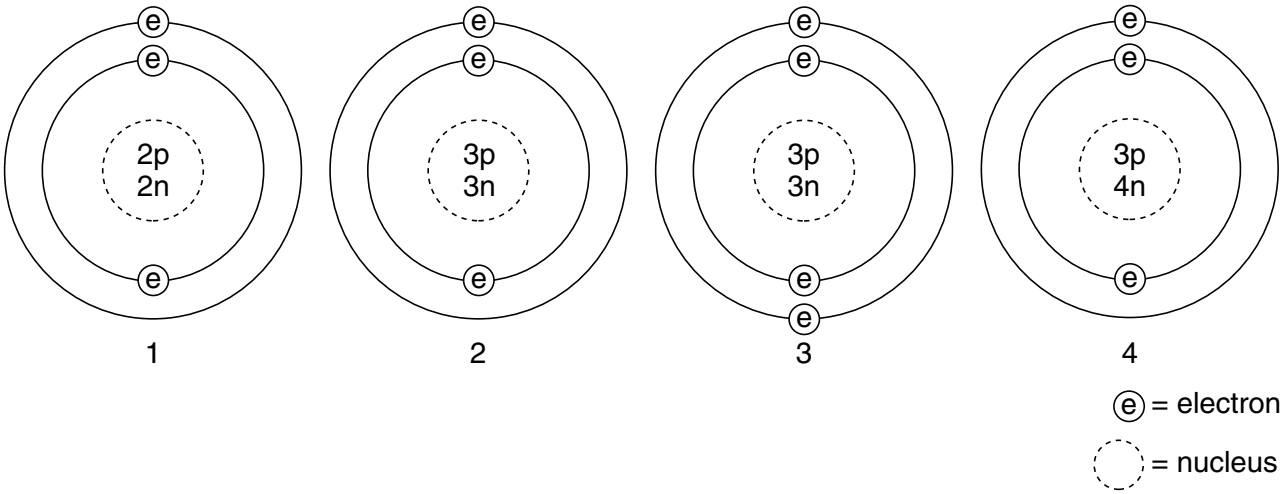

The diagrams show four particles.

Which two diagrams show **atoms** that are isotopes of each other?

A 1 and 2

B 1 and 3

C 2 and 3

D 2 and 4

7 Which of the following can be used as a lubricant?

	graphite	a liquid fraction from petroleum
A	✓	✓
B	✓	✗
C	✗	✓
D	✗	✗

www.theallpapers.com

8 Which element is a solid non-metal?

element	melting point / °C	boiling point / °C	electrical conductance
A	–210	–183	no
B	–7	58	no
C	119	445	no
D	1539	2887	yes

9 The diagrams show the bonding in three covalent molecules.

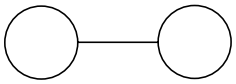
1

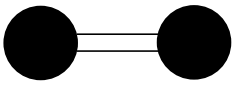
2

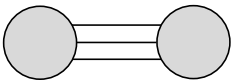
3

Which of these molecules combine to form ammonia?

A 1 and 2

B 1 and 3

C 2 and 3

D 1, 2 and 3

10 Two gases react as shown.

$$\underset{\text{reactants}}{X_2 + Y_2} \rightarrow \underset{\text{product}}{2XY}$$

When measured at the same temperature and pressure, what is the value of

$$\frac{\text{volume of product}}{\text{volume of reactants}} \ ?$$

A $\frac{1}{2}$

B 1

C 2

D 4

www.theallpapers.com

11 Carbon and chlorine form a chloride.

What is the formula of this chloride?

A CCl_2

B CCl_4

C $CaCl_2$

D $CaCl_4$

12

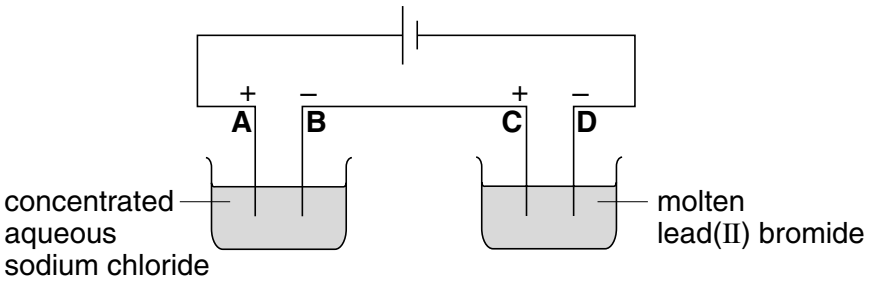

The following electrolysis circuit is set up, using inert electrodes.

At which electrode is a metal deposited?

13

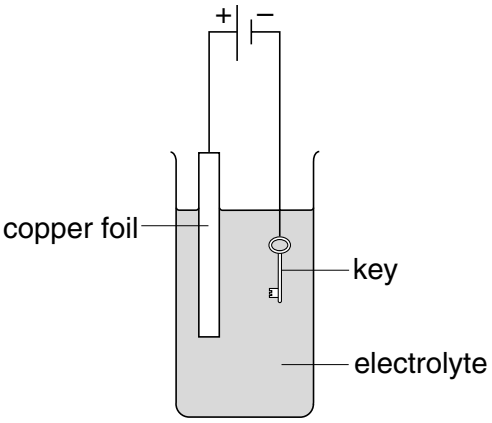

The diagram shows a method used to electroplate a key with copper.

Which aqueous solution is most suitable for the electrolyte?

A copper(II) sulphate

B ethanol

C sodium hydroxide

D sulphuric acid

www.theallpapers.com

14

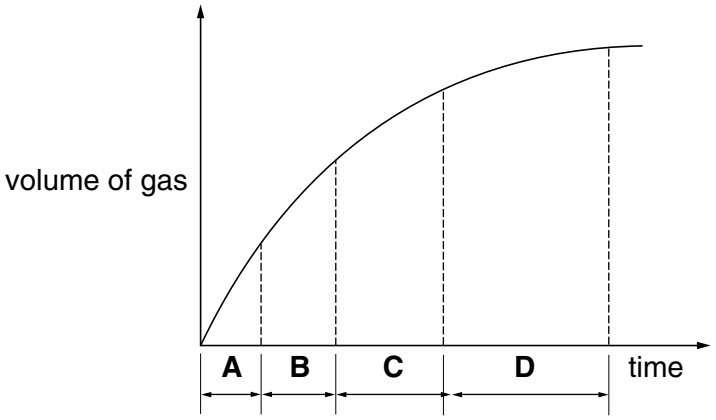

The graph shows how the total volume of a gas given off from a reaction changes with time.

In which time interval is **least** gas given off?

15 Potassium nitrate is a salt and dissolves in water in an endothermic process.

What happens to the temperature and pH of the water as the salt dissolves?

	temperature increases	pH falls
A	✓	✓
B	✓	✗
C	✗	✓
D	✗	✗

www.theallpapers.com

16

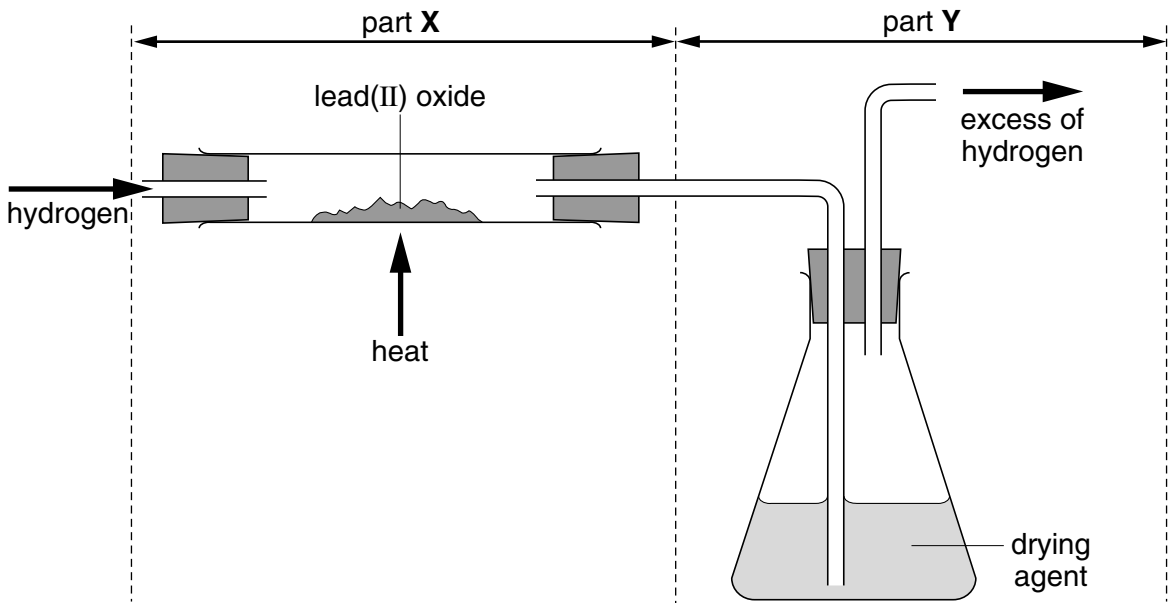

Lead(II) oxide is reduced in the apparatus shown.

How do the masses of parts **X** and **Y** of the apparatus change?

	X	Y
A	decreases	decreases
B	decreases	increases
C	increases	decreases
D	increases	increases

17 The equation shows what happens when hydrated copper(II) sulphate is heated.

$$CuSO_4.5H_2O(s) \rightleftharpoons CuSO_4(s) + 5H_2O(g)$$

What can be deduced from the equation?

A The hydrated copper(II) sulphate is oxidised.

B The hydrated copper(II) sulphate is reduced.

C The reaction is reversible.

D There is no colour change.

www.theallpapers.com

18

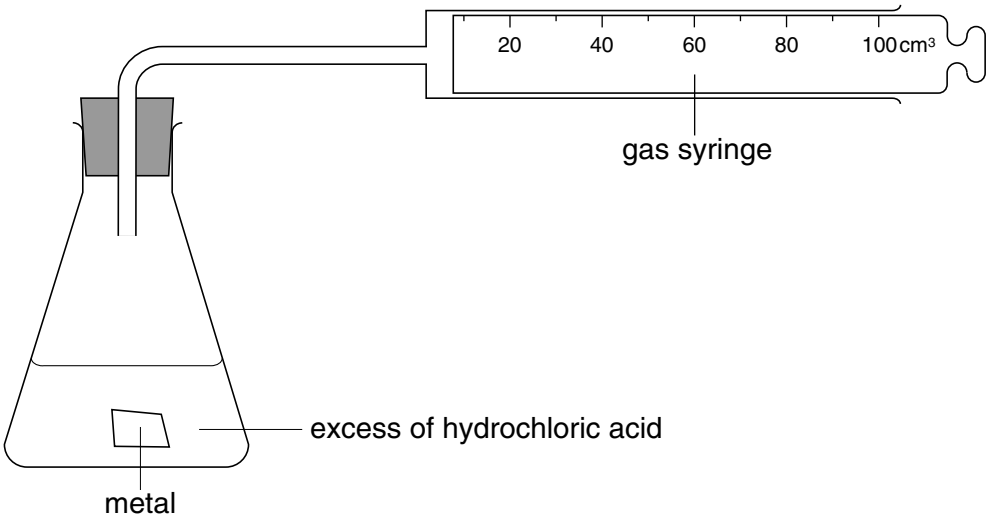

The diagram shows an experiment.

Which metal would fill the syringe with 100 cm^3 of gas in the shortest time?

A 5 g of copper

B 5 g of iron

C 5 g of magnesium

D 5 g of zinc

19 Which two processes are involved in the preparation of magnesium sulphate crystals from dilute sulphuric acid and an excess of magnesium oxide?

A decomposition and filtration

B decomposition and oxidation

C neutralisation and filtration

D neutralisation and oxidation

www.theallpapers.com

20

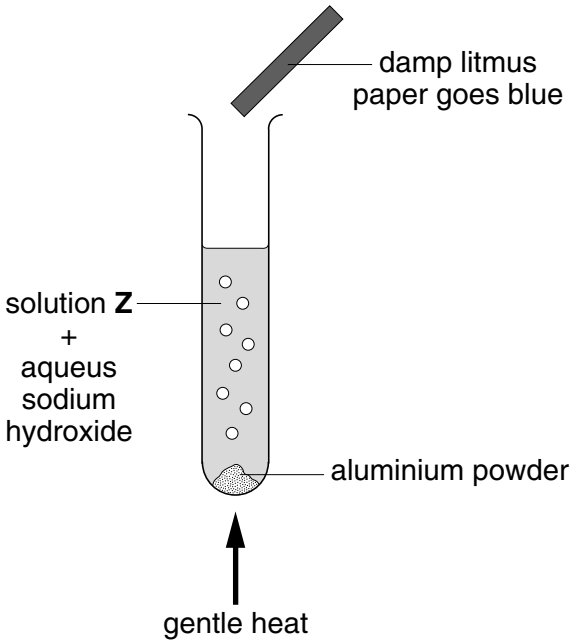

The diagram shows the result of testing an aqueous solution **Z**.

Which ion is present in solution **Z**?

A carbonate

B chloride

C nitrate

D sulphate

21

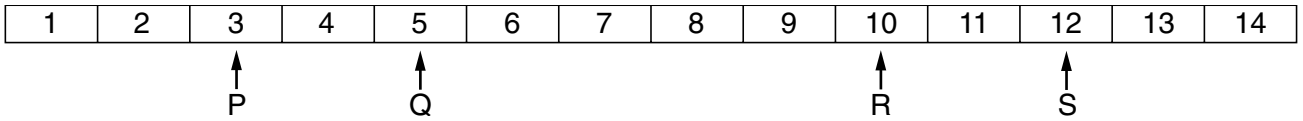

The pH values of four solutions are shown.

Mixing combinations of these solutions can give a solution of pH 6.

Which combination of solutions could **not** do this?

A P and R

B P and S

C Q and R

D R and S

www.theallpapers.com

22

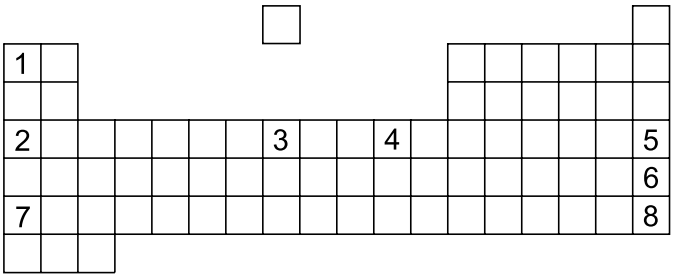

Eight elements are numbered in the diagram of a Periodic Table.

Which numbers represent two relatively soft metals in the same group?

A 1 and 2

B 3 and 4

C 5 and 6

D 7 and 8

23 Vanadium is a transition metal.

What are its likely properties?

	density	appearance of compounds
A	0.61 g / cm^3	coloured
B	0.61 g / cm^3	white
C	6.1 g / cm^3	coloured
D	6.1 g / cm^3	white

24 The table gives information about four elements.

Which element could be in Group I in the Periodic Table?

element	metallic or non-metallic	reaction with water
A	metal	reacts
B	metal	no reaction
C	non-metal	reacts
D	non-metal	no reaction

www.theallpapers.com

25 Element **X**

- forms an alloy.
- has a basic oxide.
- is below hydrogen in the reactivity series.

What could **X** and the alloy be?

	X	alloy
A	carbon	steel
B	copper	brass
C	iron	steel
D	sulphur	brass

26

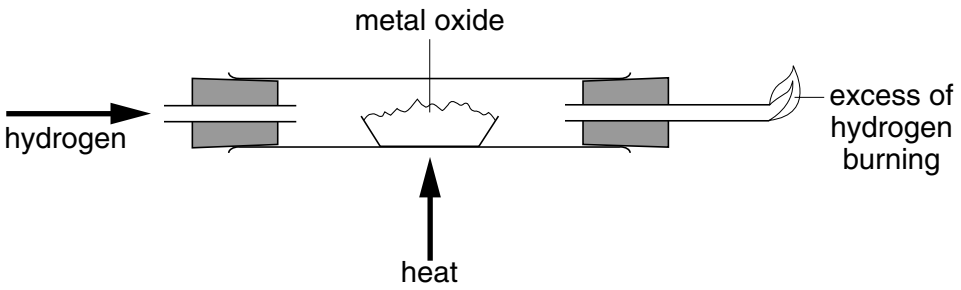

The diagram shows a method for changing a metal oxide into a metal.

Which oxide can be changed into a metal by using this method?

A calcium oxide

B copper(II) oxide

C magnesium oxide

D potassium oxide

27 The table shows properties of four elements.

Which element is used to make aircraft bodies?

element	density g/cm^3	brittle or malleable
A	2.1	brittle
B	2.7	malleable
C	4.9	brittle
D	7.9	malleable

www.theallpapers.com

28 Three metals **X**, **Y**, and **Z** are correctly placed in the reactivity series as shown.

most reactive	potassium
	X
	sodium
	zinc
	Y
	iron
	copper
least reactive	**Z**

How are **X**, **Y** and **Z** obtained from their ores?

	electrolysis	reduction with carbon	found uncombined
A	X	Y	Z
B	X	Z	Y
C	Y	X	Z
D	Z	X	Y

29

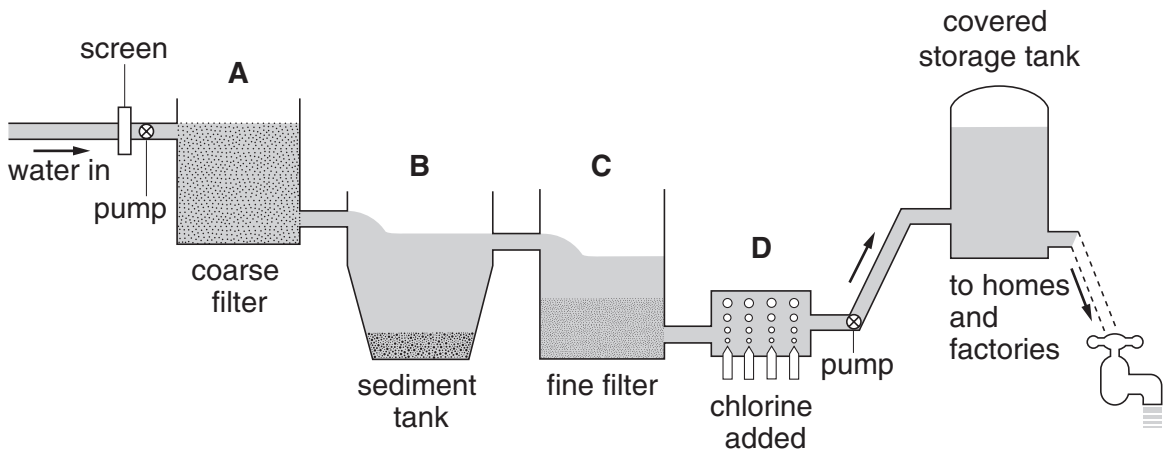

The diagram shows how water is purified.

At which stage are bacteria in the water killed?

30 Which two fuels each produce both carbon dioxide and water when separately burned in air?

A charcoal and hydrogen

B charcoal and petrol

C natural gas and hydrogen

D natural gas and petrol

www.theallpapers.com

31 Which compound in polluted air can damage stonework and kill trees?

A carbon dioxide

B carbon monoxide

C lead compounds

D sulphur dioxide

32

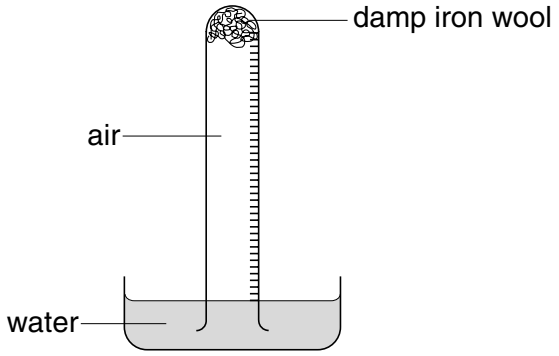

The apparatus shown is set up and left for a week.

Where would the water level be at the end of the week?

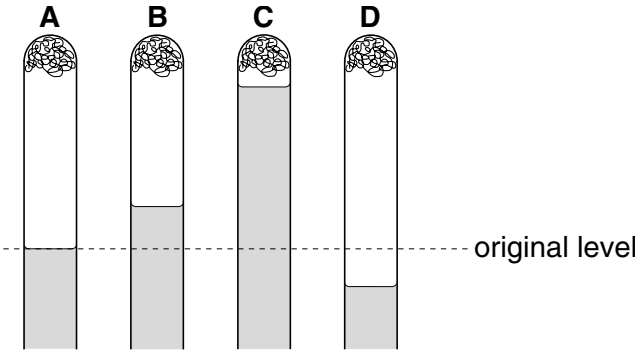

33 An NPK fertiliser contains three elements required for plant growth.

Which two compounds, when mixed, provide the three elements?

A ammonium phosphate + potassium nitrate

B ammonium sulphate + potassium nitrate

C ammonium sulphate + sodium nitrate

D sodium phosphate + potassium chloride

www.theallpapers.com

34 Two processes are listed.

1 treating acidic soil with slaked lime

2 using limestone to extract iron

In which of these processes is carbon dioxide produced?

	1	2
A	✓	✓
B	✓	✗
C	✗	✓
D	✗	✗

35 Organic compounds may have names ending in –ane, -ene, -ol or –oic acid.

How many of these endings indicate the compounds contain double bonds in their molecules?

A 1 **B** 2 **C** 3 **D** 4

36

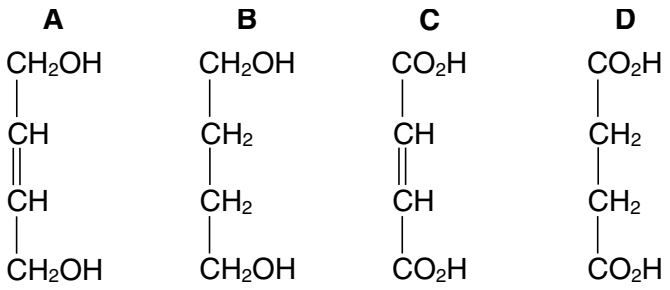

Which compound is unsaturated and forms a neutral solution in water?

37 Which fraction produced by the distillation of petroleum is used as aircraft fuel?

A bitumen

B diesel

C paraffin

D petrol

www.theallpapers.com

38

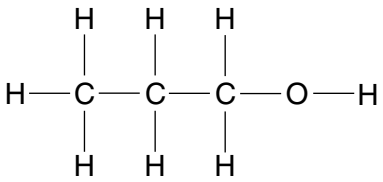

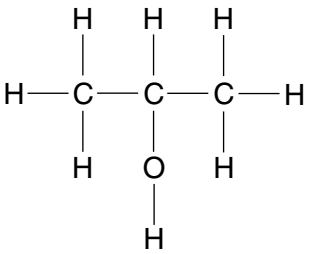

The diagram shows the structures of two compounds.

The two compounds have similar chemical properties.

Why is this?

Their molecules have the same

A functional group.

B number of carbon atoms.

C number of oxygen atoms.

D relative molecular mass.

www.theallpapers.com

39

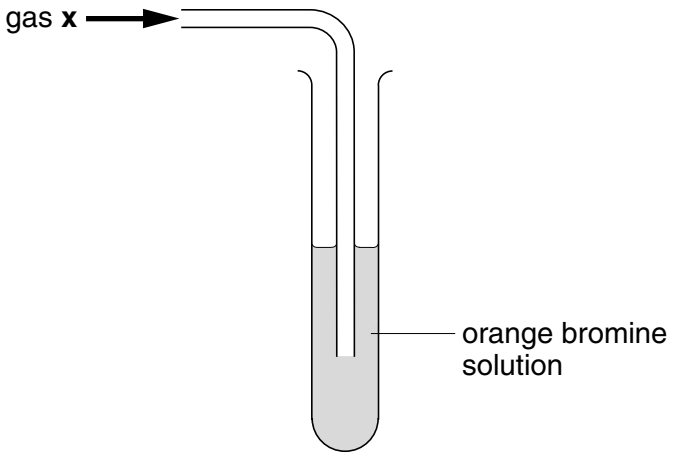

The apparatus shows an experiment used to test gas **X**.

The bromine solution quickly becomes colourless.

What is the structure of gas **X**?

A

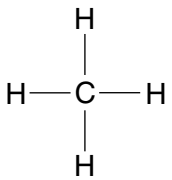

B

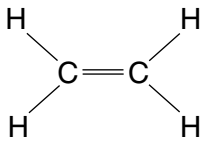

C

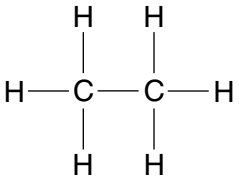

D

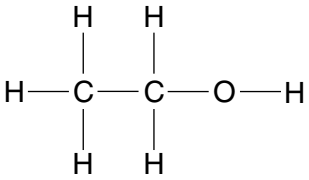

www.theallpapers.com

40

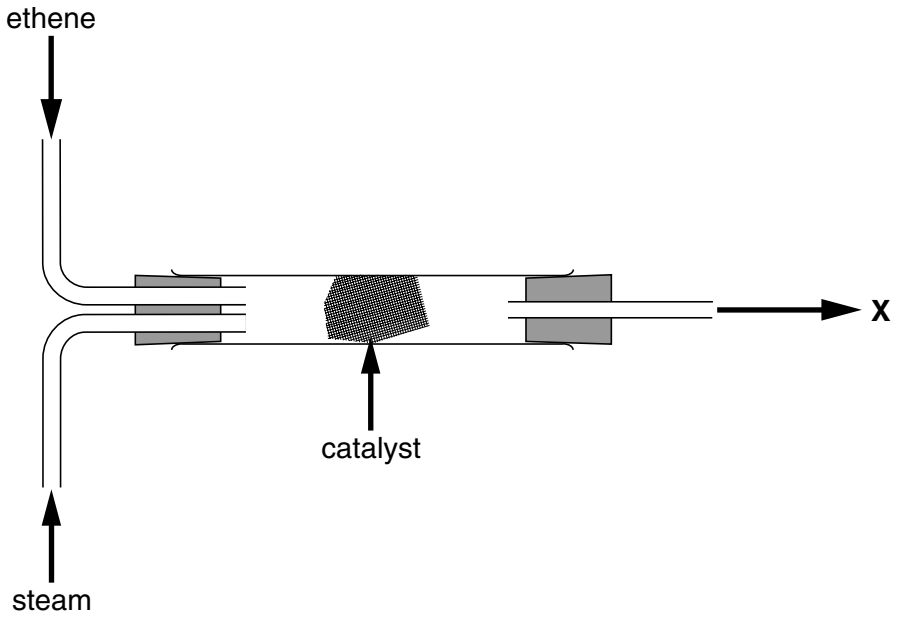

The diagram shows the manufacture of an important organic chemical **X**.

What is **X**?

A ethane

B ethanol

C methane

D methanol

www.theallpapers.com

BLANK PAGE

www.theallpapers.com

DATA SHEET
The Periodic Table of the Elements

Group I	Group II											Group III	Group IV	Group V	Group VI	Group VII	Group 0
							1 **H** Hydrogen 1										4 **He** Helium 2
7 **Li** Lithium 3	9 **Be** Beryllium 4											11 **B** Boron 5	12 **C** Carbon 6	14 **N** Nitrogen 7	16 **O** Oxygen 8	19 **F** Fluorine 9	20 **Ne** Neon 10
23 **Na** Sodium 11	24 **Mg** Magnesium 12											27 **Al** Aluminium 13	28 **Si** Silicon 14	31 **P** Phosphorus 15	32 **S** Sulphur 16	35.5 **Cl** Chlorine 17	40 **Ar** Argon 18
39 **K** Potassium 19	40 **Ca** Calcium 20	45 **Sc** Scandium 21	48 **Ti** Titanium 22	51 **V** Vanadium 23	52 **Cr** Chromium 24	55 **Mn** Manganese 25	56 **Fe** Iron 26	59 **Co** Cobalt 27	59 **Ni** Nickel 28	64 **Cu** Copper 29	65 **Zn** Zinc 30	70 **Ga** Gallium 31	73 **Ge** Germanium 32	75 **As** Arsenic 33	79 **Se** Selenium 34	80 **Br** Bromine 35	84 **Kr** Krypton 36
85 **Rb** Rubidium 37	88 **Sr** Strontium 38	89 **Y** Yttrium 39	91 **Zr** Zirconium 40	93 **Nb** Niobium 41	96 **Mo** Molybdenum 42	**Tc** Technetium 43	101 **Ru** Ruthenium 44	103 **Rh** Rhodium 45	106 **Pd** Palladium 46	108 **Ag** Silver 47	112 **Cd** Cadmium 48	115 **In** Indium 49	119 **Sn** Tin 50	122 **Sb** Antimony 51	128 **Te** Tellurium 52	127 **I** Iodine 53	131 **Xe** Xenon 54
133 **Cs** Caesium 55	137 **Ba** Barium 56	139 **La** Lanthanum 57 *	178 **Hf** Hafnium 72	181 **Ta** Tantalum 73	184 **W** Tungsten 74	186 **Re** Rhenium 75	190 **Os** Osmium 76	192 **Ir** Iridium 77	195 **Pt** Platinum 78	197 **Au** Gold 79	201 **Hg** Mercury 80	204 **Tl** Thallium 81	207 **Pb** Lead 82	209 **Bi** Bismuth 83	**Po** Polonium 84	**At** Astatine 85	**Rn** Radon 86
Fr Francium 87	226 **Ra** Radium 88	227 **Ac** Actinium 89 †															

140 **Ce** Cerium 58	141 **Pr** Praseodymium 59	144 **Nd** Neodymium 60	**Pm** Promethium 61	150 **Sm** Samarium 62	152 **Eu** Europium 63	157 **Gd** Gadolinium 64	159 **Tb** Terbium 65	162 **Dy** Dysprosium 66	165 **Ho** Holmium 67	167 **Er** Erbium 68	169 **Tm** Thulium 69	173 **Yb** Ytterbium 70	175 **Lu** Lutetium 71
232 **Th** Thorium 90	**Pa** Protactinium 91	238 **U** Uranium 92	**Np** Neptunium 93	**Pu** Plutonium 94	**Am** Americium 95	**Cm** Curium 96	**Bk** Berkelium 97	**Cf** Californium 98	**Es** Einsteinium 99	**Fm** Fermium 100	**Md** Mendelevium 101	**No** Nobelium 102	**Lr** Lawrencium 103

*58-71 Lanthanoid series
†90-103 Actinoid series

Key

a
X
b

a = relative atomic mass
X = atomic symbol
b = proton (atomic) number

The volume of one mole of any gas is 24 dm^3 at room temperature and pressure (r.t.p.).

www.theallpapers.com