UNIVERSITY OF CAMBRIDGE INTERNATIONAL EXAMINATIONS
International General Certificate of Secondary Education

CHEMISTRY **0620/01**

Paper 1 Multiple Choice

May/June 2004

45 minutes

Additional Materials: Multiple Choice Answer Sheet
Soft clean eraser
Soft pencil (type B or HB is recommended)

READ THESE INSTRUCTIONS FIRST

Write in soft pencil.
Do not use staples, paper clips, highlighters, glue or correction fluid.
Write your name, Centre number and candidate number on the answer sheet in the spaces provided unless this has been done for you.

There are **forty** questions on this paper. Answer **all** questions.
For each question there are four possible answers **A**, **B**, **C**, and **D**. Choose the **one** you consider correct and record your choice in **soft pencil** on the separate answer sheet.

Read the instructions on the answer sheet very carefully.

Each correct answer will score one mark. A mark will not be deducted for a wrong answer.
Any rough working should be done in this booklet.
A copy of the Periodic Table is printed on page 16.
You may use a calculator.

This document consists of **16** printed pages.

© UCLES 2004

www.theallpapers.com

1 Some students are asked to describe differences between gases and liquids.

Three of their suggestions are:

1	gas molecules are further apart;
2	gas molecules are smaller;
3	liquid molecules vibrate around fixed positions.

Which suggestions are correct?

A 1 only **B** 2 only **C** 3 only **D** 1, 2 and 3

2

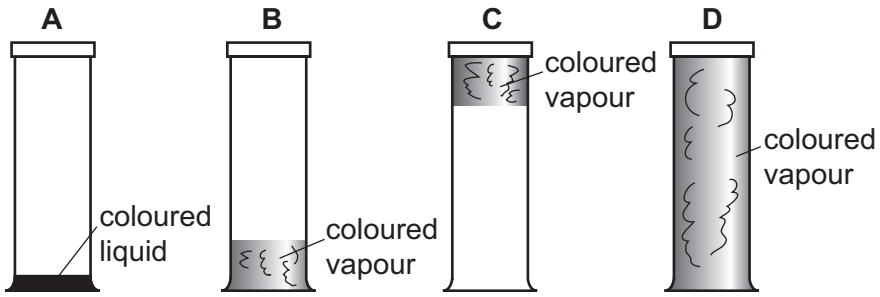

A coloured liquid vaporises easily at room temperature. Some of the liquid is placed at the bottom of a sealed gas jar.

Which diagram shows the appearance of the jar after several hours?

3 Measurements are made on some pure water.

its boiling point, b.p.

its freezing point, f.p.

its pH

Sodium chloride is now dissolved in the water and the measurements repeated.

Which measured values change?

	b.p.	f.p.	pH
A	✓	✓	✓
B	✓	✓	✗
C	✗	✗	✓
D	✗	✗	✗

© UCLES 2004

www.theallpapers.com

4 The diagram shows a chromatogram obtained from three sweets, X, Y and Z.

● yellow ● red	● red ● yellow	● red ● yellow ● red
sweet X	sweet Y	sweet Z

How many different red dyes are present in the sweets?

A 1 **B** 2 **C** 3 **D** 4

5 Which properties does a Group VI element have?

	forms covalent bonds	forms ionic bonds	conducts electricity when solid
A	✓	✓	✓
B	✗	✓	✓
C	✓	✓	✗
D	✓	✗	✗

www.theallpapers.com

6

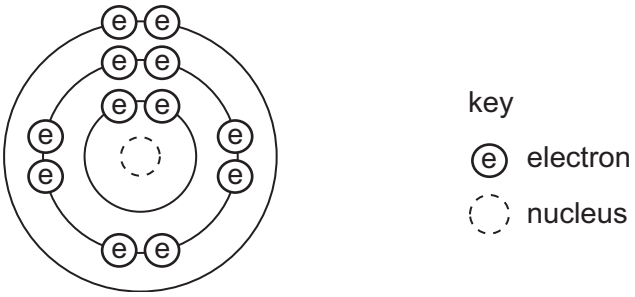

The electronic structure of an element is shown.

Which diagram shows the electronic structure of another element in the same group in the Periodic Table?

A

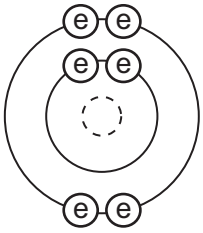

B

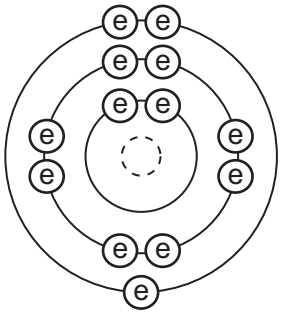

C

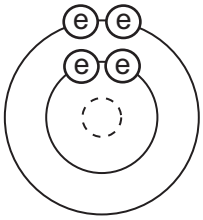

D

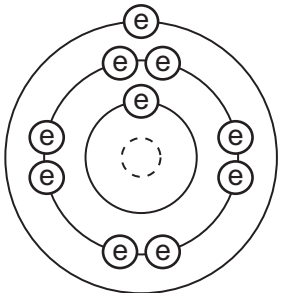

7 In the diagrams, circles of different sizes represent atoms of different elements.

Which diagram can represent hydrogen chloride gas?

A

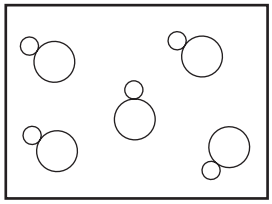

B

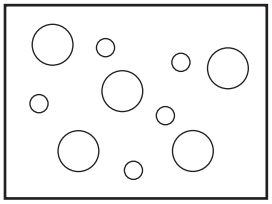

C

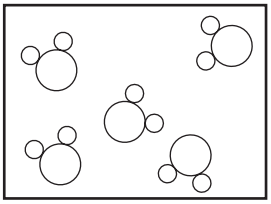

D

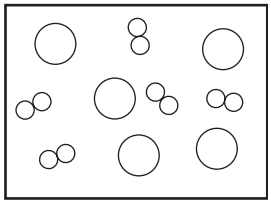

© UCLES 2004

www.theallpapers.com

8 How many electrons are shared between the atoms in a molecule of methane, CH_4, and in a molecule of water, H_2O?

	methane	water
A	4	2
B	4	4
C	8	2
D	8	4

9 The oxide Pb_3O_4 reacts with dilute nitric acid to form lead(II) nitrate, lead(IV) oxide and another product.

What is the equation for this reaction?

A $Pb_3O_4 + 4HNO_3 \rightarrow 2Pb(NO_3)_2 + PbO_2 + 2H_2O$

B $Pb_3O_4 + 2HNO_3 \rightarrow 2PbNO_3 + PbO_4 + H_2$

C $Pb_3O_4 + 4HNO_3 \rightarrow Pb(NO_3)_4 + 2PbO + 2H_2O$

D $2Pb_3O_4 + 2HNO_3 \rightarrow 2Pb_2NO_3 + 2PbO_2 + H_2$

10 The compound ethyl mercaptan, C_2H_5SH, has a very unpleasant smell.

What is its relative molecular mass?

A 34 **B** 50 **C** 61 **D** 62

11 The proton number of helium is 2.

What information does this give about helium?

A Its atom has two electrons.

B Its atom is twice as heavy as a hydrogen atom.

C It is a Group II element.

D Its molecule has two atoms.

www.theallpapers.com

12

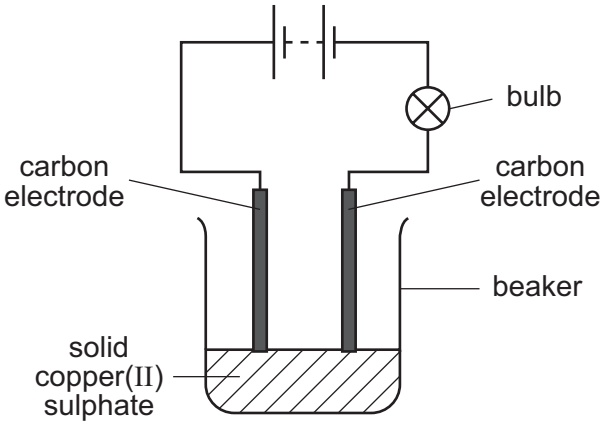

In the circuit shown the bulb does not light.

Which change would cause the bulb to light?

A add more solid copper(II) sulphate to the beaker

B add water to dissolve the copper(II) sulphate

C replace the carbon electrodes with copper electrodes

D reverse the connections to the electrodes

13

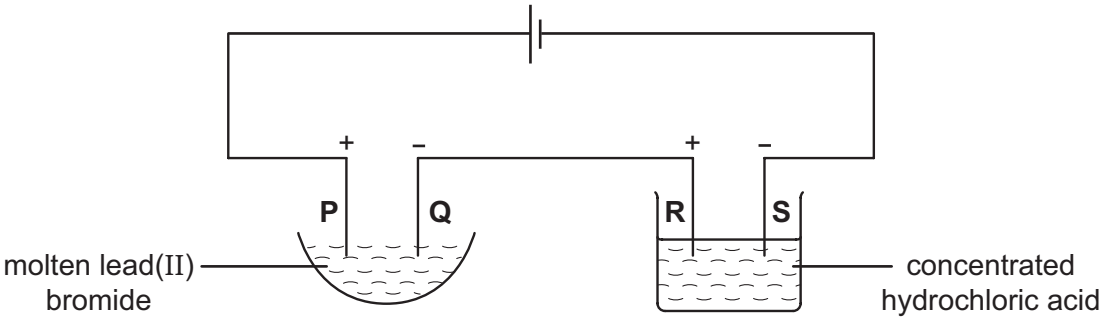

The following electrolysis circuit is set up, using inert electrodes **P, Q, R** and **S**.

At which of the electrodes is a Group VII element produced?

A P only **B** P and R **C** Q only **D** Q and S

14 When it is used as a fuel, hydrogen combines with substance **X**.

What is **X**?

A carbon

B methane

C nitrogen

D oxygen

www.theallpapers.com

15 The table compares the strengths of the bonds for reactions of the type below.

$$X_2 + Y_2 \rightarrow 2XY$$

Which reaction is most exothermic?

	bonds in X_2	bonds in Y_2	bonds in XY
A	strong	strong	strong
B	strong	strong	weak
C	weak	weak	strong
D	weak	weak	weak

16 In an experiment, copper(II) oxide is changed to copper by a gas **X**.

What happens to the copper(II) oxide and what is **X**?

	copper(II) oxide	gas **X**
A	oxidised	carbon dioxide
B	oxidised	carbon monoxide
C	reduced	carbon dioxide
D	reduced	carbon monoxide

17

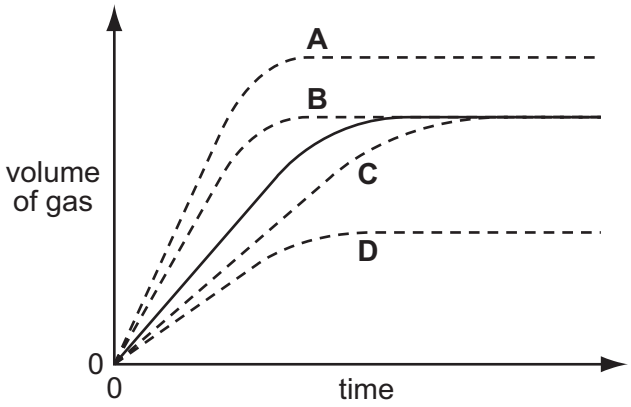

In an experiment, a 2 g lump of zinc and 2 g of powdered zinc are added separately to equal volumes of dilute sulphuric acid.

The solid line on the graph shows the volume of gas given off when the 2 g lump is used.

Which dotted line is obtained when the zinc is powdered?

www.theallpapers.com

18 Which process is endothermic?

A adding water to anhydrous copper(II) sulphate

B burning magnesium to make the oxide

C heating water to make steam

D neutralising acidic industrial waste

19 An aqueous solution contains either aluminium sulphate or zinc sulphate.

Which aqueous reagent can be used to confirm which salt is present?

A ammonia

B barium chloride

C sodium hydroxide

D sulphuric acid

20 Compound **X**

- does not dissolve in water,
- does not react with water,
- is used to control soil acidity.

What is **X**?

A calcium carbonate

B calcium chloride

C calcium hydroxide

D calcium oxide

21

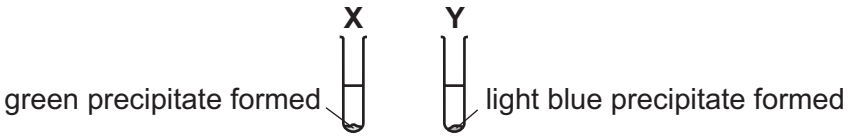

Aqueous sodium hydroxide is added to two different solutions with the results shown.

Which cation is present in **X** and in **Y**?

	X	Y
A	ammonium	iron(II)
B	copper(II)	ammonium
C	iron(II)	copper(II)
D	iron(II)	ammonium

www.theallpapers.com

22

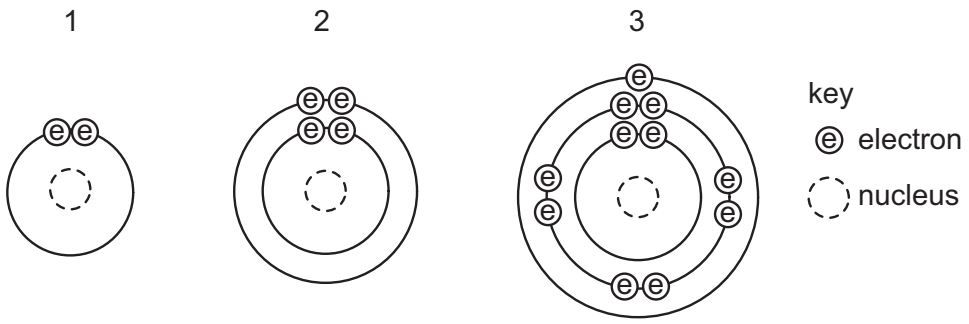

The diagrams show the arrangement of electrons in three different atoms.

Which atoms are metals?

A 1 and 2 only **B** 1 and 3 only **C** 2 and 3 only **D** 1, 2 and 3

23 Which property do all metals have?

A They are hard.

B They conduct electricity.

C They form acidic oxides.

D They react with water.

24

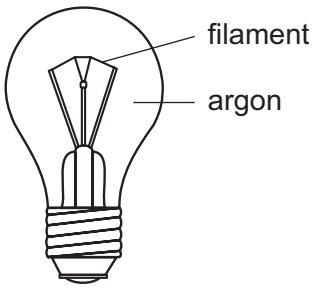

The diagram shows a light bulb.

Why is argon used instead of air in the light bulb?

A Argon is a good conductor of electricity.

B Argon is more reactive than air.

C The filament glows more brightly.

D The filament lasts for a longer time.

www.theallpapers.com

25 Which element is likely to be a transition metal?

	melting point in °C	density in g / cm^3	colour of oxide
A	98	1.0	white
B	328	11.3	yellow
C	651	1.7	white
D	1240	7.4	black

26 Three metals are extracted as shown in the table.

metal	method of extraction
X	electrolyse molten metal oxide
Y	heat metal oxide with carbon
Z	occurs naturally as the metal

What is the order of reactivity of the metals?

	most reactive →		least reactive
A	X	Y	Z
B	X	Z	Y
C	Y	Z	X
D	Z	X	Y

27 Haematite is reduced to iron in the blast furnace.

haematite + carbon monoxide → iron + **X**

What is **X**?

A carbon

B carbon dioxide

C hydrogen

D oxygen

28 Which object is **least** likely to contain aluminium?

A a bicycle frame

B a hammer

C a saucepan

D an aeroplane body

© UCLES 2004

www.theallpapers.com

29

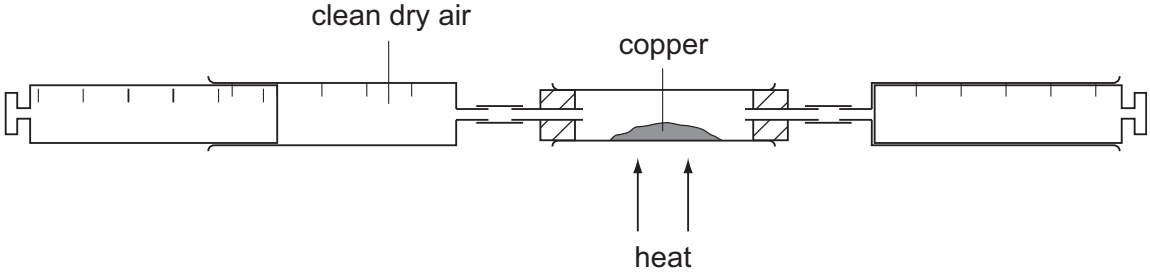

A sample of clean, dry air is passed over hot copper until **all** the oxygen in the air reacts with the copper.

The volume of air decreases by 30 cm^3.

What was the starting volume of the sample of air?

A 60 cm^3 **B** 100 cm^3 **C** 150 cm^3 **D** 300 cm^3

30

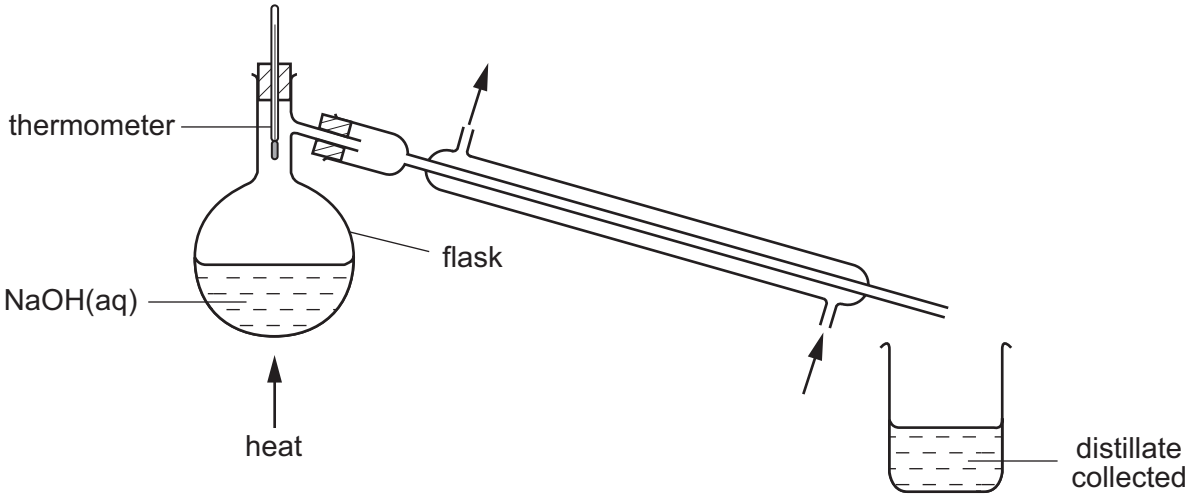

The pH of some aqueous sodium hydroxide is measured. The solution is then distilled as shown.

How do the pH values of the distillate and of the solution left in the flask compare with the original?

	pH of the distillate	pH of the solution left in the flask
A	higher	higher
B	higher	lower
C	lower	higher
D	lower	lower

www.theallpapers.com

31 Which two gases produced from the burning of petrol in motor vehicles contribute to the formation of acid rain?

A carbon dioxide and carbon monoxide

B carbon monoxide and sulphur dioxide

C carbon monoxide and nitrogen dioxide

D nitrogen dioxide and sulphur dioxide

32

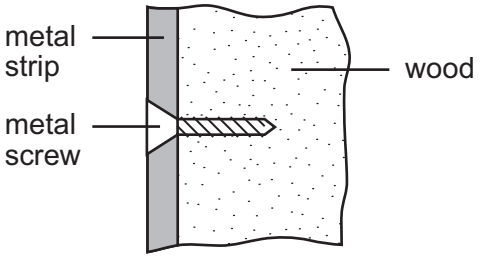

An old railway carriage is being restored. Metal strips are secured on to the outside of the wooden carriage by means of screws. After a few weeks open to the wind and rain, the screws are heavily corroded but the metal strips are not.

Aluminium is more reactive than both steel and copper.

Which two metals would give this result?

	screws	strips
A	aluminium	steel
B	copper	aluminium
C	copper	steel
D	steel	aluminium

33

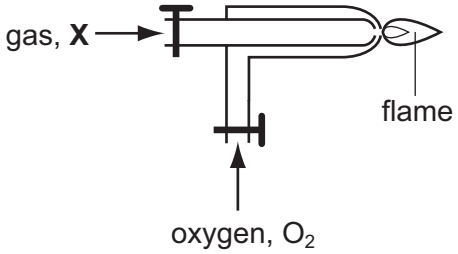

The diagram shows how oxygen is used in welding.

What is gas **X**?

A acetylene

B argon

C neon

D nitrogen

www.theallpapers.com

34

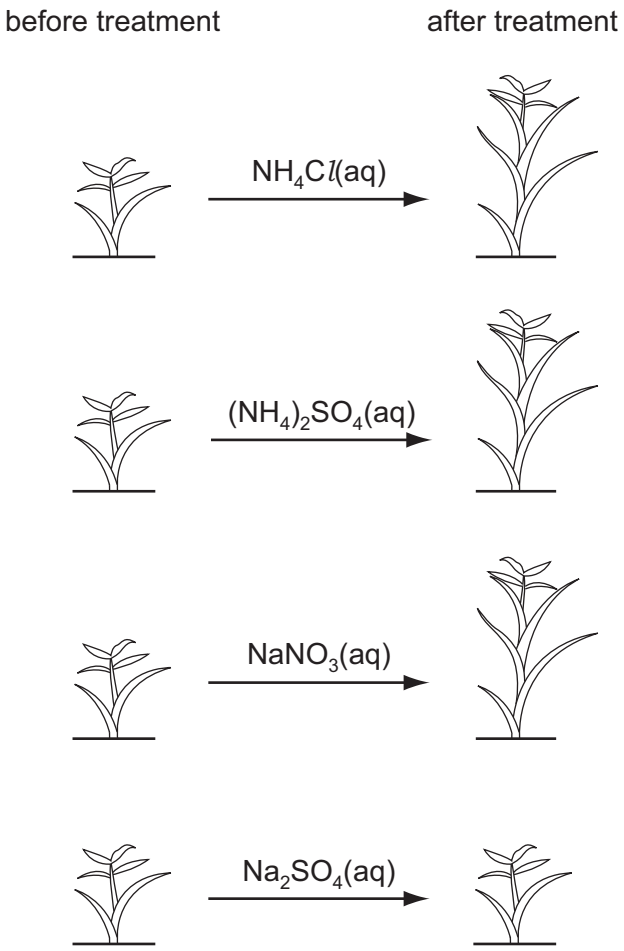

The diagrams show the growth of four plants.

Which element is acting as a fertiliser?

A C*l* **B** N **C** Na **D** S

www.theallpapers.com

35 Gas is released in all of the examples below.

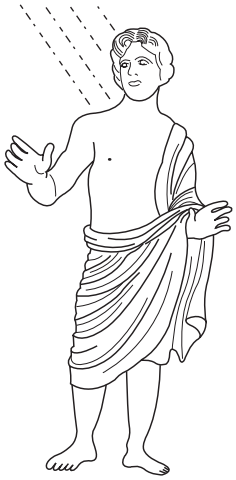

acid rain on a limestone statue

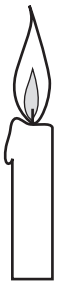

a candle burning

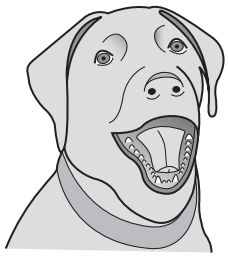

a dog panting

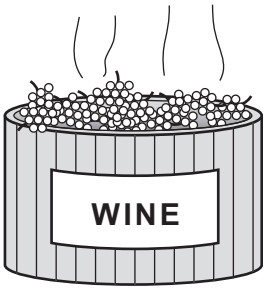

fermenting grapes

Which gas do they **all** produce?

A carbon dioxide

B hydrogen

C methane

D oxygen

36 What is formed when calcium carbonate is heated?

A calcium and carbon

B calcium and carbon dioxide

C calcium oxide and carbon

D calcium oxide and carbon dioxide

37 Which compound contains three elements?

A ethanol

B ethene

C methane

D poly(ethene)

www.theallpapers.com

38 Four fractions obtained from crude oil (petroleum) are listed below.

Which fraction is paired with a correct use?

	fraction	use
A	bitumen	making waxes
B	diesel	fuel for aircraft
C	lubricating	making roads
D	paraffin	fuel for oil stoves

39

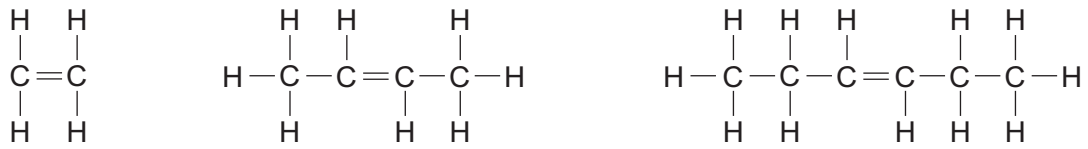

The structures of three compounds are shown.

Why do these substances all belong to the same homologous series?

A They all contain an even number of carbon atoms.

B They all contain the same functional group.

C They are all hydrocarbons.

D They are all saturated.

40 The table shows some suggested reactions involving ethanol.

Which suggestions about the reactants and products are correct?

reaction	reactants	products
A	ethanol and oxygen	carbon dioxide and water
B	ethene and steam	ethanol and hydrogen
C	glucose and oxygen	ethanol and carbon dioxide
D	glucose and water	ethanol and oxygen

www.theallpapers.com

DATA SHEET
The Periodic Table of the Elements

Group I	Group II											Group III	Group IV	Group V	Group VI	Group VII	Group 0
							1 **H** Hydrogen 1										4 **He** Helium 2
7 **Li** Lithium 3	9 **Be** Beryllium 4											11 **B** Boron 5	12 **C** Carbon 6	14 **N** Nitrogen 7	16 **O** Oxygen 8	19 **F** Fluorine 9	20 **Ne** Neon 10
23 **Na** Sodium 11	24 **Mg** Magnesium 12											27 **Al** Aluminium 13	28 **Si** Silicon 14	31 **P** Phosphorus 15	32 **S** Sulphur 16	35.5 **Cl** Chlorine 17	40 **Ar** Argon 18
39 **K** Potassium 19	40 **Ca** Calcium 20	45 **Sc** Scandium 21	48 **Ti** Titanium 22	51 **V** Vanadium 23	52 **Cr** Chromium 24	55 **Mn** Manganese 25	56 **Fe** Iron 26	59 **Co** Cobalt 27	59 **Ni** Nickel 28	64 **Cu** Copper 29	65 **Zn** Zinc 30	70 **Ga** Gallium 31	73 **Ge** Germanium 32	75 **As** Arsenic 33	79 **Se** Selenium 34	80 **Br** Bromine 35	84 **Kr** Krypton 36
85 **Rb** Rubidium 37	88 **Sr** Strontium 38	89 **Y** Yttrium 39	91 **Zr** Zirconium 40	93 **Nb** Niobium 41	96 **Mo** Molybdenum 42	**Tc** Technetium 43	101 **Ru** Ruthenium 44	103 **Rh** Rhodium 45	106 **Pd** Palladium 46	108 **Ag** Silver 47	112 **Cd** Cadmium 48	115 **In** Indium 49	119 **Sn** Tin 50	122 **Sb** Antimony 51	128 **Te** Tellurium 52	127 **I** Iodine 53	131 **Xe** Xenon 54
133 **Cs** Caesium 55	137 **Ba** Barium 56	139 **La** Lanthanum 57 *	178 **Hf** Hafnium 72	181 **Ta** Tantalum 73	184 **W** Tungsten 74	186 **Re** Rhenium 75	190 **Os** Osmium 76	192 **Ir** Iridium 77	195 **Pt** Platinum 78	197 **Au** Gold 79	201 **Hg** Mercury 80	204 **Tl** Thallium 81	207 **Pb** Lead 82	209 **Bi** Bismuth 83	**Po** Polonium 84	**At** Astatine 85	**Rn** Radon 86
Fr Francium 87	226 **Ra** Radium 88	227 **Ac** Actinium 89															

140 **Ce** Cerium 58	141 **Pr** Praseodymium 59	144 **Nd** Neodymium 60	**Pm** Promethium 61	150 **Sm** Samarium 62	152 **Eu** Europium 63	157 **Gd** Gadolinium 64	159 **Tb** Terbium 65	162 **Dy** Dysprosium 66	165 **Ho** Holmium 67	167 **Er** Erbium 68	169 **Tm** Thulium 69	173 **Yb** Ytterbium 70	175 **Lu** Lutetium 71
232 **Th** Thorium 90	**Pa** Protactinium 91	238 **U** Uranium 92	**Np** Neptunium 93	**Pu** Plutonium 94	**Am** Americium 95	**Cm** Curium 96	**Bk** Berkelium 97	**Cf** Californium 98	**Es** Einsteinium 99	**Fm** Fermium 100	**Md** Mendelevium 101	**No** Nobelium 102	**Lr** Lawrencium 103

*58-71 Lanthanoid series
90-103 Actinoid series

Key

a **X** b	a = relative atomic mass X = atomic symbol b = proton (atomic) number

The volume of one mole of any gas is 24 dm^3 at room temperature and pressure (r.t.p.).

University of Cambridge International Examinations is part of the University of Cambridge Local Examinations Syndicate (UCLES) which is itself a department of the University of Cambridge.

www.theallpapers.com