UNIVERSITY OF CAMBRIDGE INTERNATIONAL EXAMINATIONS
International General Certificate of Secondary Education

BIOLOGY **0610/13**

Paper 1 Multiple Choice **October/November 2010**

45 minutes

Additional Materials: Multiple Choice Answer Sheet
Soft clean eraser
Soft pencil (type B or HB is recommended)

READ THESE INSTRUCTIONS FIRST

Write in soft pencil.
Do not use staples, paper clips, highlighters, glue or correction fluid.
Write your name, Centre number and candidate number on the Answer Sheet in the spaces provided unless this has been done for you.

There are **forty** questions on this paper. Answer **all** questions. For each question there are four possible answers **A**, **B**, **C** and **D**.
Choose the **one** you consider correct and record your choice in **soft pencil** on the separate Answer Sheet.

Read the instructions on the Answer Sheet very carefully.

Each correct answer will score one mark. A mark will not be deducted for a wrong answer.
Any rough working should be done in this booklet.

This document consists of **18** printed pages and **2** blank pages.

© UCLES 2010

www.theallpapers.com

1

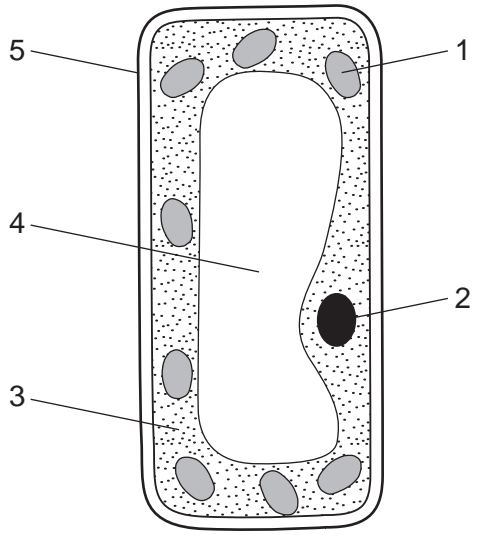

The diagram shows a cell from a plant leaf.

Which parts are not found in animal cells?

A 1 and 2 **B** 2 and 3 **C** 3 and 4 **D** 4 and 5

2

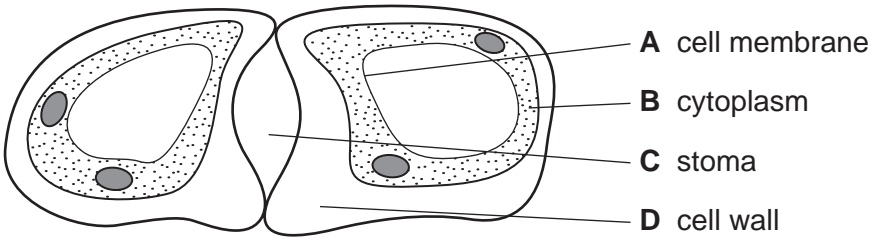

The diagram shows a student's drawing of guard cells.

Which label line is **incorrect**?

3 Water is a good solvent.

What does this mean?

A It dissolves well in many other substances.

B It flows easily through vessels.

C It is permeable to gases.

D Many substances dissolve well in it.

www.theallpapers.com

4

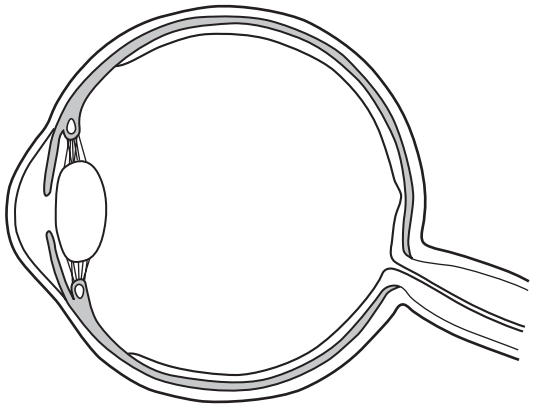

The diagram shows a structure found in the human body.

This is an example of

A an organ.

B an organism.

C an organ system.

D a tissue.

5 Which characteristic of living organisms can involve ingestion, absorption and assimilation?

A excretion

B growth

C nutrition

D respiration

6 The table shows some characteristic features of four vertebrates.

Which vertebrate is a mammal?

	feature				
	scales	lays eggs	feathers	wings	hair
A	✓	✓	✗	✗	✗
B	✗	✓	✗	✗	✗
C	✗	✓	✓	✓	✗
D	✗	✗	✗	✓	✓

key
✓ = present
✗ = not present

www.theallpapers.com

7

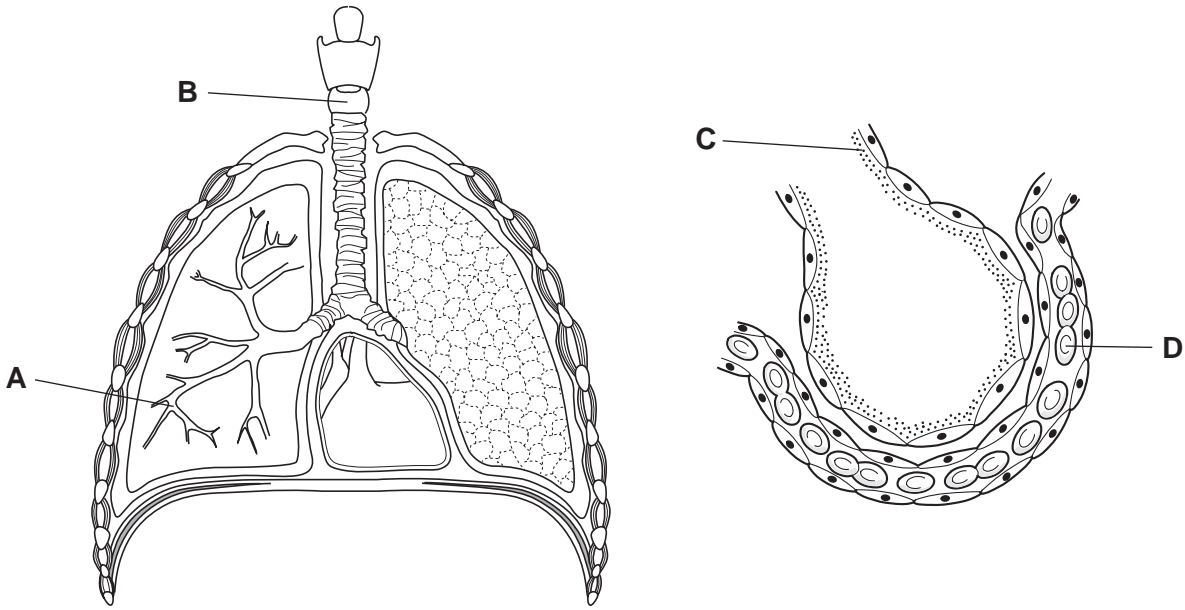

The diagram shows the breathing system and a section of an alveolus surrounded by a capillary.

Which label shows a cell?

8 Which system is used for naming species?

A binomial

B conservation

C dichotomous

D natural selection

9 The table shows vitamin and mineral salt content of four foods.

food	vitamin C	vitamin D	calcium	iron
1	low	high	low	low
2	low	low	low	high
3	low	low	high	low
4	high	low	low	low

Which foods would stop a person from suffering from anaemia (lack of haemoglobin) and scurvy (bleeding gums)?

	anaemia	scurvy
A	1	2
B	1	3
C	2	4
D	3	4

www.theallpapers.com

10 What does the digestion of starch produce?

A fatty acids

B glucose

C mineral salts

D water

11

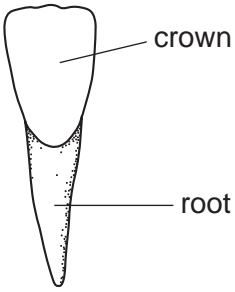

The diagram shows a type of tooth.

Use the key to identify the tooth.

1	double rooted tooth	go to 2
	single rooted tooth	go to 3
2	flattened crown	**A**
	deeply ridged crown	**B**
3	chisel shaped tooth	**C**
	cone shaped tooth	**D**

12 Which substance is lost from the body by the kidneys, lungs and skin?

A carbon dioxide

B excess ions

C urea

D water

www.theallpapers.com

13

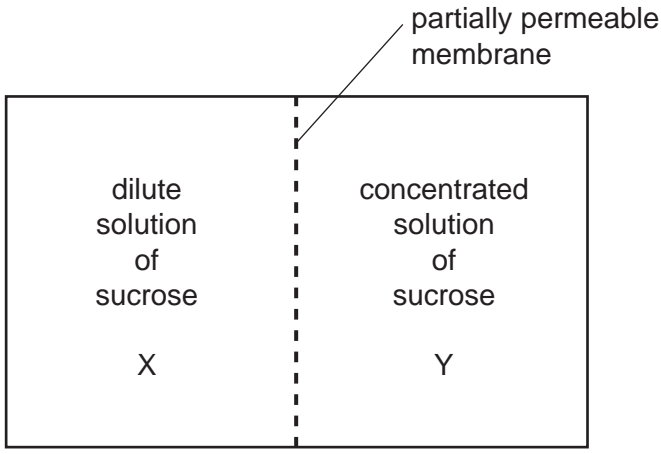

The diagram shows two solutions that are separated by a partially permeable membrane.

In which direction will most water molecules move in relation to their concentration gradient?

A from X to Y against their concentration gradient

B from X to Y down their concentration gradient

C from Y to X against their concentration gradient

D from Y to X down their concentration gradient

14 Six test-tubes were set up at different temperatures. Each contained identical solutions containing starch and amylase mixtures. The table shows the time taken for the reactions to finish in each test-tube.

temperature / °C	15	25	35	45	55	65
time / seconds	35	22	13	5	35	66

At which temperature does the amylase work best?

A 15 °C **B** 35 °C **C** 45 °C **D** 65 °C

15

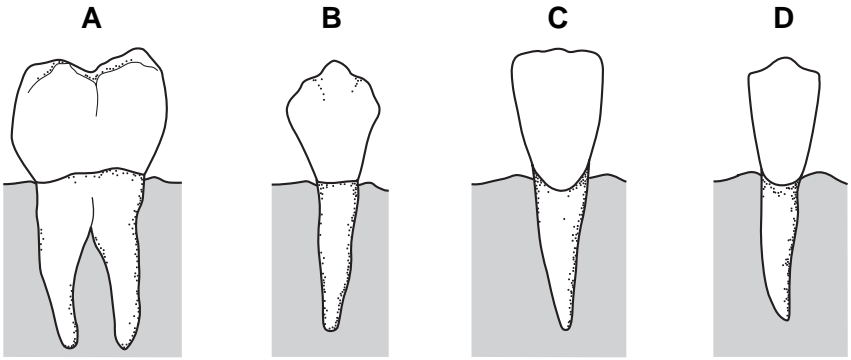

Which type of tooth is used for crushing food?

www.theallpapers.com

16 Two enzyme-controlled reactions are shown.

$$\text{amino acids} \xrightarrow{\text{enzyme 1}} \text{proteins}$$

$$\text{proteins} \xrightarrow{\text{enzyme 2}} \text{amino acids}$$

From these reactions, what deduction can be made about enzymes?

A Enzyme 1 has been changed to enzyme 2.

B Enzyme 2 slows down the production of amino acids.

C Enzymes can build up large molecules.

D Enzymes only break down large molecules.

17

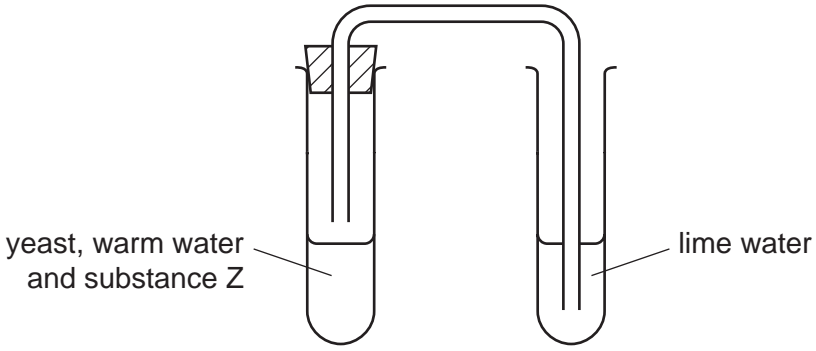

Yeast, warm water and substance Z were put into a test-tube. The apparatus was then set up as shown. After a while, the lime water began to go cloudy.

What is substance Z?

A alcohol

B carbon dioxide

C glucose

D oxygen

18 What are the effects of smoking on the gas exchange system?

	mucus in the airways	chance of lung infection
A	decreased	decreased
B	decreased	increased
C	increased	decreased
D	increased	increased

www.theallpapers.com

19 Where do the breakdown of drugs and the storage of urine occur?

	breakdown of drugs	storage of urine
A	kidney	muscles
B	liver	bladder
C	liver	kidney
D	muscles	liver

20

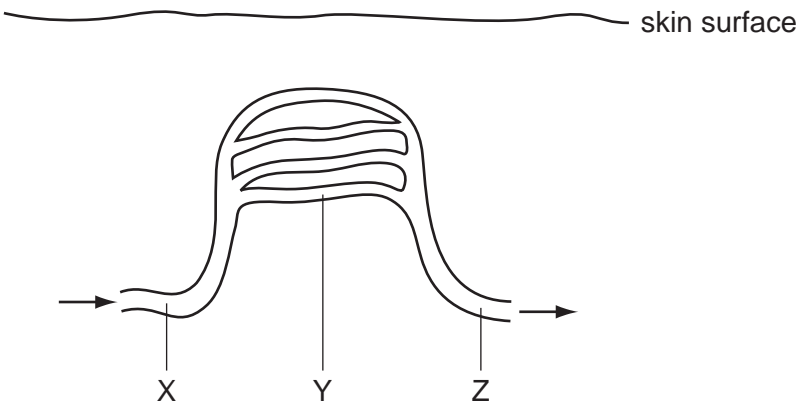

The diagram shows some blood vessels near the surface of the skin.

If vasoconstriction occurs at X, what happens to the blood flow at Y and Z?

	Y	Z
A	decreases	decreases
B	decreases	stays constant
C	increases	increases
D	increases	stays constant

www.theallpapers.com

21

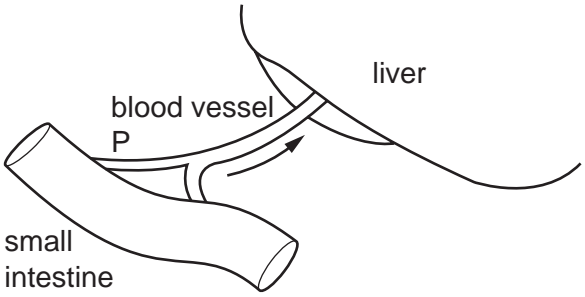

The diagram shows blood vessel P which carries digested food from the small intestine to the liver.

Which row describes the level of glucose in blood vessel P and the level of glycogen in the liver, shortly after a meal containing carbohydrates?

	glucose in blood vessel P	glycogen in liver
A	high	decreasing
B	high	increasing
C	low	decreasing
D	low	increasing

22 How often must a blood cell in the renal artery pass through the heart before it again reaches the renal artery?

A once

B twice

C three times

D four times

www.theallpapers.com

23

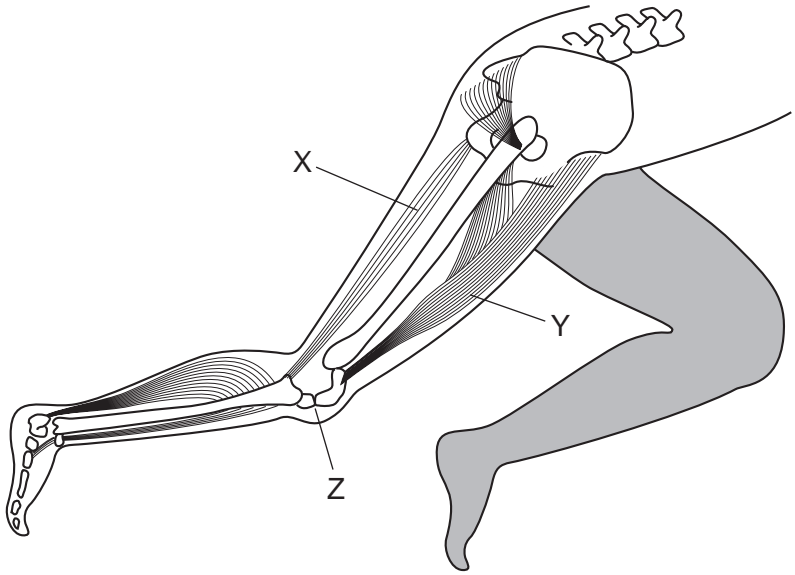

The diagram shows some bones and muscles in a leg of a human.

What happens to muscle Y and to the leg at joint Z, when muscle X contracts?

	muscle Y	leg at joint Z
A	contracts	bends
B	contracts	straightens
C	relaxes	bends
D	relaxes	straightens

24 What are the properties of an efficient gas exchange system, assuming it has a good blood supply?

A large surface and thick walls

B large surface and thin walls

C small surface and thick walls

D small surface and thin walls

www.theallpapers.com

25

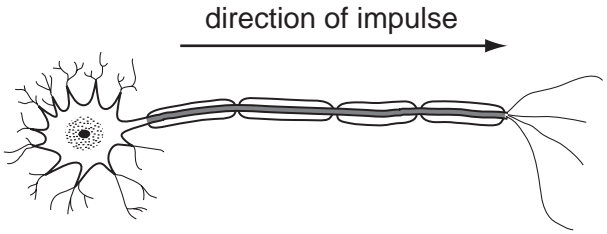

The diagram shows a neurone carrying an impulse.

Which row describes the type of neurone and the direction of impulse?

	type of neurone	direction of impulse
A	motor	towards the spinal cord
B	motor	away from the spinal cord
C	sensory	towards the spinal cord
D	sensory	away from the spinal cord

26

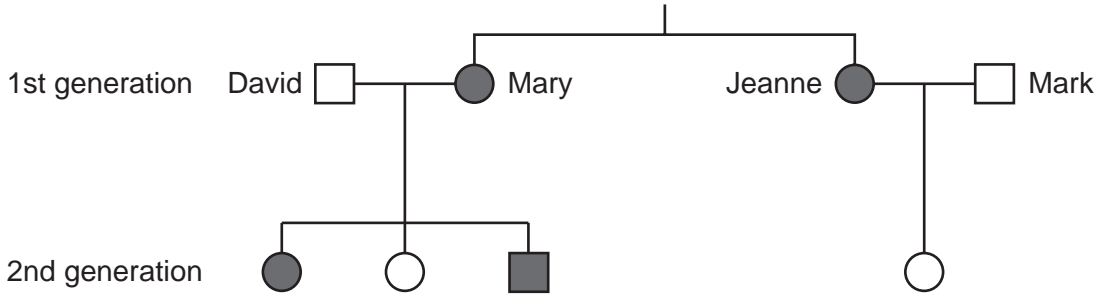

The diagram shows a family tree and the inheritance of the ability to taste a certain substance.

The allele for the ability to taste this substance is dominant.

key

represents a male 'taster'

represents a male 'non-taster'

represents a female 'taster'

represents a female 'non-taster'

Which statement about the genotypes of the sisters Mary and Jeanne is correct?

A Mary is heterozygous and Jeanne is homozygous.

B Mary is homozygous and Jeanne is heterozygous.

C They are both heterozygous.

D They are both homozygous.

www.theallpapers.com

27

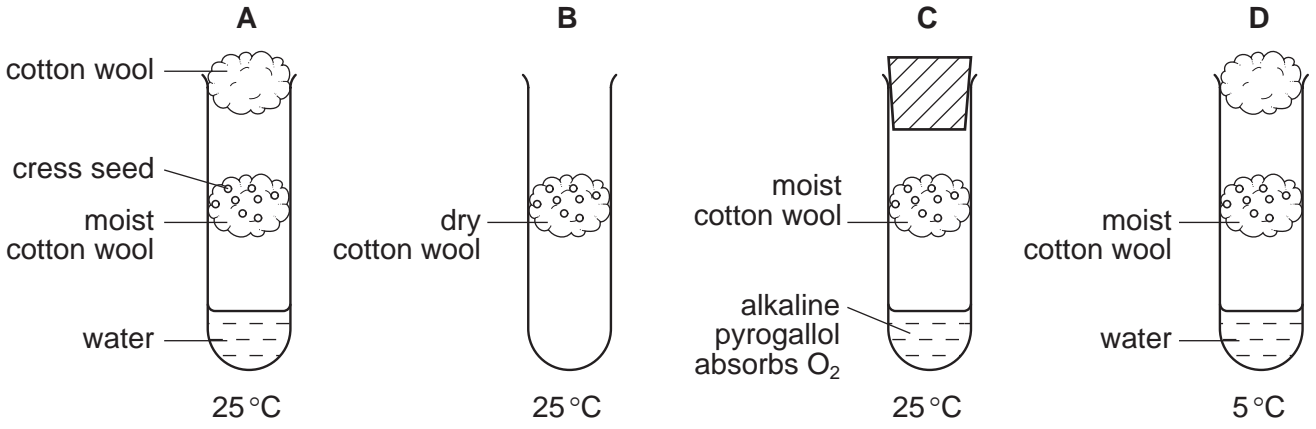

In an experiment to investigate the effects of various environmental factors on germination, four boiling tubes were set up as shown.

In which tube would the seeds germinate most quickly?

28 Which type of reproduction and which type of cell division produces nuclei with half the number of chromosomes?

	type of reproduction	type of cell division
A	asexual	meiosis
B	asexual	mitosis
C	sexual	meiosis
D	sexual	mitosis

www.theallpapers.com

29 The calendar shows the menstrual cycle of a woman in September 2008.

Sunday	Monday	Tuesday	Wednesday	Thursday	Friday	Saturday
	1	2	3	4	5	6
7	8	9	10	11	12	13
14	15	16	17	18	19	20
21	22	23	24	25	26	27
28	29	30				

key

= ovulation

= menstruation

Why could fertilisation **not** take place if sperms are released into the vagina on 8th September?

A Sperms are washed out of the female uterus by the menstrual flow.

B Sperms can survive in the female reproductive system only for 3 or 4 days.

C Sperms must be released after ovulation for fertilisation to take place.

D The uterus lining is washed out of the female body during menstruation.

www.theallpapers.com

30

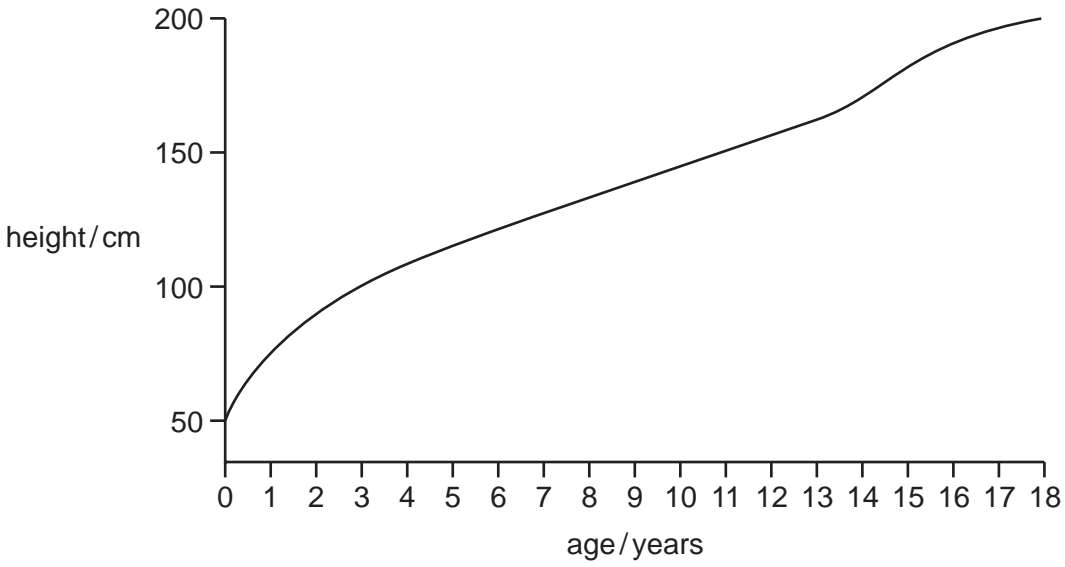

The graph shows how the height of a child changes with age.

When is the child's growth rate fastest?

A 0-1 years

B 3-8 years

C 14-15 years

D 16-17 years

31

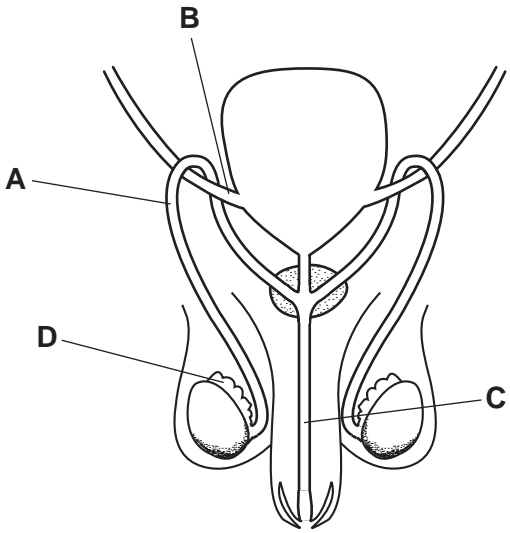

The diagram shows some parts of the male reproductive system.

Which part is cut during a vasectomy?

www.theallpapers.com

32 In some animals, B is the allele for normal skin (without spots) and b is the allele for spotted skin.

A pair of these animals has 37 offspring, 18 with spots and 19 without.

What are the most likely genotypes of the parents?

A BB × BB **B** Bb × Bb **C** Bb × bb **D** bb × bb

33 A persistent pesticide is one that does not break down.

What is one disadvantage of a persistent pesticide?

A It becomes more concentrated at each level in the food chain.

B It breaks down within a few months.

C It only destroys one particular pest in the food chain.

D It does not dissolve in water.

34

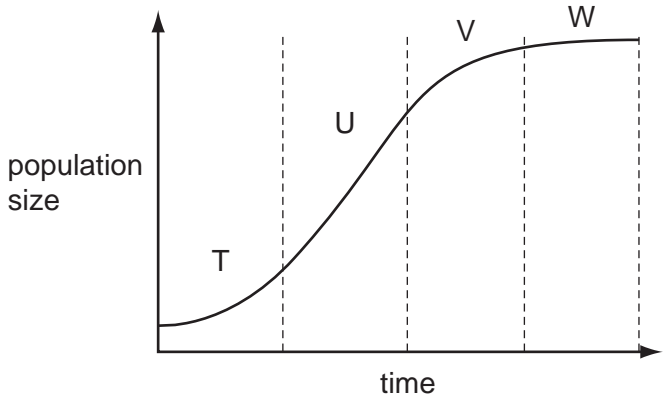

The graph shows the growth of a population in a suitable environment.

During which two stages is the population affected by lack of resources as a limiting factor?

A T and U **B** U and V **C** V and W **D** W and T

35 At each stage in a food chain, energy is lost.

What is a result of this?

A All living organisms respire.

B Food chains always begin with green plants.

C Plants are called producers and animals consumers.

D There are very few food chains with more than five organisms.

www.theallpapers.com

36

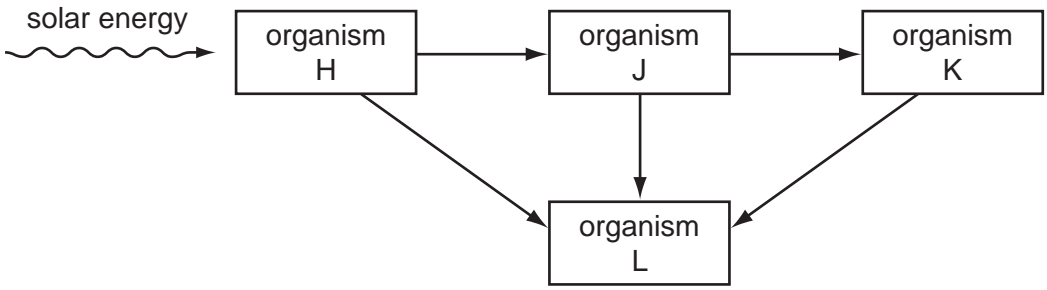

The diagram shows a simple food web.

What must organism J be?

A a carnivore

B a decomposer

C a herbivore

D a producer

37 What effect does deforestation have on the levels of carbon dioxide, oxygen and water vapour in the atmosphere?

	carbon dioxide	oxygen	water vapour
A	less	less	more
B	less	more	more
C	more	less	less
D	more	more	less

www.theallpapers.com

38

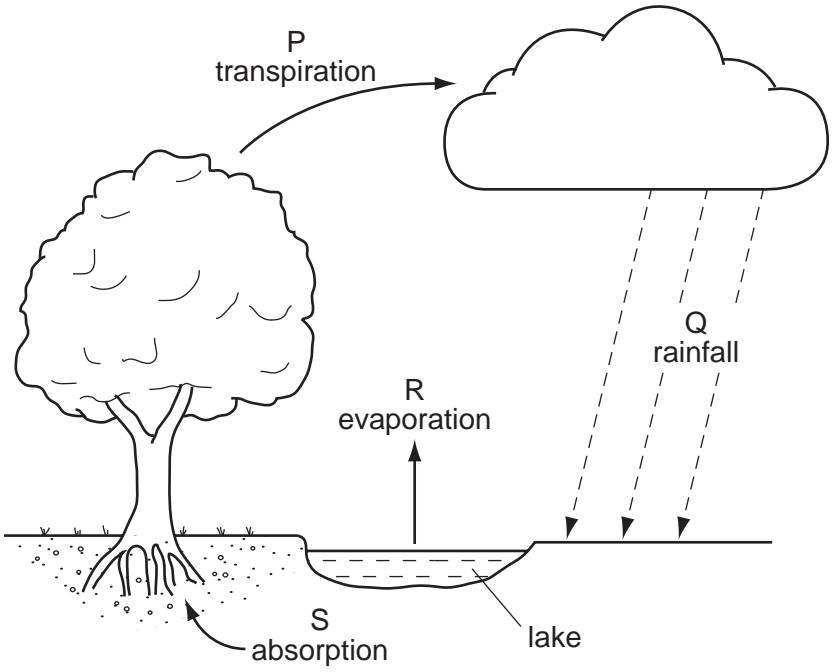

The diagram shows part of the water cycle.

Which processes will be slowed down by an increase in humidity?

A P and Q **B** P and R **C** Q and R **D** Q and S

39

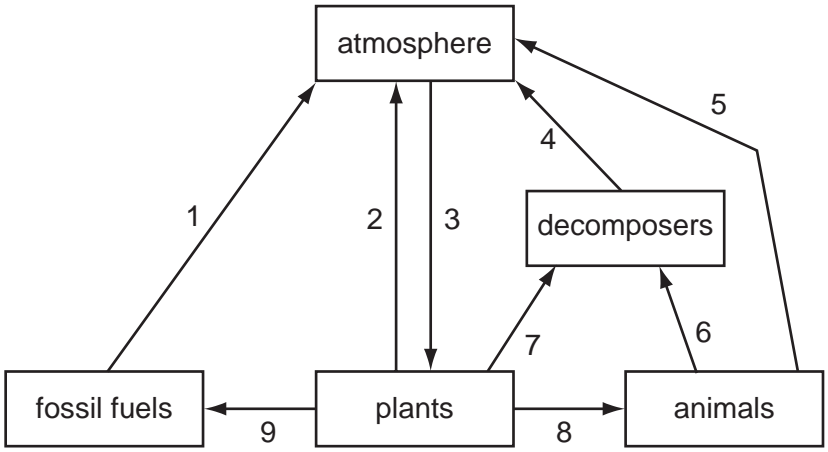

The diagram represents the carbon cycle. Processes involved in the circulation of carbon are numbered 1 to 9.

Which processes are parts of a food web?

A 1, 2 and 3 **B** 1, 5 and 8 **C** 2, 4 and 9 **D** 6, 7 and 8

www.theallpapers.com

40

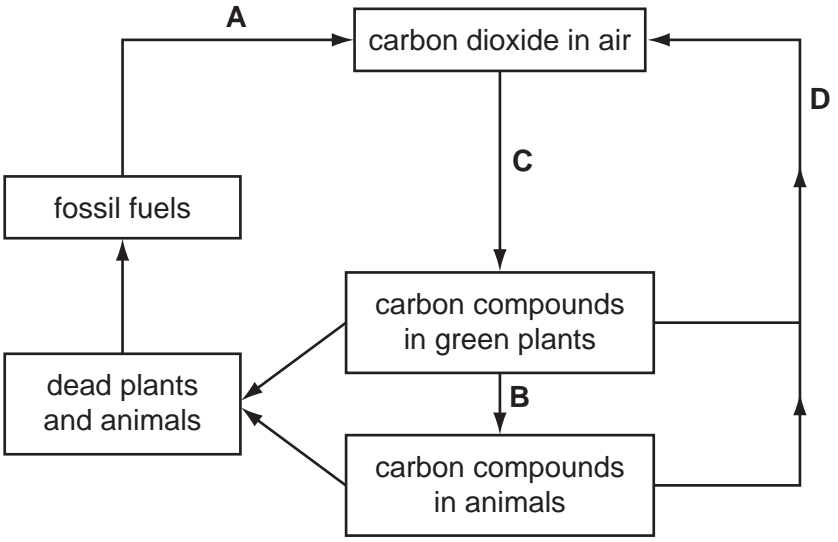

Which part of the carbon cycle involves the release of energy from food substances in all living cells?

www.theallpapers.com

BLANK PAGE

www.theallpapers.com

BLANK PAGE

Permission to reproduce items where third-party owned material protected by copyright is included has been sought and cleared where possible. Every reasonable effort has been made by the publisher (UCLES) to trace copyright holders, but if any items requiring clearance have unwittingly been included, the publisher will be pleased to make amends at the earliest possible opportunity.

University of Cambridge International Examinations is part of the Cambridge Assessment Group. Cambridge Assessment is the brand name of University of Cambridge Local Examinations Syndicate (UCLES), which is itself a department of the University of Cambridge.

© UCLES 2010

www.theallpapers.com