UNIVERSITY OF CAMBRIDGE INTERNATIONAL EXAMINATIONS
International General Certificate of Secondary Education

BIOLOGY **0610/01**

Paper 1 Multiple Choice

May/June 2004

45 minutes

Additional Materials: Multiple Choice Answer Sheet
Soft clean eraser
Soft pencil (type B or HB is recommended)

READ THESE INSTRUCTIONS FIRST

Write in soft pencil.
Do not use staples, paper clips, highlighters, glue or correction fluid.
Write your name, Centre number and candidate number on the answer sheet in the spaces provided unless this has been done for you.

There are **forty** questions on this paper. Answer **all** questions. For each question there are four possible answers **A**, **B**, **C**, and **D**.
Choose the **one** you consider correct and record your choice in **soft pencil** on the separate answer sheet.

Read the instructions on the answer sheet very carefully.

Each correct answer will score one mark. A mark will not be deducted for a wrong answer.
Any rough working should be done in this booklet.

This document consists of **16** printed pages.

IB04 06_0610_01/2RP
© UCLES 2004

UNIVERSITY of CAMBRIDGE
International Examinations

[Turn over

www.theallpapers.com

1 What is a characteristic of all living organisms?

A breathing

B circulation

C egestion

D sensitivity

2 Which kind of skin do amphibians have?

A dry without scales

B dry with scales

C moist without scales

D moist with scales

3 The diagram shows how *Homo sapiens* (modern people) could have evolved from their ancestors.

Homo sapiens (modern people)
↑
Homo neanderthalensis
↑
Homo erectus
↑
Homo habilis (very early people)

Which statement about modern people and their ancestors is correct?

A They are in the same species and the same genus.

B They are in the same species but not the same genus.

C They are in the same genus but not the same species.

D They are neither the same species nor the same genus.

4 Which structures are found in a human sperm cell?

	cell membrane	cell wall	haploid nucleus
A	✓	✗	✗
B	✓	✗	✓
C	✓	✓	✓
D	✗	✓	✓

key
✓ = present
✗ = absent

www.theallpapers.com

5

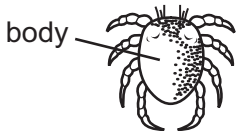

The diagram shows an animal.

Using the key, which animal is it?

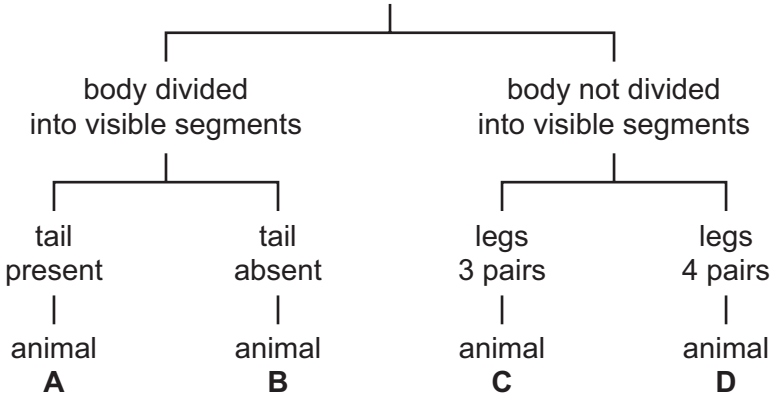

Use the diagram of a section through a leaf to answer questions **6** and **7**.

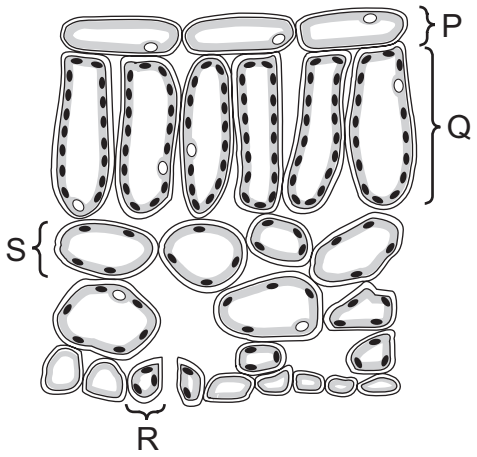

6 Which can perform the most photosynthesis?

A P **B** Q **C** R **D** S

7 The structures shown are all parts of the same

A cell.

B organ.

C organ system.

D tissue.

www.theallpapers.com

8 The diagrams show examples of movement of substances in organisms.

alveoli	small intestine	atmosphere
↓	↓	↓
oxygen	amino acids	carbon dioxide
↓	↓	↓
capillaries	capillaries	leaf cells

Which process is taking place in all three examples?

A assimilation

B diffusion

C osmosis

D translocation

9 Some red blood cells were placed in distilled water and others were placed in three salt solutions of different concentrations.

Which diagram shows the appearance of a cell has changed after being in the distilled water for a short time?

A

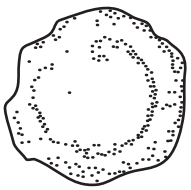

B

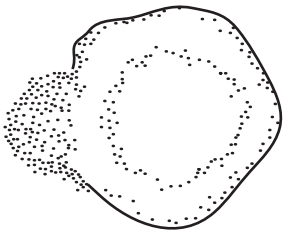

C

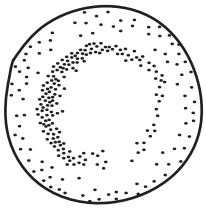

D

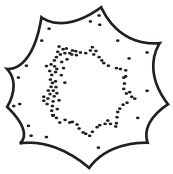

10 The table shows the conditions in four test-tubes containing equal quantities of starch and salivary amylase.

In which test-tube is the starch broken down fastest?

	pH	temperature
A	2	27
B	2	37
C	7	27
D	7	37

© UCLES 2004

www.theallpapers.com

11 Which graph shows the effect of temperature on the activity of an enzyme?

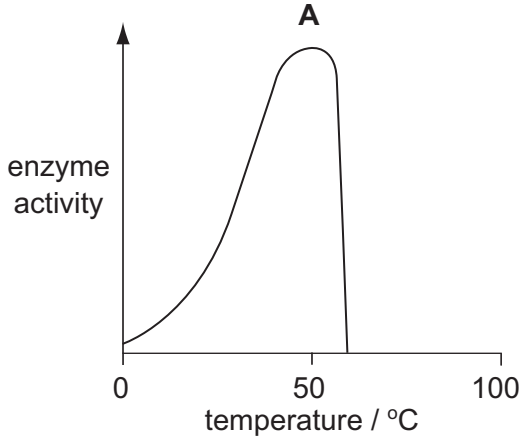

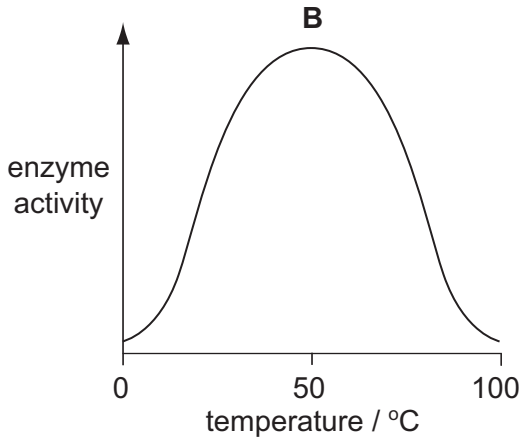

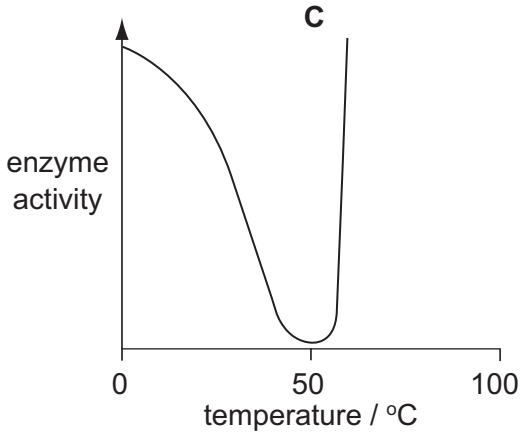

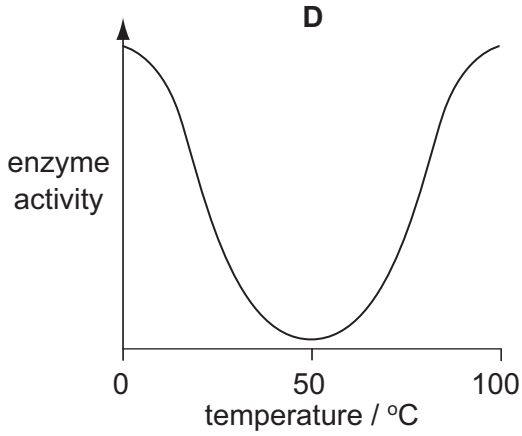

www.theallpapers.com

12

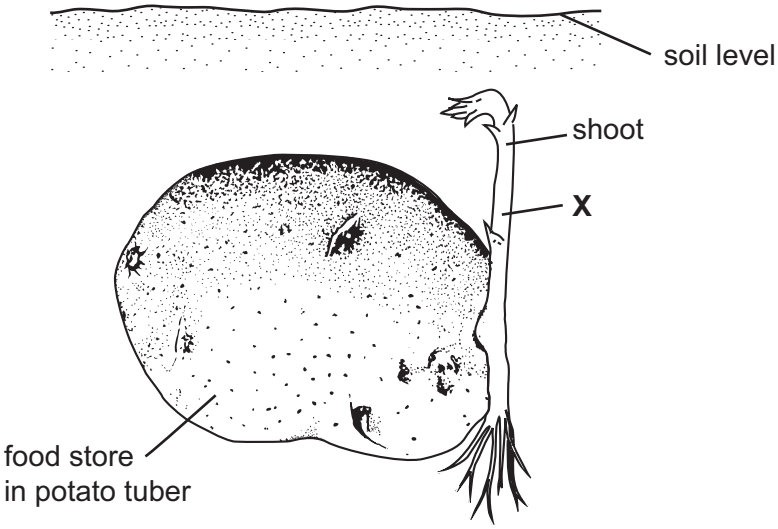

The diagram shows a shoot growing from a potato tuber.

What is being transported in the phloem cells at **X**?

A starch downwards

B starch upwards

C sugars downwards

D sugars upwards

13 Which substance contains nitrogen?

A fat

B glucose

C protein

D starch

14 Why is sunlight necessary for photosynthesis?

A It is a catalyst.

B It is a source of energy.

C It provides nutrients.

D It provides oxygen.

© UCLES 2004

www.theallpapers.com

15 The table shows the percentage of protein, fat and carbohydrate in four samples of dried food.

Which sample has the highest energy content?

	protein %	fat %	carbohydrate %
A	76	9	15
B	17	0	83
C	33	32	35
D	15	85	0

16 The table shows some of the nutrients in four meals.

Which meal will be the most likely to stimulate peristalsis in the alimentary canal?

	g / 100 g			
	carbohydrate	fat	fibre (roughage)	protein
A	18	12	8	25
B	30	32	2	12
C	40	15	10	5
D	38	4	22	10

www.theallpapers.com

17

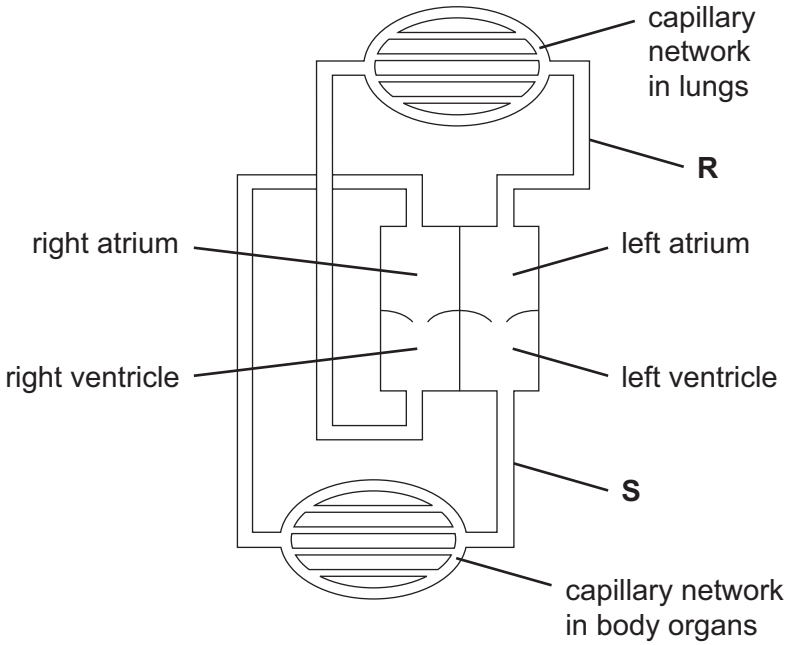

The diagram shows the circulatory system of a mammal.

What describes the blood in vessels **R** and **S**?

	R	S
A	deoxygenated	deoxygenated
B	deoxygenated	oxygenated
C	oxygenated	deoxygenated
D	oxygenated	oxygenated

18 From which organ is most carbon dioxide excreted?

A kidney

B liver

C lung

D skin

19 Which word equation represents anaerobic respiration in muscles?

A glucose → lactic acid + energy

B glucose → ethanol + carbon dioxide + energy

C glucose + oxygen → carbon dioxide + water + energy

D glucose + oxygen → lactic acid + water + energy

© UCLES 2004

www.theallpapers.com

20 Which process in green plants produces carbon dioxide?

A photosynthesis

B respiration

C translocation

D transpiration

21

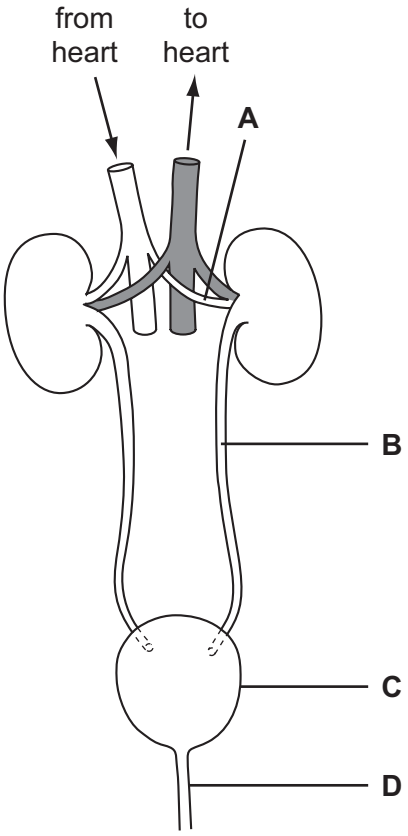

The diagram shows structures associated with the human urinary system.

Which structure is the urethra?

www.theallpapers.com

22

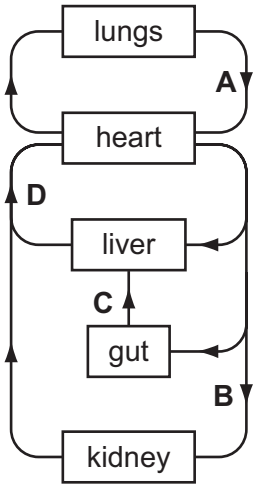

The diagram shows part of the human circulatory system.

In which vessel will absorbed alcohol first be found?

23

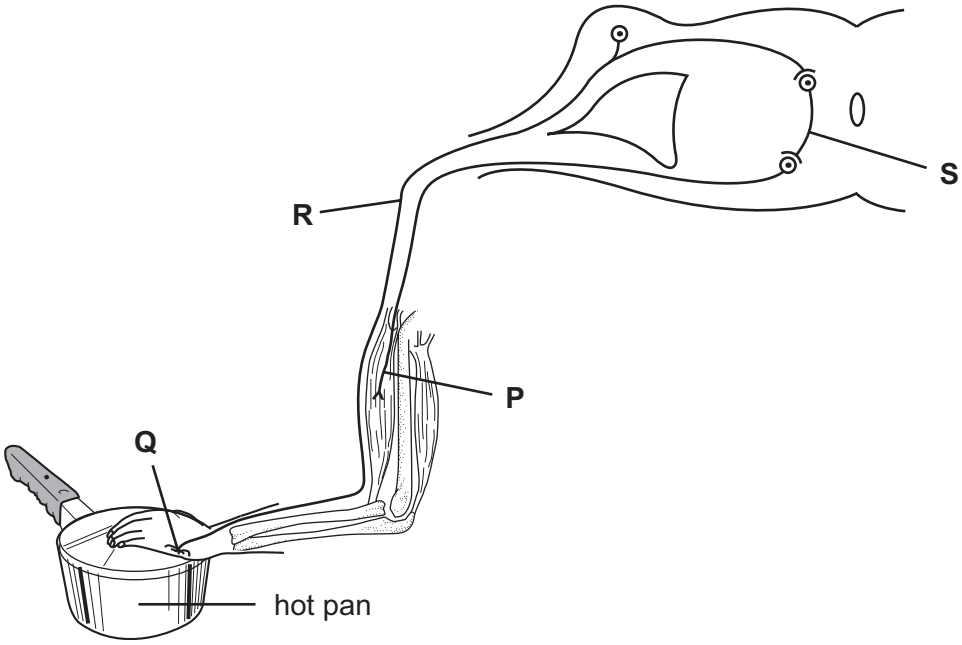

The diagram shows the structures involved in a reflex action.

What shows the sequence in which these structures become involved?

A P → Q → R → S

B P → S → R → Q

C Q → R → S → P

D Q → S → P → R

www.theallpapers.com

24 A person moves from sunlight into a dark room.

How do their eyes respond?

A The blind spots become larger.

B The blind spots become smaller.

C The pupils become larger.

D The pupils become smaller.

25 Which features are characteristic of insect-pollinated flowers?

A bright petals, large feathery stigmas

B bright petals, rough sticky pollen

C large feathery stigmas, nectaries

D small light pollen, nectaries

26 Which substance normally passes from a fetus to its mother through the placenta?

A alcohol

B glucose

C oxygen

D urea

27 What is the best measurement to determine the growth of seedlings?

A the dry mass of the whole seedling

B the height and width of the parts above ground

C the length from the root-tip to the stem-tip

D the total number of leaves

www.theallpapers.com

28

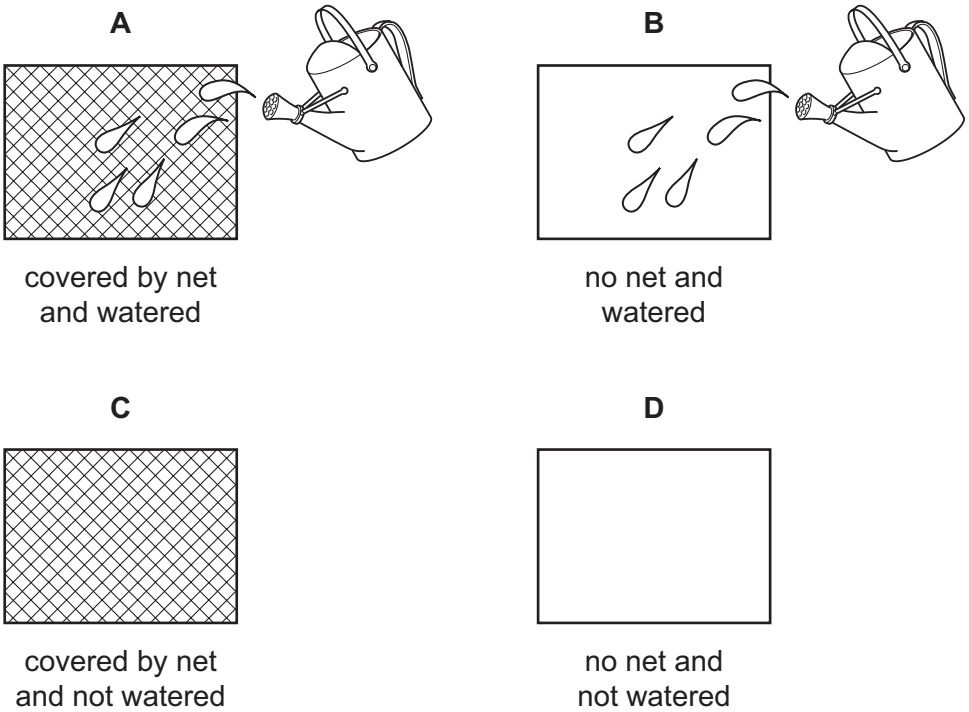

A plot of land was divided into four. Each part was sown with 100 seeds in the dry season. Two parts were covered with a net to stop small birds and mammals entering and two were watered, as shown in the diagram.

In which plot would most seeds germinate?

29 Which shows the sex chromosomes in the body cells and in the sex cells in a man?

	body cells	sex cells
A	XX	all X
B	XX	all XX
C	XY	X or Y
D	XY	all XY

30 In humans, which types of variation are shown by blood group and height?

	blood group	height
A	continuous	continuous
B	continuous	discontinuous
C	discontinuous	continuous
D	discontinuous	discontinuous

© UCLES 2004

www.theallpapers.com

31 In a certain plant, the allele for white fruit, W, is dominant over the allele for yellow fruit, w.

A white-fruited plant was crossed with a yellow-fruited plant. About half of the offspring were white-fruited and the other half were yellow-fruited.

Which genotypes did the parent plants have?

A ww and ww

B Ww and ww

C WW and ww

D WW and Ww

32

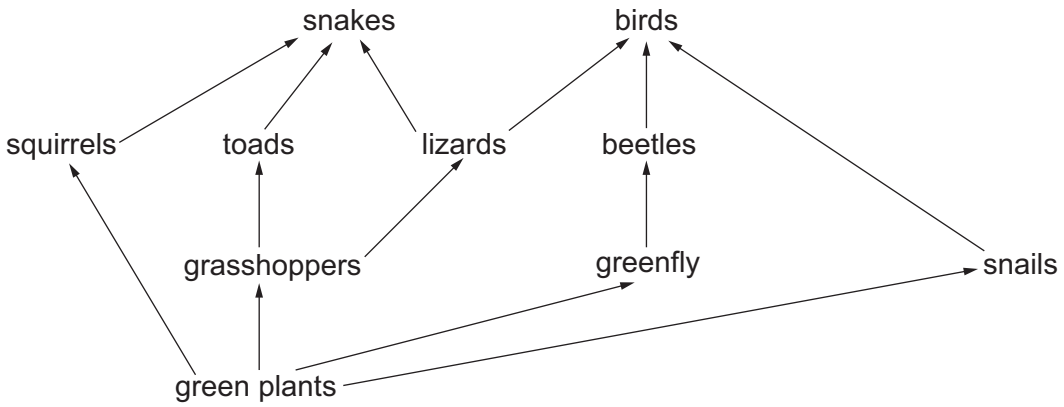

The diagram shows a food web.

Which organisms will increase in number, if the number of snakes increases?

A birds

B grasshoppers

C lizards

D squirrels

www.theallpapers.com

33 Which organism would be a producer in a food chain?

A

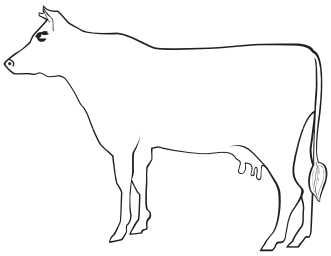

B

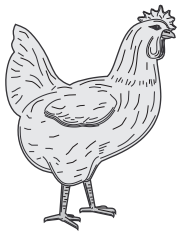

C

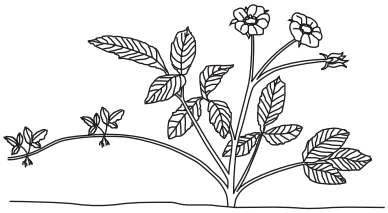

D

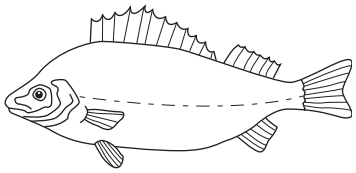

34 From which food chain is **least** energy lost?

A green plant → human

B green plant → sheep → human

C green plant → cow (milk) → human

D green plant → small fish → large fish → human

35

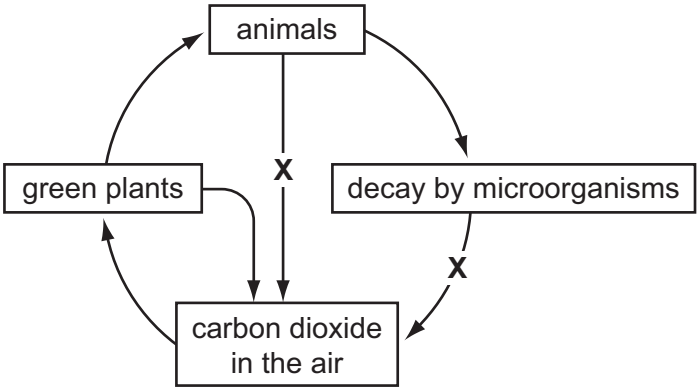

The diagram shows part of the carbon cycle.

What does **X** represent?

A death

B digestion

C photosynthesis

D respiration

www.theallpapers.com

36

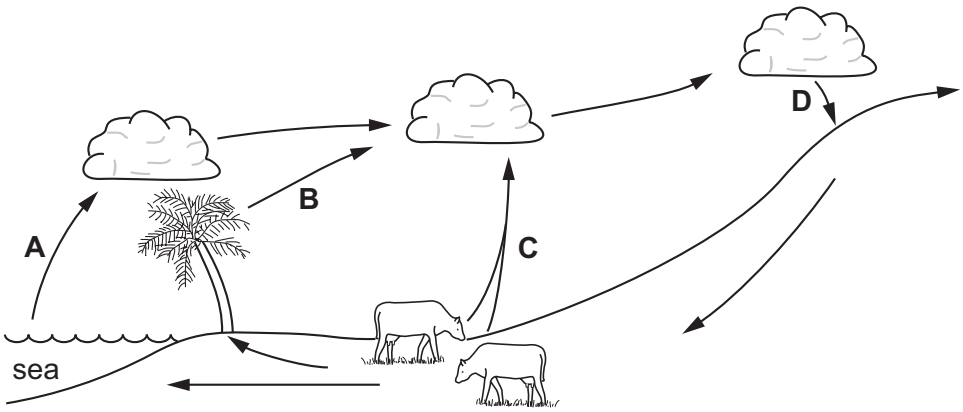

The diagram represents stages in the water cycle.

At which stage is the water in liquid form?

37 In which process is oxygen a waste product?

A active transport

B aerobic respiration

C anaerobic respiration

D photosynthesis

38

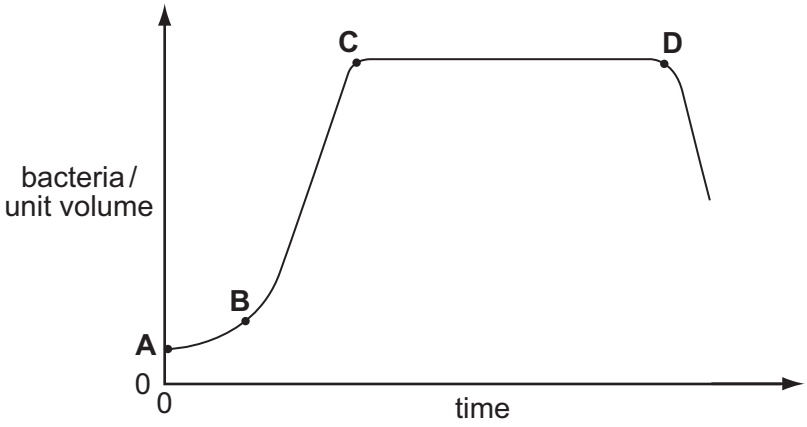

The graph shows the growth of a population of bacteria in a closed jar of nutrient solution.

At which point do limiting factors begin to control the growth of the population?

www.theallpapers.com

39

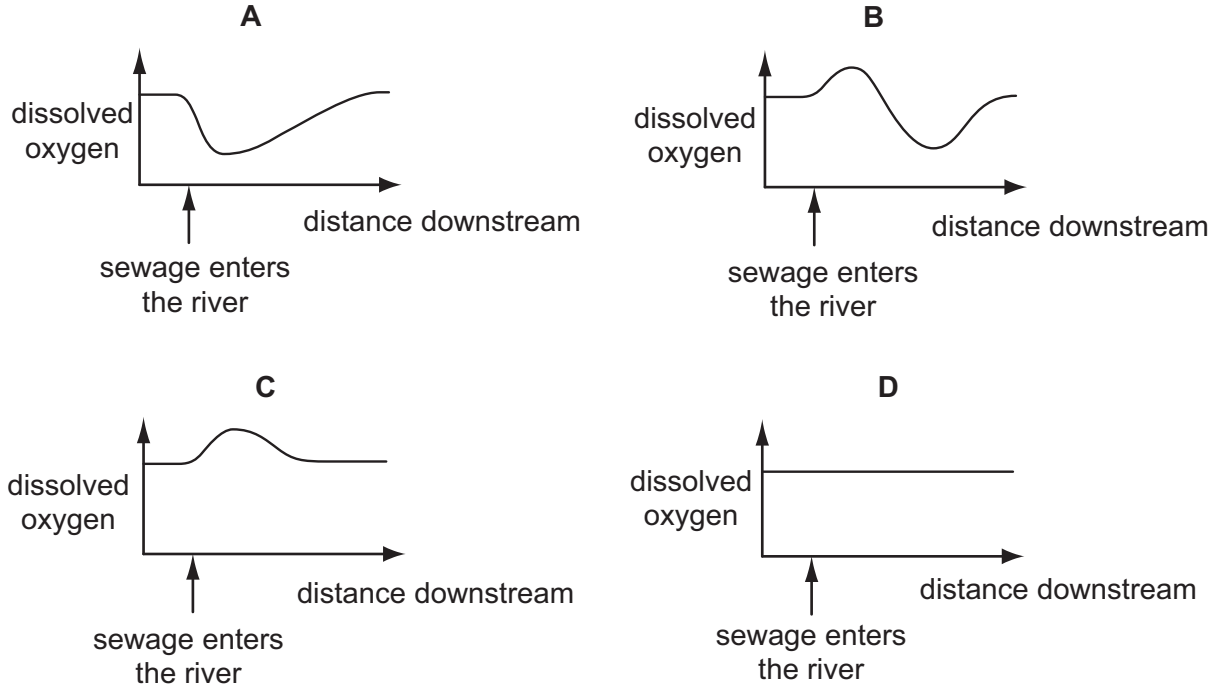

Which graph shows the effect of pollution by sewage on the amount of oxygen dissolved in a river?

40

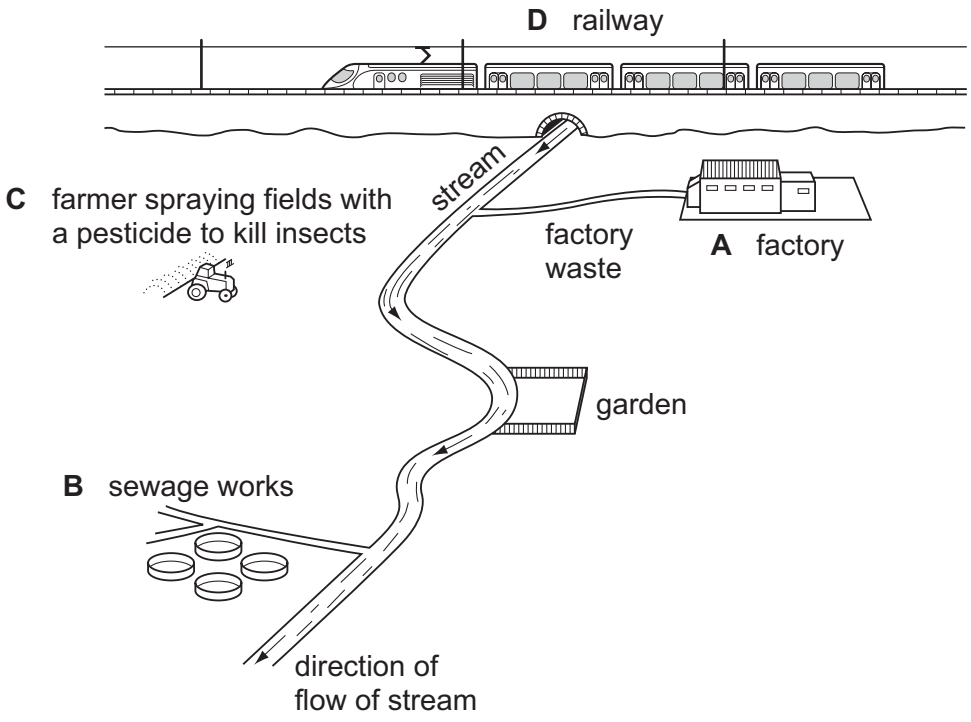

A gardener planted some water plants in the stream at the bottom of the garden shown on the diagram. At first the plants grew well but after a while they died.

Which source of pollution is most likely to have caused the death of the plants?

Every reasonable effort has been made to trace all copyright holders. The publishers would be pleased to hear from anyone whose rights we have unwittingly infringed.

University of Cambridge International Examinations is part of the University of Cambridge Local Examinations Syndicate (UCLES) which is itself a department of the University of Cambridge.

© UCLES 2004

www.theallpapers.com