UNIVERSITY OF CAMBRIDGE INTERNATIONAL EXAMINATIONS
General Certificate of Education
Advanced Subsidiary Level and Advanced Level

MATHEMATICS **9709/42**

Paper 4 Mechanics 1 **(M1)** **October/November 2013**

1 hour 15 minutes

Additional Materials: Answer Booklet/Paper
Graph Paper
List of Formulae (MF9)

READ THESE INSTRUCTIONS FIRST

If you have been given an Answer Booklet, follow the instructions on the front cover of the Booklet.
Write your Centre number, candidate number and name on all the work you hand in.
Write in dark blue or black pen.
You may use a soft pencil for any diagrams or graphs.
Do not use staples, paper clips, highlighters, glue or correction fluid.

Answer **all** the questions.
Give non-exact numerical answers correct to 3 significant figures, or 1 decimal place in the case of angles in degrees, unless a different level of accuracy is specified in the question.
Where a numerical value for the acceleration due to gravity is needed, use $10\,\mathrm{m\,s^{-2}}$.
The use of an electronic calculator is expected, where appropriate.
You are reminded of the need for clear presentation in your answers.

At the end of the examination, fasten all your work securely together.
The number of marks is given in brackets [ ] at the end of each question or part question.
The total number of marks for this paper is 50.
Questions carrying smaller numbers of marks are printed earlier in the paper, and questions carrying larger numbers of marks later in the paper.

This document consists of **4** printed pages.

© UCLES 2013

www.theallpapers.com

1

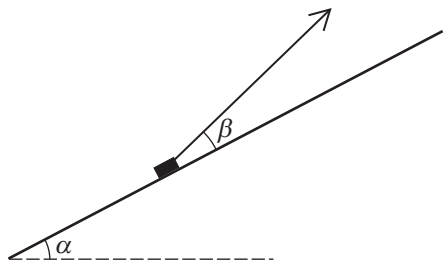

A small block of weight 5.1 N rests on a smooth plane inclined at an angle α to the horizontal, where $\sin\alpha = \frac{8}{17}$. The block is held in equilibrium by means of a light inextensible string. The string makes an angle β above the line of greatest slope on which the block rests, where $\sin\beta = \frac{7}{25}$ (see diagram). Find the tension in the string. [3]

2 A box of mass 25 kg is pulled in a straight line along a horizontal floor. The box starts from rest at a point A and has a speed of $3\,\mathrm{m\,s^{-1}}$ when it reaches a point B. The distance AB is 15 m. The pulling force has magnitude 220 N and acts at an angle of $\alpha°$ above the horizontal. The work done against the resistance to motion acting on the box, as the box moves from A to B, is 3000 J. Find the value of α. [5]

3 The resistance to motion acting on a runner of mass 70 kg is kv N, where $v\,\mathrm{m\,s^{-1}}$ is the runner's speed and k is a constant. The greatest power the runner can exert is 100 W. The runner's greatest steady speed on horizontal ground is $4\,\mathrm{m\,s^{-1}}$.

(i) Show that $k = 6.25$. [2]

(ii) Find the greatest steady speed of the runner while running uphill on a straight path inclined at an angle α to the horizontal, where $\sin\alpha = 0.05$. [4]

4

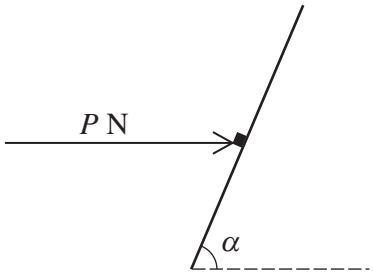

A rough plane is inclined at an angle α to the horizontal, where $\tan\alpha = 2.4$. A small block of mass 0.6 kg is held at rest on the plane by a horizontal force of magnitude P N. This force acts in a vertical plane through a line of greatest slope (see diagram). The coefficient of friction between the block and the plane is 0.4. The block is on the point of slipping down the plane. By resolving forces parallel to and perpendicular to the inclined plane, or otherwise, find the value of P. [8]

www.theallpapers.com

5 A particle P moves in a straight line. P starts from rest at O and travels to A where it comes to rest, taking 50 seconds. The speed of P at time t seconds after leaving O is $v\,\mathrm{m\,s^{-1}}$, where v is defined as follows.

$$\begin{aligned} \text{For } 0 \leqslant t \leqslant 5, &\quad v = t - 0.1t^2, \\ \text{for } 5 \leqslant t \leqslant 45, &\quad v \text{ is constant}, \\ \text{for } 45 \leqslant t \leqslant 50, &\quad v = 9t - 0.1t^2 - 200. \end{aligned}$$

(i) Find the distance travelled by P in the first 5 seconds. [3]

(ii) Find the total distance from O to A, and deduce the average speed of P for the whole journey from O to A. [6]

6

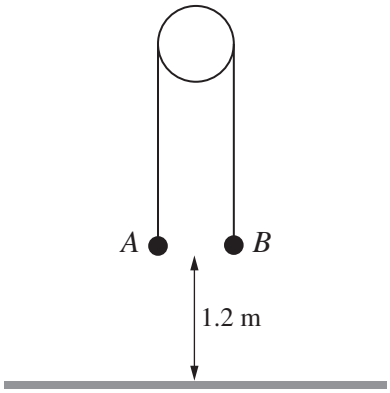

Particles A of mass 0.4 kg and B of mass 1.6 kg are attached to the ends of a light inextensible string which passes over a fixed smooth pulley. A is held at rest and B hangs freely, with both straight parts of the string vertical and both particles at a height of 1.2 m above the floor (see diagram). A is released and both particles start to move.

(i) Find the work done on B by the tension in the string, as B moves to the floor. [5]

When particle B reaches the floor it remains at rest. Particle A continues to move upwards.

(ii) Find the greatest height above the floor reached by particle A. [4]

[Question 7 is printed on the next page.]

www.theallpapers.com

7

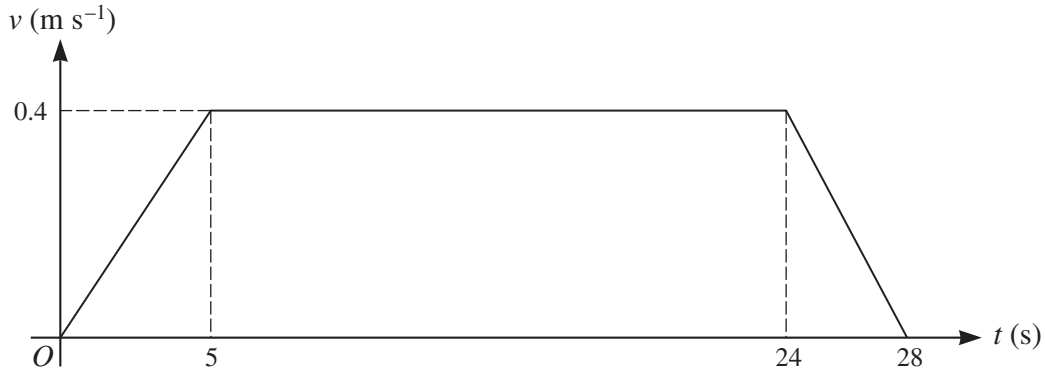

An elevator is pulled vertically upwards by a cable. The velocity-time graph for the motion is shown above. Find

(i) the distance travelled by the elevator, [2]

(ii) the acceleration during the first stage and the deceleration during the third stage. [2]

The mass of the elevator is 800 kg and there is a box of mass 100 kg on the floor of the elevator.

(iii) Find the tension in the cable in each of the three stages of the motion. [3]

(iv) Find the greatest and least values of the magnitude of the force exerted on the box by the floor of the elevator. [3]

Permission to reproduce items where third-party owned material protected by copyright is included has been sought and cleared where possible. Every reasonable effort has been made by the publisher (UCLES) to trace copyright holders, but if any items requiring clearance have unwittingly been included, the publisher will be pleased to make amends at the earliest possible opportunity.

University of Cambridge International Examinations is part of the Cambridge Assessment Group. Cambridge Assessment is the brand name of University of Cambridge Local Examinations Syndicate (UCLES), which is itself a department of the University of Cambridge.

© UCLES 2013

www.theallpapers.com