UNIVERSITY OF CAMBRIDGE INTERNATIONAL EXAMINATIONS
General Certificate of Education
Advanced Subsidiary Level and Advanced Level

CANDIDATE NAME	

CENTRE NUMBER						CANDIDATE NUMBER				

8911883442

COMPUTING **9691/11**

Paper 1 **October/November 2011**

1 hour 30 minutes

Candidates answer on the Question Paper.

No additional materials are required.

No calculators allowed.

READ THESE INSTRUCTIONS FIRST

Write your Centre number, candidate number and name on all the work you hand in.
Write in dark blue or black pen.
You may use a soft pencil for any diagrams, graphs or rough working.
Do not use staples, paper clips, highlighters, glue or correction fluid.
DO **NOT** WRITE IN ANY BARCODES.

Answer **all** questions.
No marks will be awarded for using brand names for software packages or hardware.

At the end of the examination, fasten all your work securely together.
The number of marks is given in brackets [ ] at the end of each question or part question.

This document consists of **10** printed pages and **2** blank pages.

© UCLES 2011

UNIVERSITY of CAMBRIDGE International Examinations

www.theallpapers.com

For Examiner's Use

1 **(a)** Describe the purpose of storage devices.

.....

.....

.....

..... [2]

(b) A student has a computer at home as well as using computers at school.
State **two** different storage devices that the student would use on her computer and explain what she would use each for.

1 .....

.....

.....

.....

2 .....

.....

.....

..... [4]

(c) The operating system controlling the student's home computer is a single-user, multi-tasking operating system.

(i) Describe a single-user, multi-tasking operating system.

.....

.....

.....

.....

(ii) Explain how the student can use this type of operating system.

.....

.....

.....

..... [4]

www.theallpapers.com

For Examiner's Use

2 **(a)** In the systems development life cycle, describe what is involved when designing a system.

.....

.....

.....

.....

.....

.....

.....

..... [4]

(b) When a new system has been developed it must be installed into the organisation for which it has been produced.
Describe the tasks involved in installation planning and of implementing the system into the organisation.

.....

.....

.....

.....

.....

.....

.....

..... [4]

www.theallpapers.com

For Examiner's Use

3 A navigation system is designed to be mounted in a car in order to show the driver how to reach the destination.
Describe the characteristics of the user interface and why they are appropriate to the application.

.....

.....

.....

.....

.....

.....

.....

.....

.....

..... [5]

4 Explain how a knowledge based (expert) system can be set up and used to help oil companies search for oil-bearing rocks.

.....

.....

.....

.....

.....

.....

.....

.....

.....

.....

.....

..... [6]

www.theallpapers.com

For Examiner's Use

5 **(a)** **(i)** Describe the structure of a one-dimensional array.

.....

.....

.....

..... [2]

(ii) Explain how a simple serial search can be carried out to locate a specific item in a one-dimensional array.

.....

.....

.....

.....

.....

.....

.....

..... [4]

(b) Describe how a queue is implemented using an array.

.....

.....

.....

.....

.....

.....

.....

..... [4]

www.theallpapers.com

For Examiner's Use

6 An air conditioning system is used to control the temperature in a room.
State an example of each of the following types of peripheral which would be used on the system giving a use for each.

(i) An input device

.....

.....

.....

..... [2]

(ii) An output device

.....

.....

.....

..... [2]

7 **(a)** A bank has a customer file containing the transactions made by its customers.
The file is used to

- produce a bank statement for each customer once a month
- answer customer queries when the customer telephones the bank

(i) Explain why the telephone operator uses a forms-based interface when taking details of the query from the customer.

.....

.....

.....

.....

.....

..... [3]

www.theallpapers.com

For Examiner's Use

(ii) Explain why an indexed sequential file is used to allow access to the data in the customer file.

.....

.....

.....

.....

.....

..... [3]

(b) Data in the customer file is regularly backed up.

(i) Explain why taking back-ups is necessary.

.....

.....

.....

(ii) Describe a procedure for doing back-ups.

.....

.....

.....

.....

.....

..... [4]

www.theallpapers.com

For Examiner's Use

8 The computers in a school classroom are networked. It is decided that this network should be linked to the Internet.

(a) State **two** items of hardware and **one** type of software which would be necessary to connect this network to the Internet.

Hardware 1 .....

.....

Hardware 2 .....

.....

Software .....

..... [3]

(b) When a video file is accessed on a network it can be watched as it is downloading or it can be stored for watching at a later date.
Explain the relationship between the required bit rates and the data being transmitted.

.....

.....

.....

.....

.....

.....

.....

..... [4]

www.theallpapers.com

For Examiner's Use

(c) When communications are required across a network a protocol is necessary.

(i) Explain the need for a handshake as part of a protocol, giving examples of what occurs during a handshake.

.....

.....

.....

.....

.....

..... [3]

(ii) Explain why a protocol consists of a number of layers.

.....

.....

.....

..... [2]

(d) The school uses off-the-shelf software.

(i) State what is meant by off-the-shelf software.

.....

..... [1]

(ii) Explain the advantages of using off-the-shelf software.

.....

.....

.....

.....

.....

..... [3]

www.theallpapers.com

For Examiner's Use

9

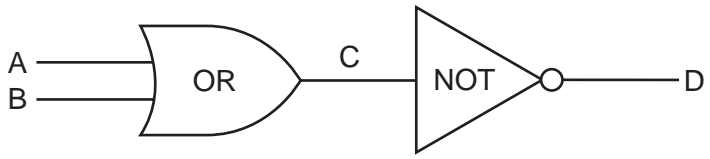

(a) Complete the table to show the outputs for the possible inputs to this circuit.

A	B	C	D
0	0		
0	1		
1	0		
1	1		

[2]

(b)

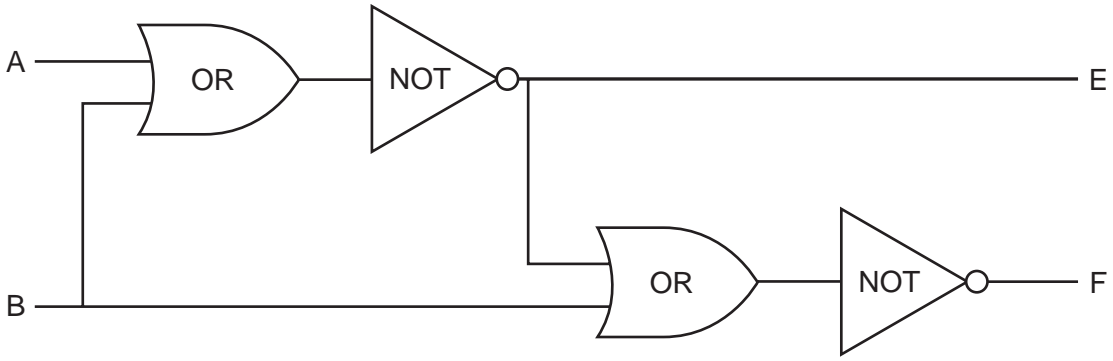

Complete the table to show the outputs for the possible inputs to this circuit.

A	B	E	F
0	0		
0	1		
1	0		
1	1		

[4]

www.theallpapers.com

BLANK PAGE

www.theallpapers.com

BLANK PAGE

Permission to reproduce items where third-party owned material protected by copyright is included has been sought and cleared where possible. Every reasonable effort has been made by the publisher (UCLES) to trace copyright holders, but if any items requiring clearance have unwittingly been included, the publisher will be pleased to make amends at the earliest possible opportunity.

University of Cambridge International Examinations is part of the Cambridge Assessment Group. Cambridge Assessment is the brand name of University of Cambridge Local Examinations Syndicate (UCLES), which is itself a department of the University of Cambridge.

© UCLES 2011

www.theallpapers.com